Name: _____

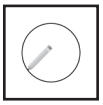

Circle each group of ten

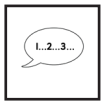

Count the remaining ones

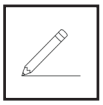

Write the totals on the lines below

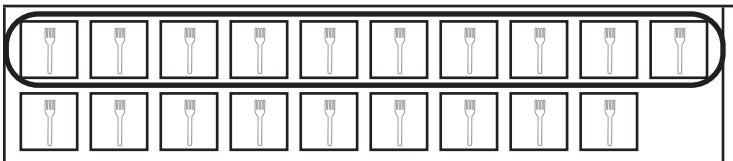

__1__ tens and __9__ ones = __19__

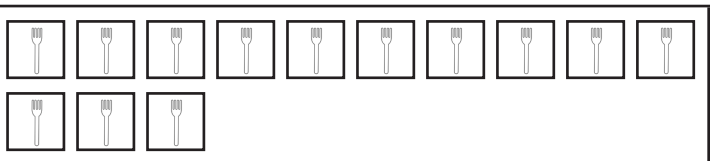

____ tens and ____ ones = ____

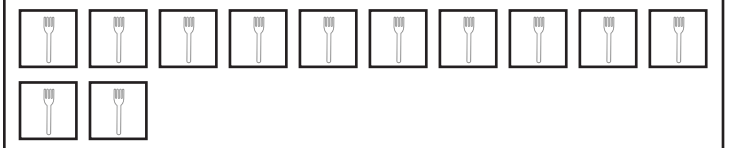

____ tens and ____ ones = ____

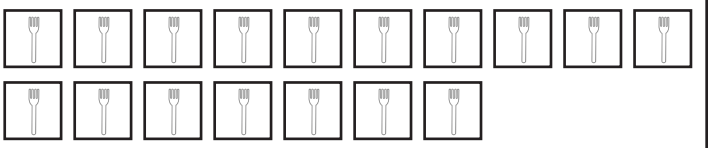

____ tens and ____ ones = ____

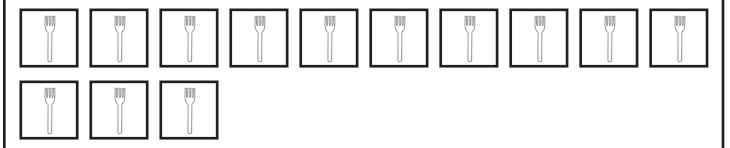

____ tens and ____ ones = ____

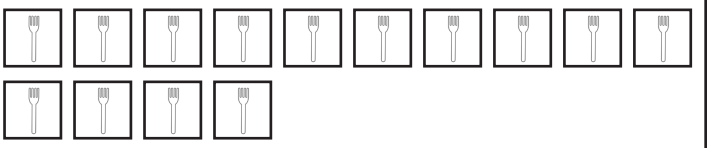

____ tens and ____ ones = ____

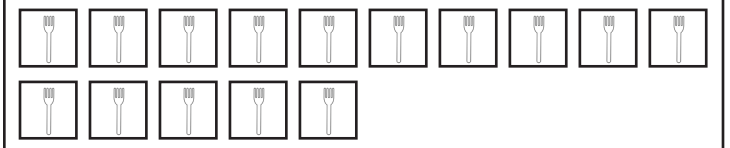

____ tens and ____ ones = ____

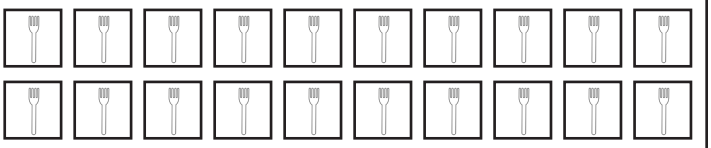

____ tens and ____ ones = ____

© STAR Autism Support 2021. Links.

Name: _____

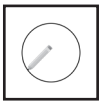

Circle each group of ten

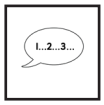

Count the remaining ones

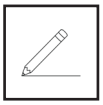

Write the totals on the lines below

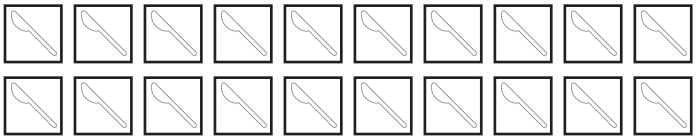

_____ **tens and** _____ **ones =** _____

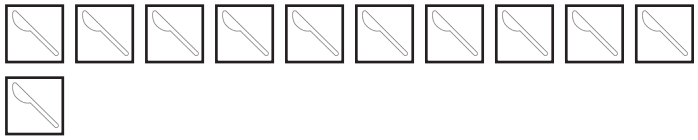

_____ **tens and** _____ **ones =** _____

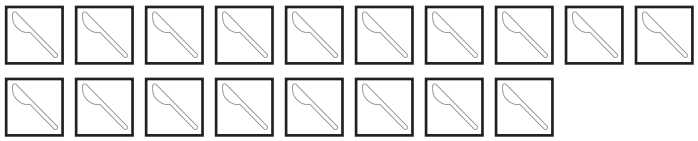

_____ **tens and** _____ **ones =** _____

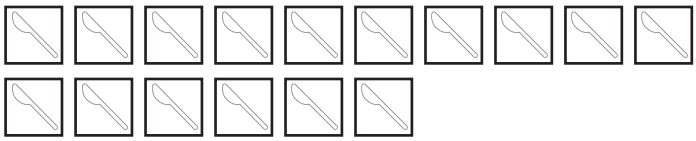

_____ **tens and** _____ **ones =** _____

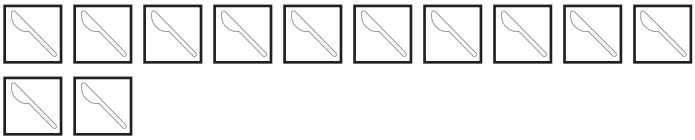

_____ **tens and** _____ **ones =** _____

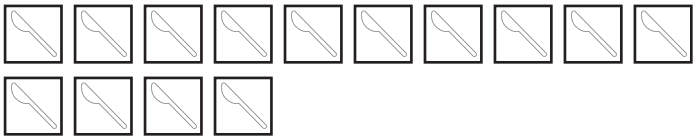

_____ **tens and** _____ **ones =** _____

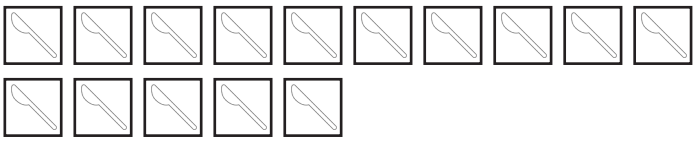

_____ **tens and** _____ **ones =** _____

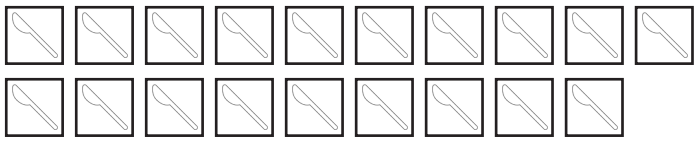

_____ **tens and** _____ **ones =** _____

© STAR Autism Support 2021. Links.