Name: _____

Instructions:

Count the items and add the numbers.

1.

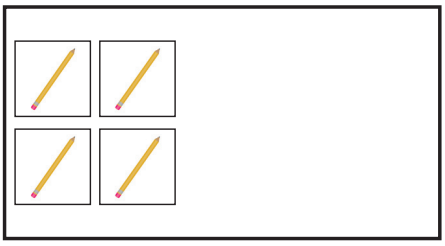

+

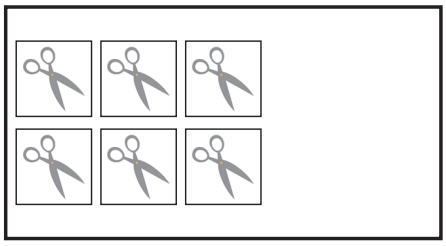

=

_____ _____ _____

2.

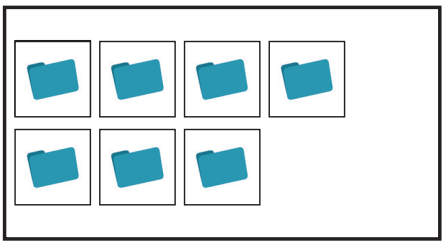

+

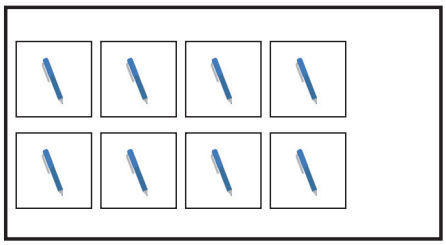

=

_____ _____ _____

3.

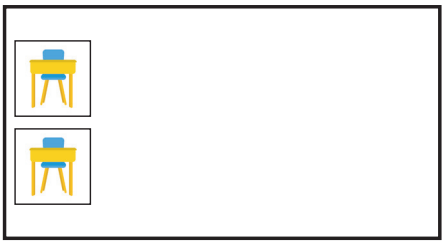

+

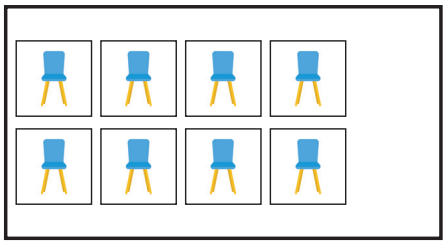

=

_____ _____ _____

4.

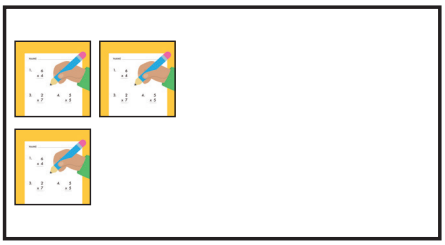

+

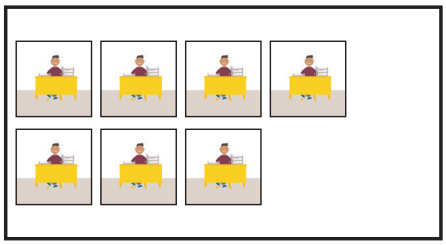

=

_____ _____ _____

© Star Autism Support 2018. LINKS: Independent Work

Name: _____

Instructions:

Count the items and add the numbers.

1.

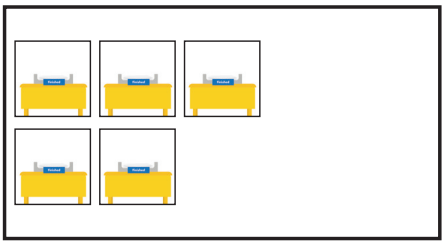

+

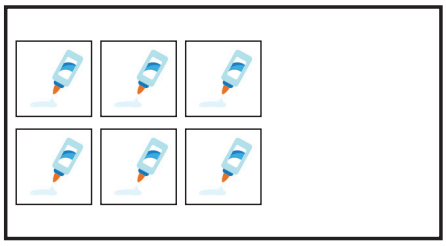

= _____

2.

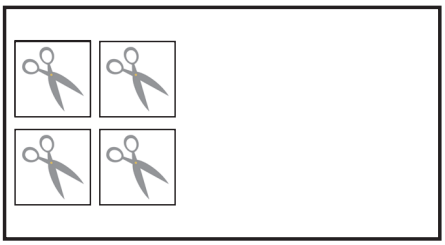

+

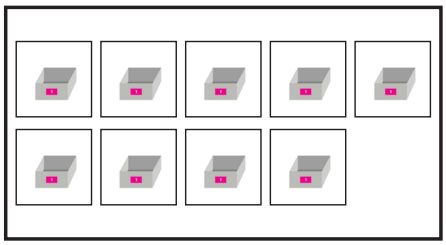

= _____

3.

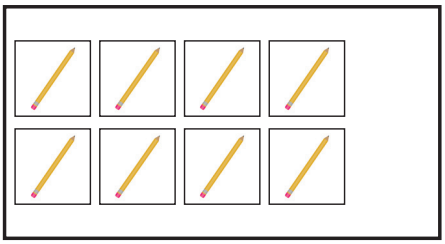

+

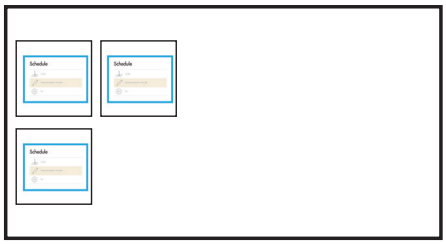

= _____

4.

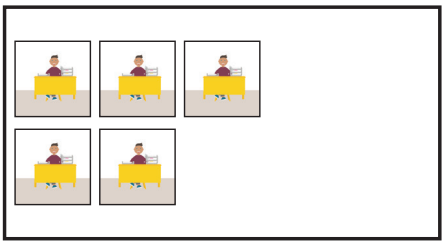

+

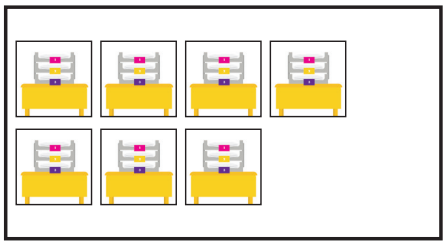

= _____

© Star Autism Support 2018. LINKS: Independent Work

Name: _____

Instructions:

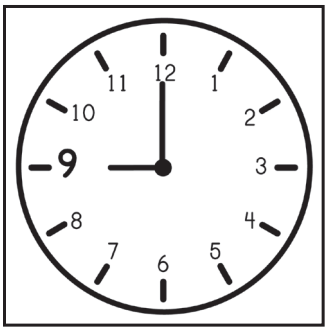

Trace the digital time and draw a line to the matching time.

8:00

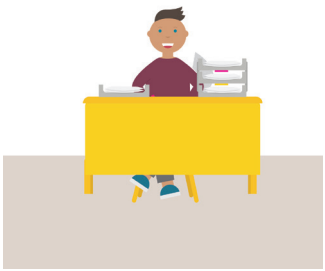

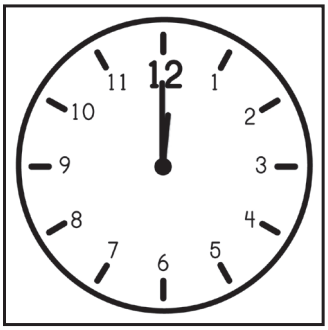

3:00

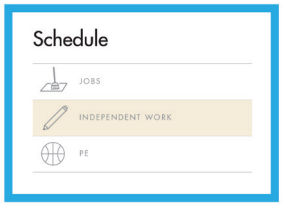

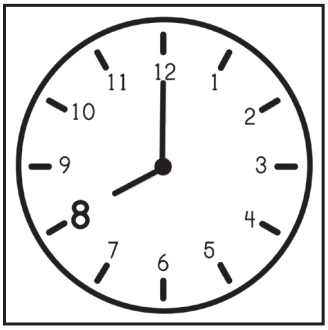

9:00

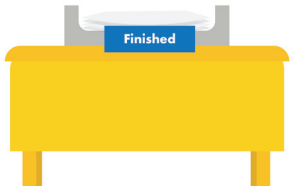

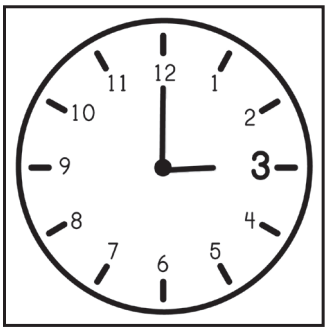

12:00

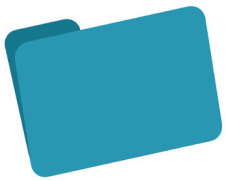

© Star Autism Support 2018. LINKS: Independent Work

Name: _____

Instructions:

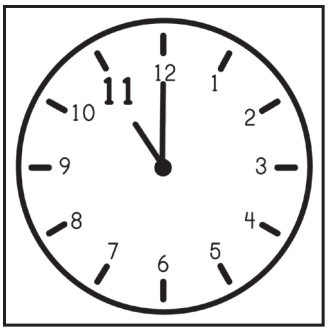

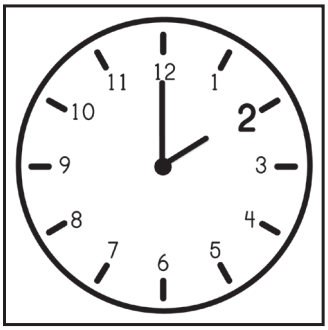

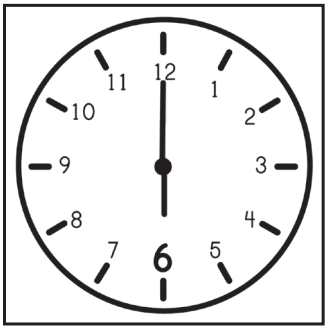

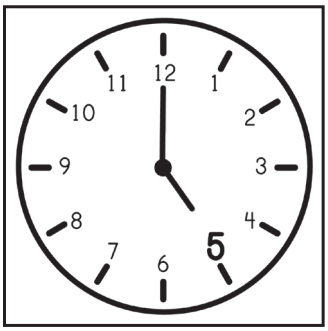

Trace the digital time and draw a line to the matching time.

5:00

6:00

11:00

2:00

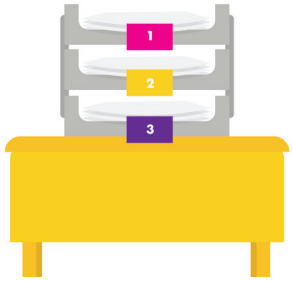

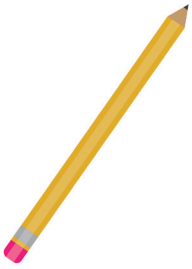

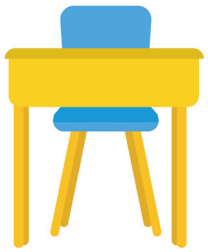

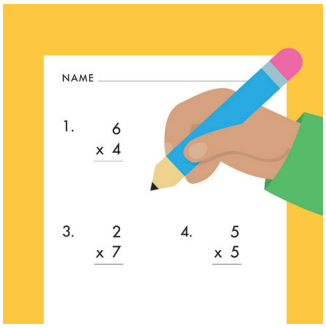

© Star Autism Support 2018. LINKS: Independent Work

Name: _____

Instructions:

1.

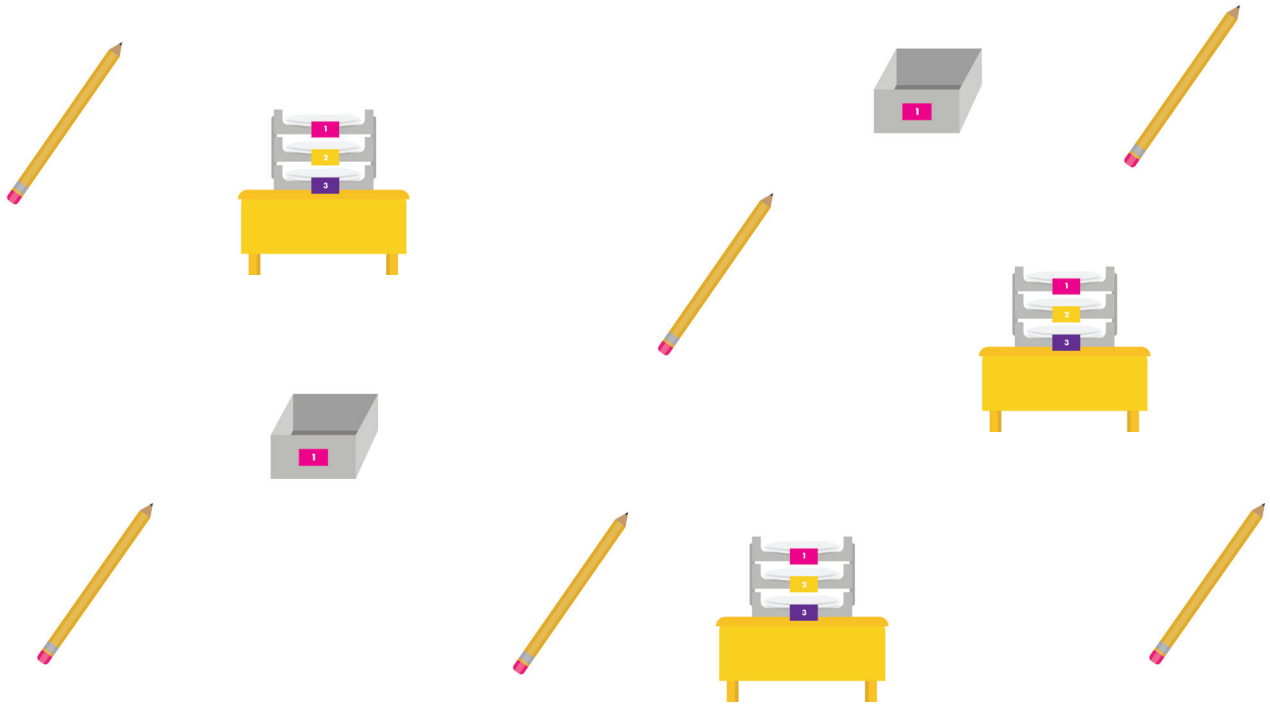

Count the number of each item.

2. Write the name of the item and the number on the inventory sheet.

3. Add the numbers together to find out the total number of items .

INVENTORY SHEET	
Item	**Number**
TOTAL:	

© Star Autism Support 2018. LINKS: Independent Work

Name: _____

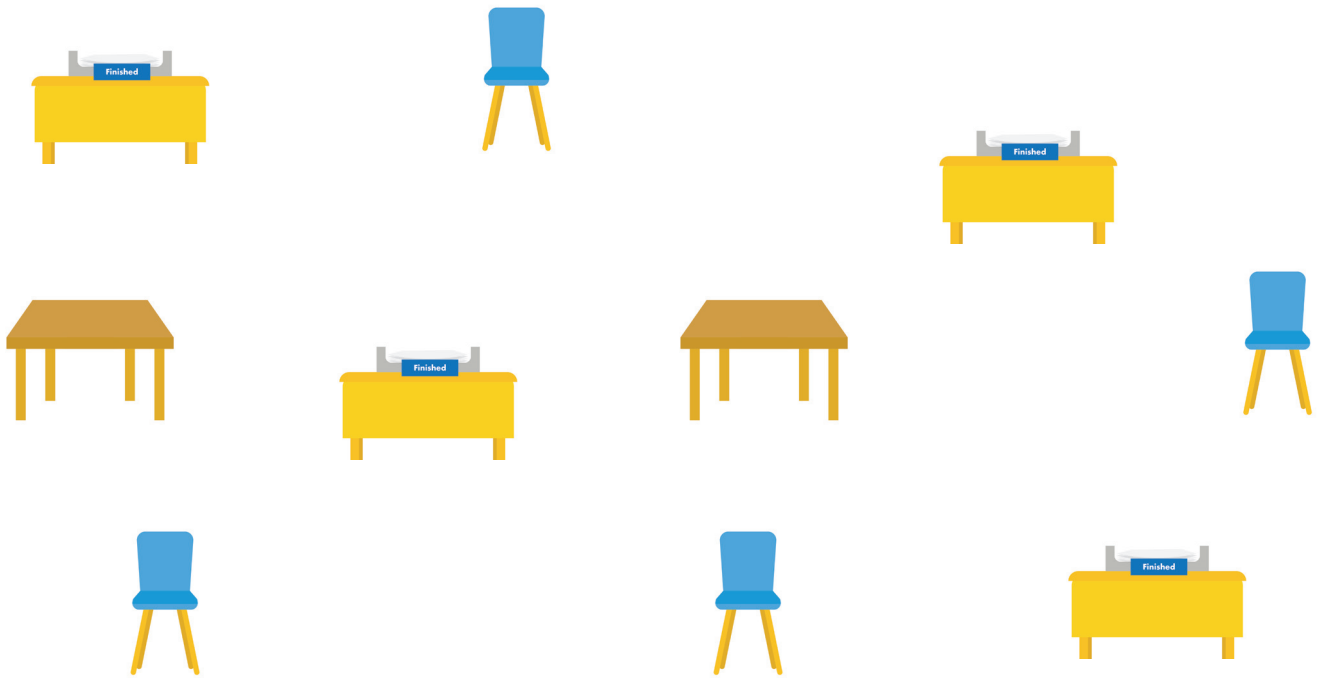

Instructions:

1. Count the number of each item.

2. Write the name of the item and the number on the inventory sheet.

3. Add the numbers together to find out the total number of items .

INVENTORY SHEET	
Item	**Number**
TOTAL:	

© Star Autism Support 2018. LINKS: Independent Work

Name: _____

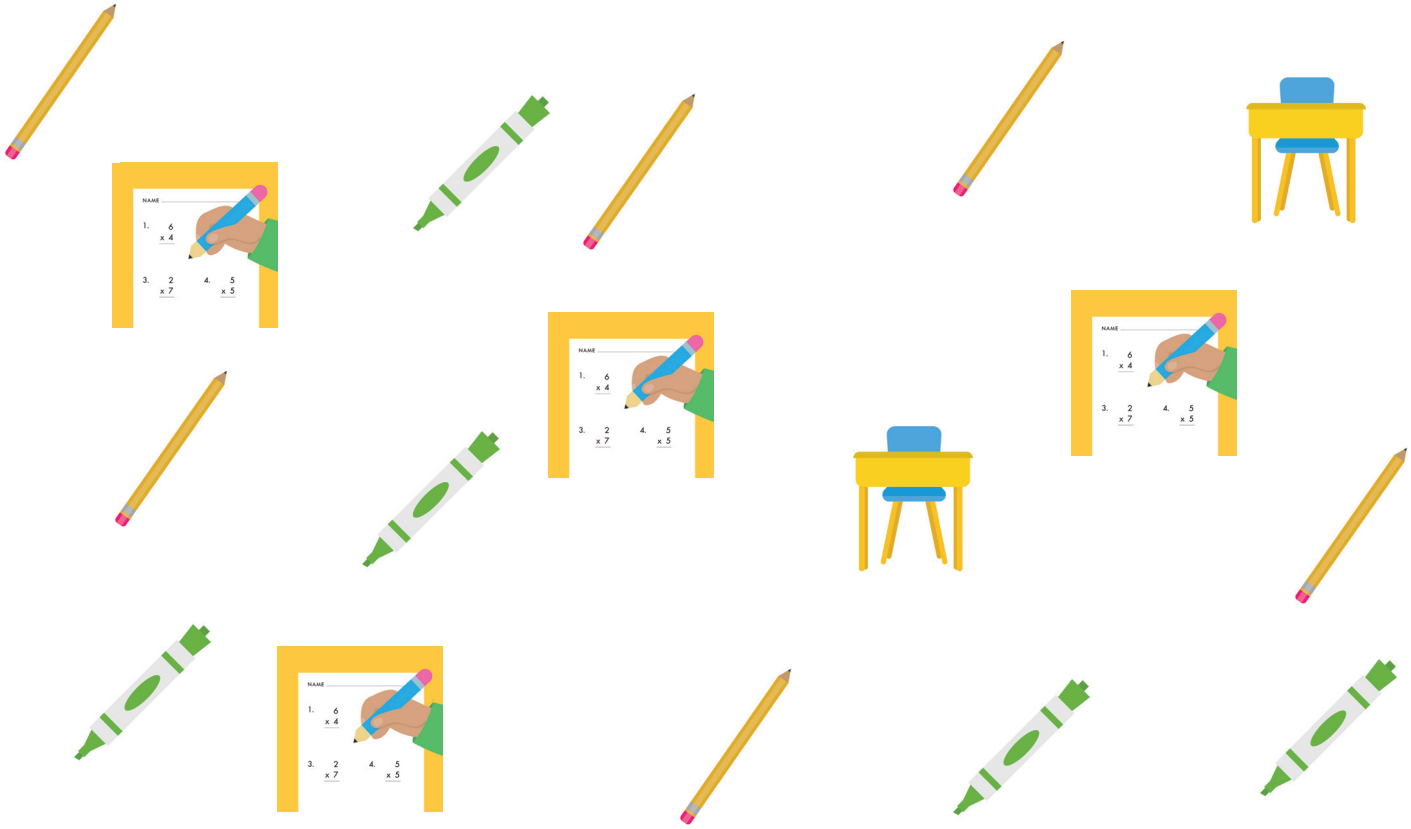

Instructions:

1. Count the number of each item.

2. Write the name of the item and the number on the inventory sheet.

3. Add the numbers together to find out the total number of items .

INVENTORY SHEET	
Item	**Number**
TOTAL:	

© Star Autism Support 2018. LINKS: Independent Work

Name: _____

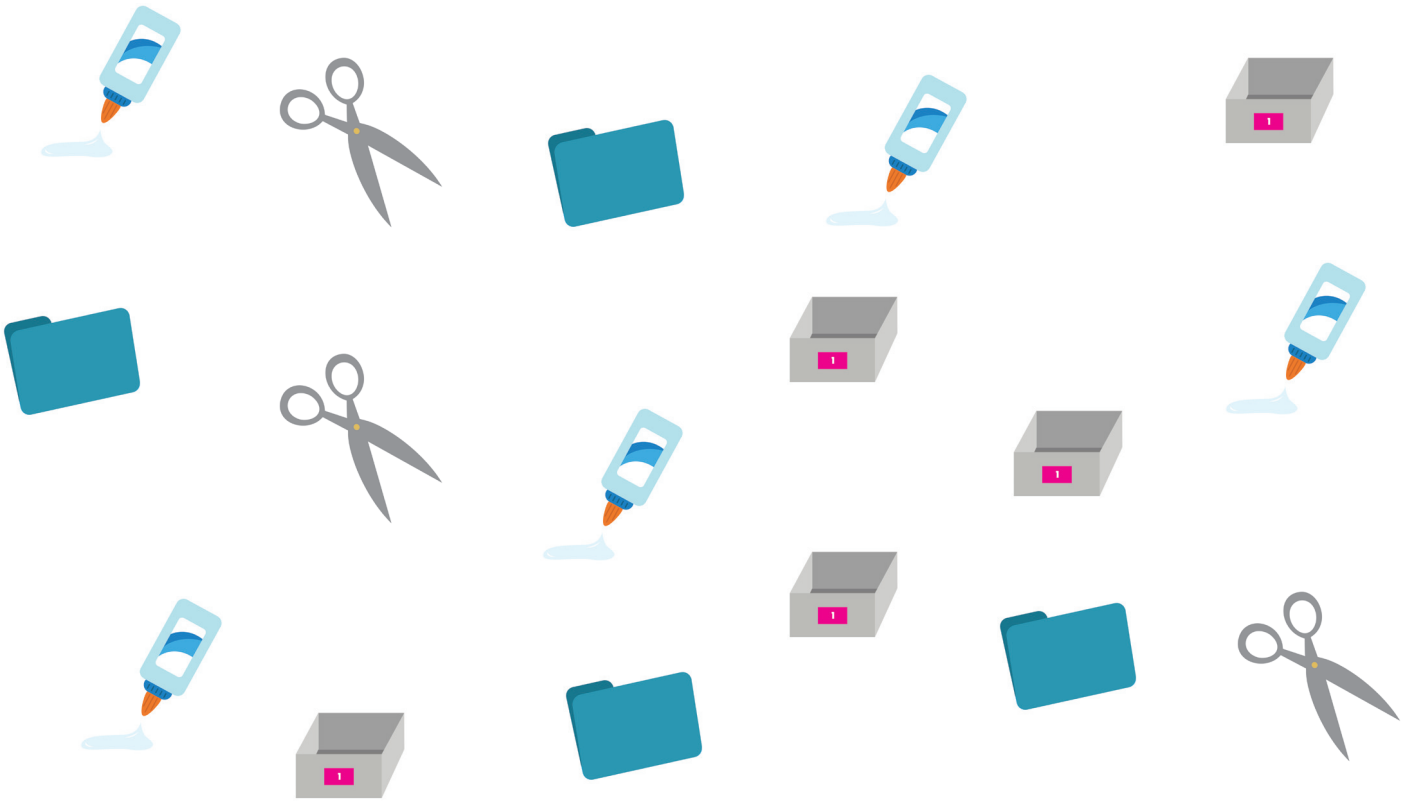

Instructions:

1. Count the number of each item.

2. Write the name of the item and the number on the inventory sheet.

3. Add the numbers together to find out the total number of items .

INVENTORY SHEET	
Item	**Number**
TOTAL:	

© Star Autism Support 2018. LINKS: Independent Work

Independent Work

Independent Work: Counting 1-30 - Vocabulary

Advanced
Worksheet
3.1 Math

Objective:

This activity supports individual learning outcomes as students complete tasks at their own levels, reinforcing symbol recognition, matching, and counting.

Support This Lesson by Teaching Links Lessons:

- Functional Academics, Lesson 114: Counting Various Groups of Functional Objects
- Functional Academics, Lesson 115: Naming Various Styles of Numbers
- Functional Academics, Lesson 116: Counting Various Groups of Functional Objects and Matching to Numbers

© Star Autism Support 2018. LINKS: Independent Work

Name: _____

Instructions:

Count the pictures and write the number on the line.

1.

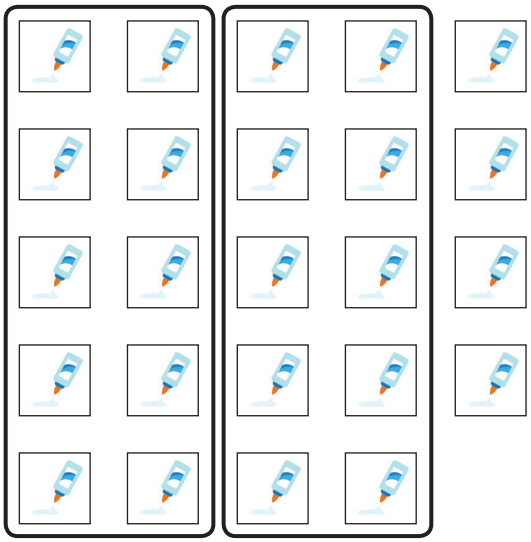

24

_____

2.

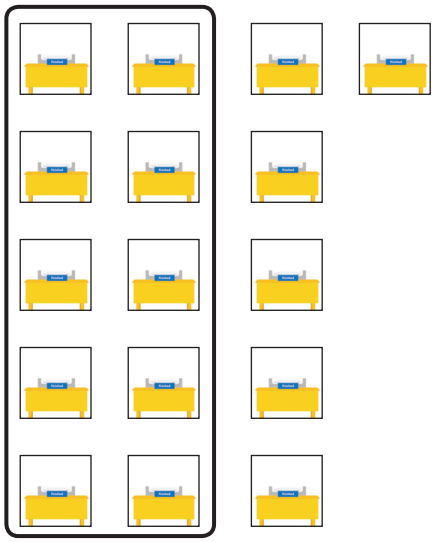

_____

3.

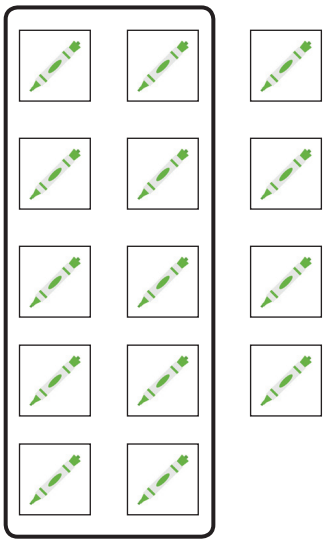

_____

4.

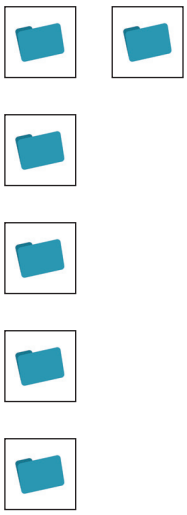

_____

© Star Autism Support 2018. LINKS: Independent Work

Name: _____

Instructions:

Count the pictures and write the number on the line.

1.

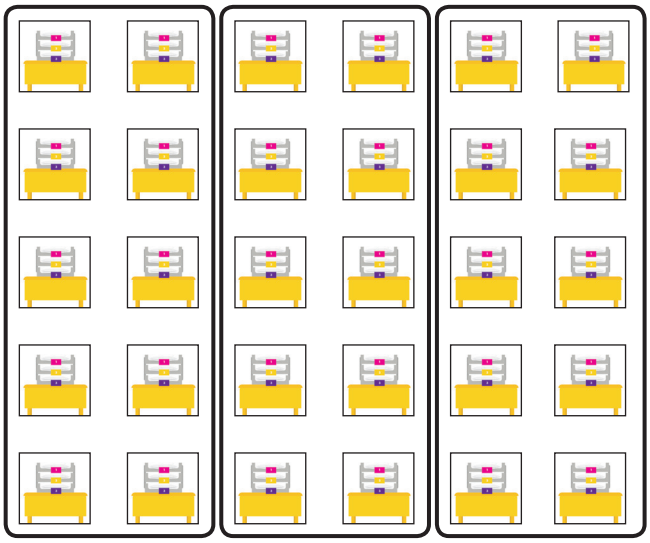

_____

2.

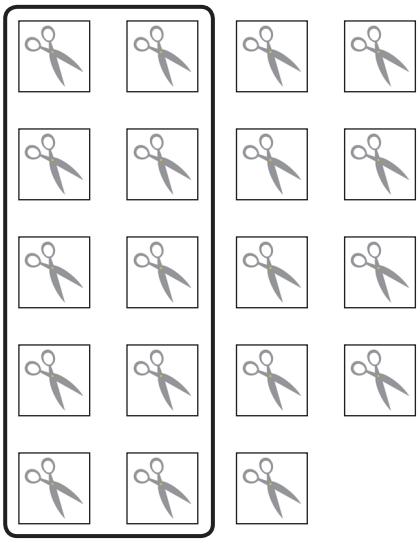

_____

3.

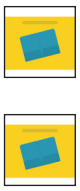

_____

4.

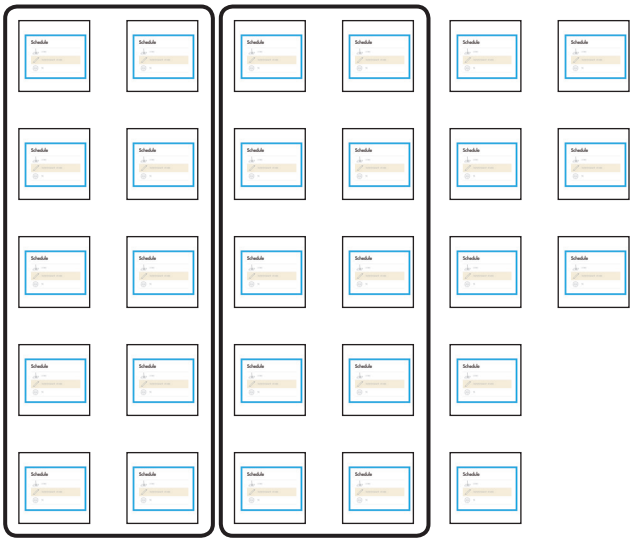

_____

© Star Autism Support 2018. LINKS: Independent Work

Name: _____

Instructions:

Count the pictures and write the number on the line.

1.

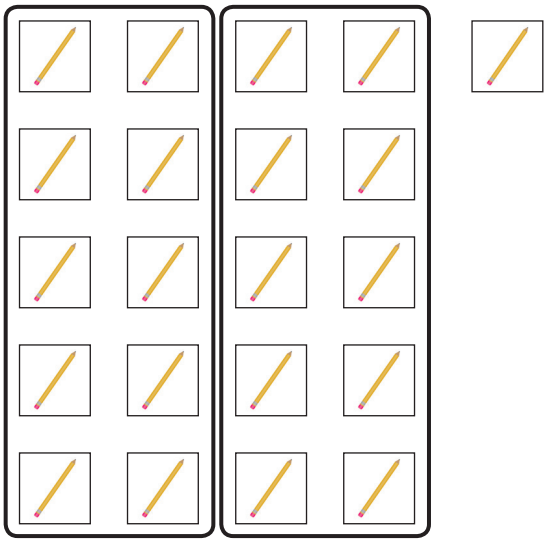

_____

2.

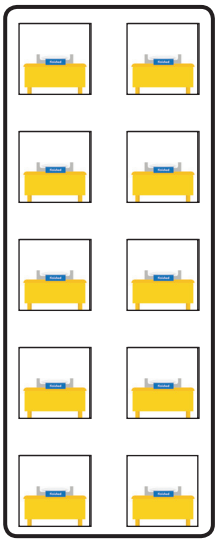

_____

3.

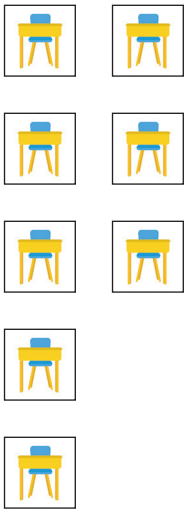

_____

4.

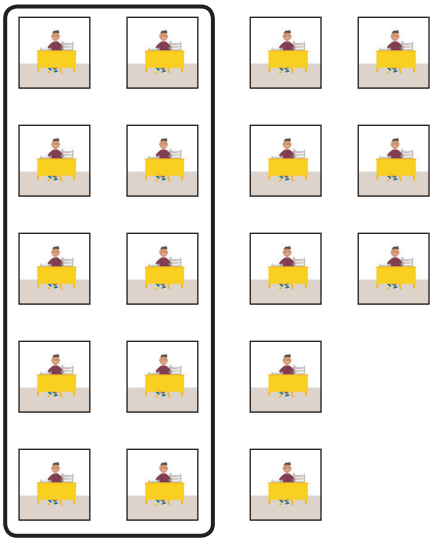

_____

© Star Autism Support 2018. LINKS: Independent Work

Name: _____

Instructions:

Count the pictures and write the number on the line.

1.

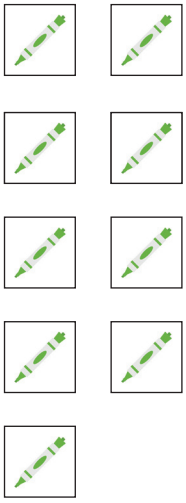

_____

2.

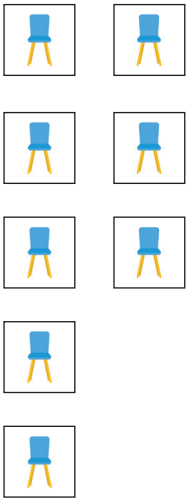

_____

3.

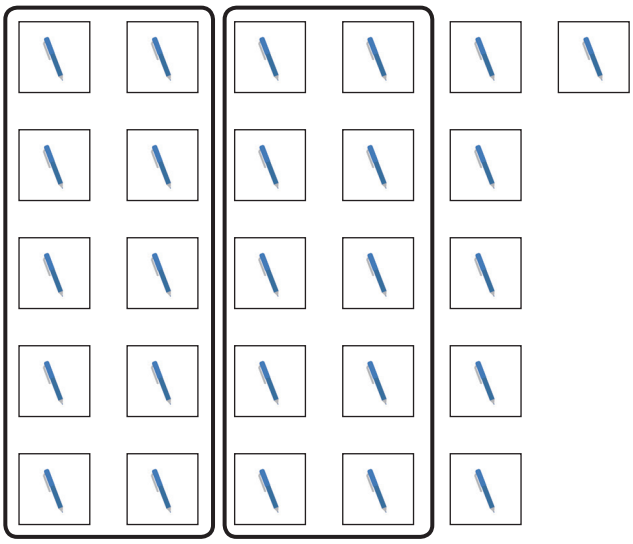

_____

4.

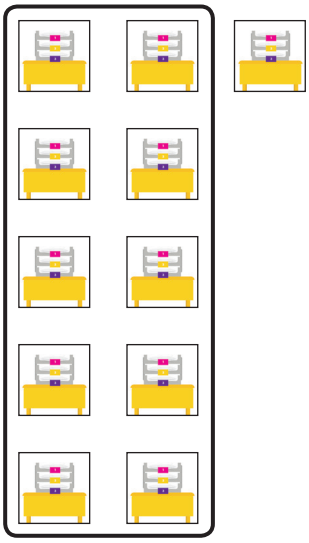

_____

© Star Autism Support 2018. LINKS: Independent Work

Name: _____

Instructions:

Count the pictures and write the number on the line.

1.

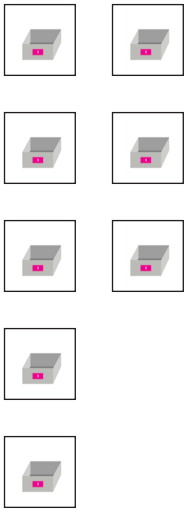

_____

2.

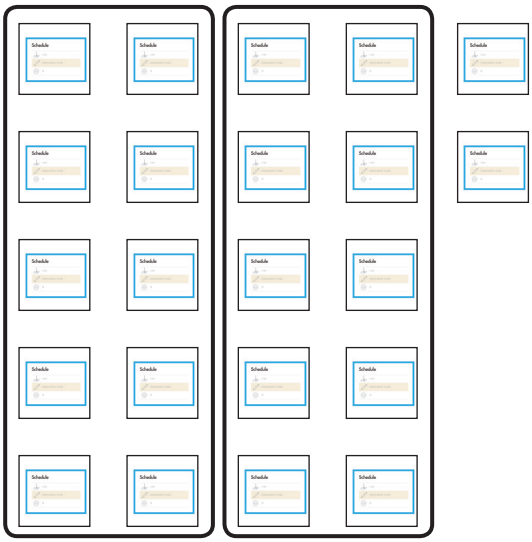

_____

3.

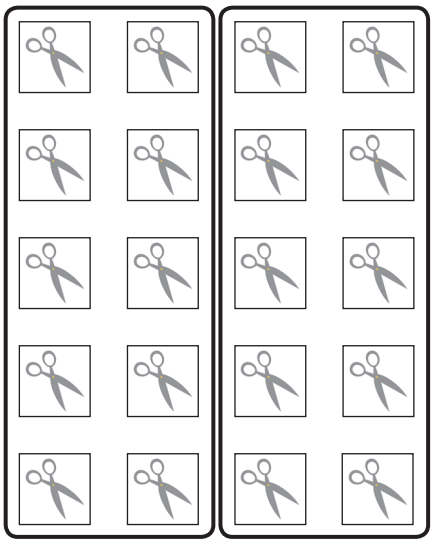

_____

4.

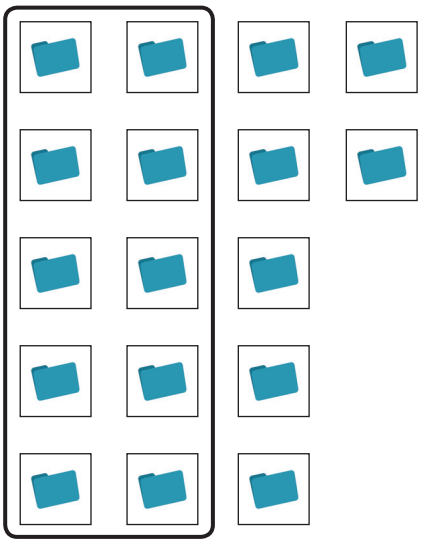

_____

© Star Autism Support 2018. LINKS: Independent Work

Name: _____

Instructions:

Count the pictures and write the number on the line.

1.

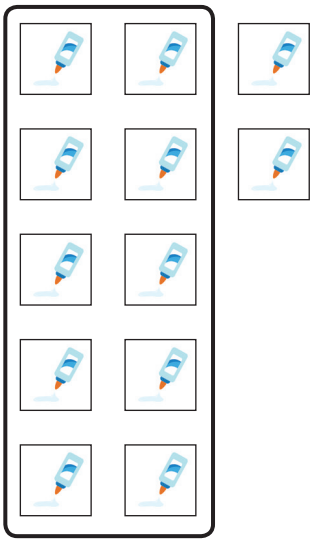

_____

2.

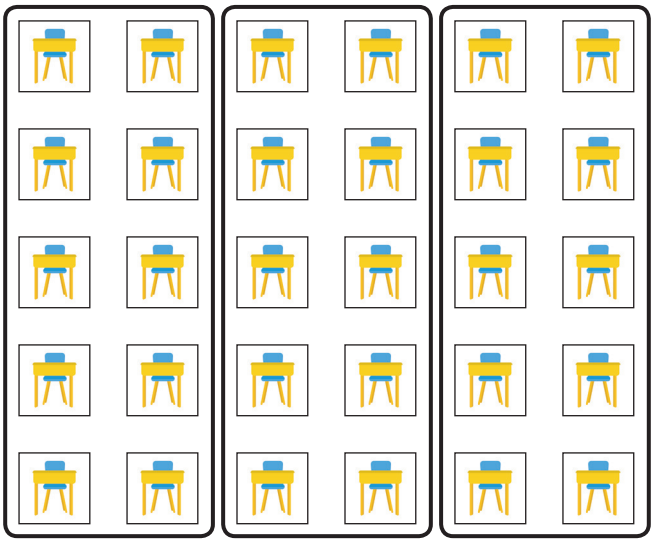

_____

3.

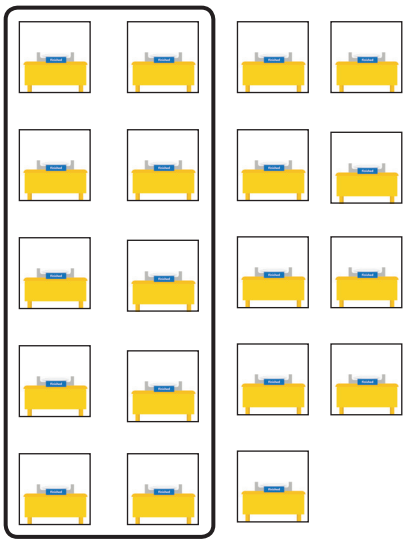

_____

4.

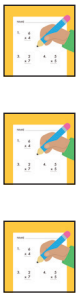

_____

© Star Autism Support 2018. LINKS: Independent Work

Name: _____

Instructions:

1. Count the money. **2.** Write the amount on the line. **3.** Draw a line to the item that costs that amount.

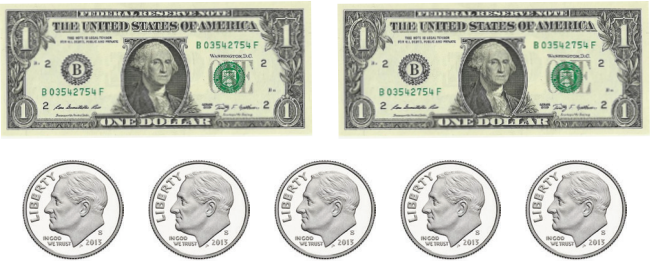

_____

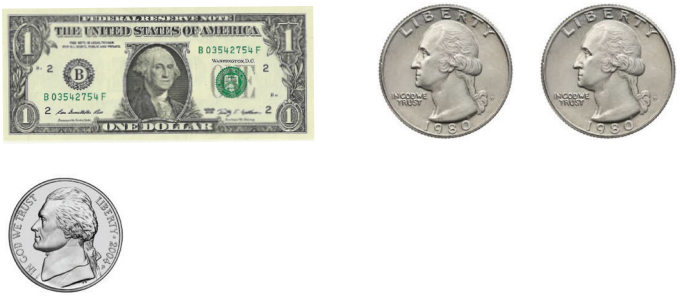

_____

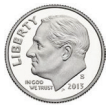

_____

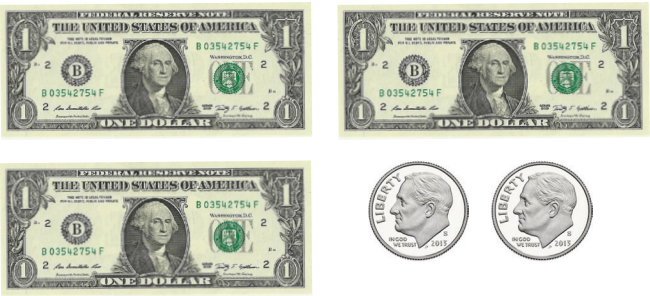

_____

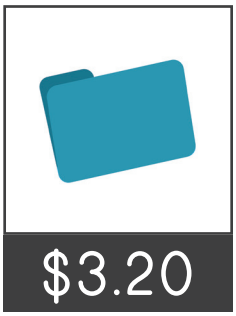

$3.20

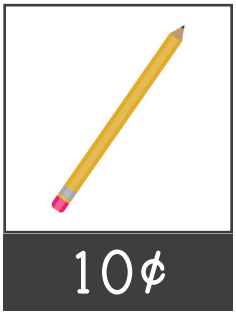

10¢

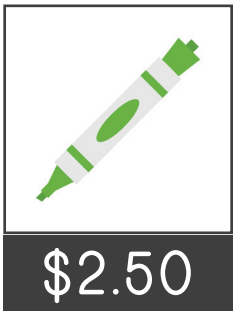

$2.50

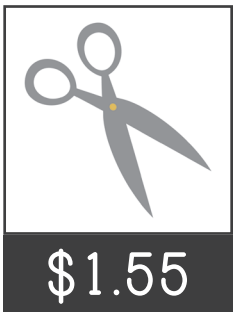

$1.55

© Star Autism Support 2018. LINKS: Independent Work

Name: _____

Instructions:

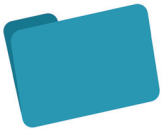

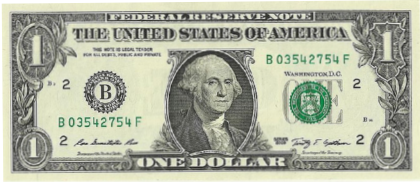

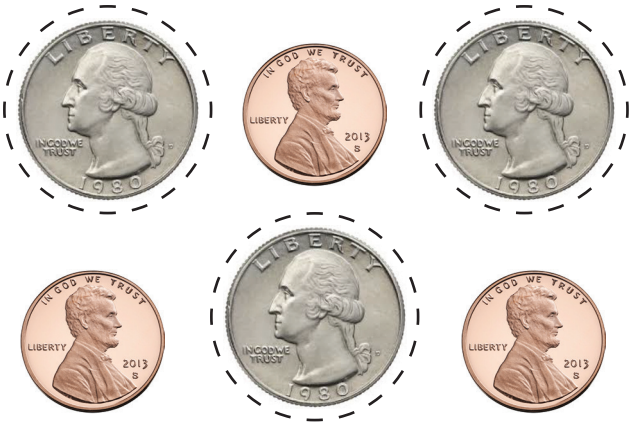

Circle the bills and coins needed to buy the item.

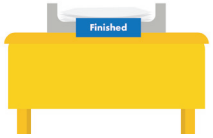

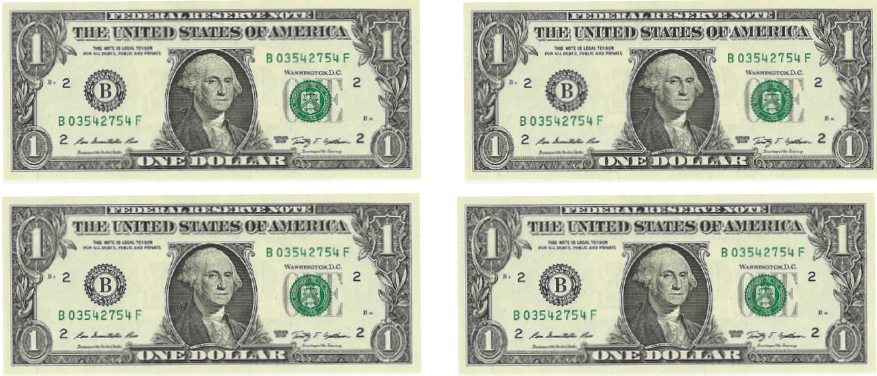

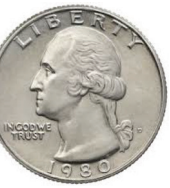

75¢

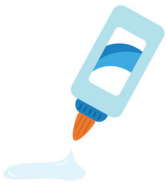

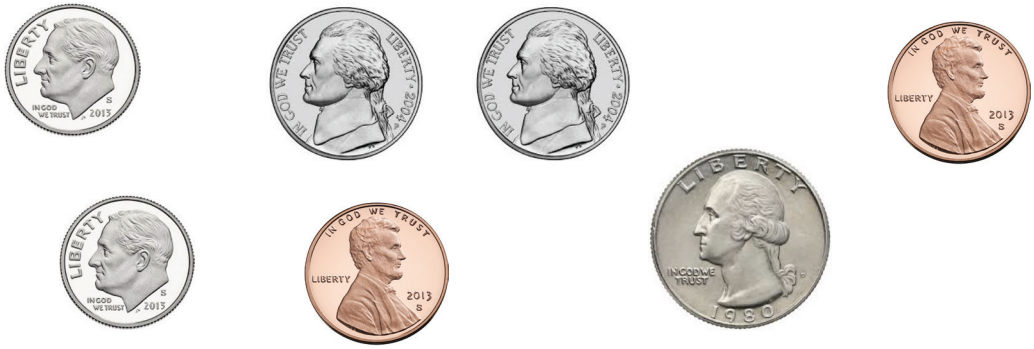

$2.10

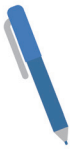

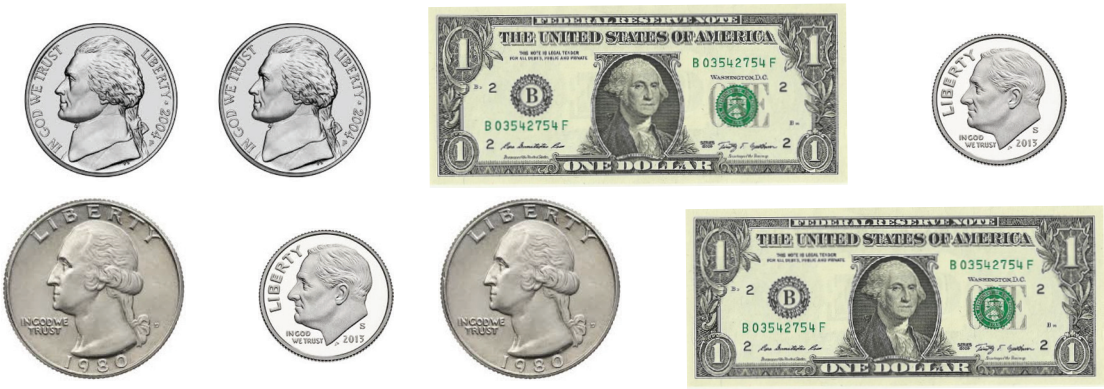

32¢

$1.40

© Star Autism Support 2018. LINKS: Independent Work