Name: _____

**Instructions:** Count the pictures and write the number on the line.

**1.**

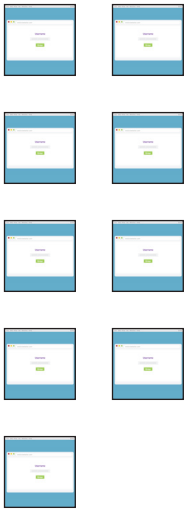

_____

**2.**

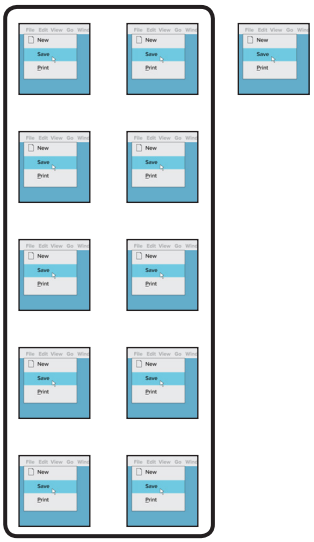

_____

**3.**

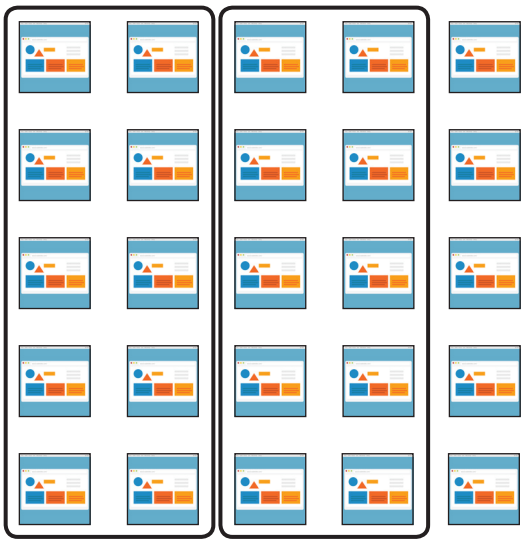

_____

**4.**

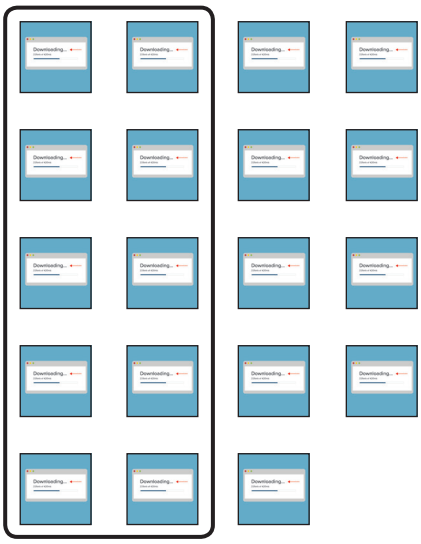

_____



© Star Autism Support 2019. LINKS: Using a Computer

Name: _____

**Instructions:** Count the pictures and write the number on the line.

**1.**

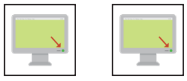

_____

**2.**

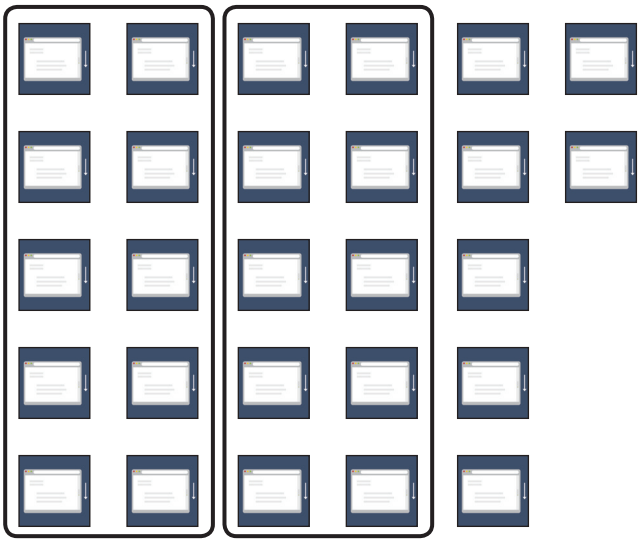

_____

**3.**

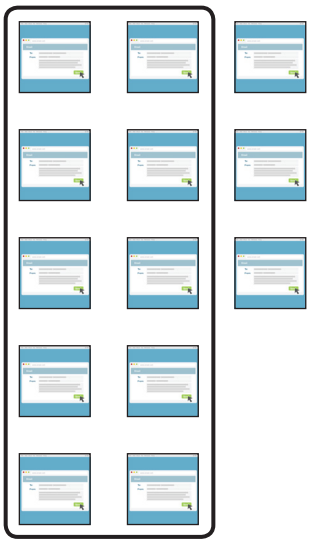

_____

**4.**

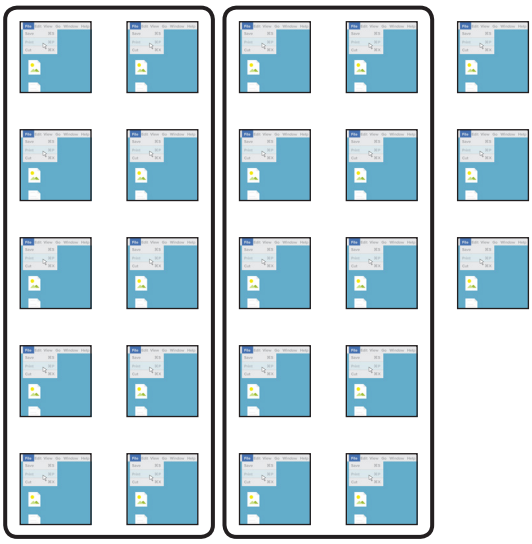

_____



© Star Autism Support 2019. LINKS: Using a Computer

Name: _____

**Instructions:** Count the pictures and write the number on the line.

**1.**

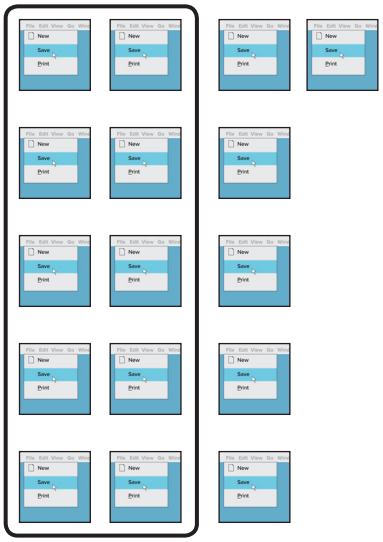

_____

**2.**

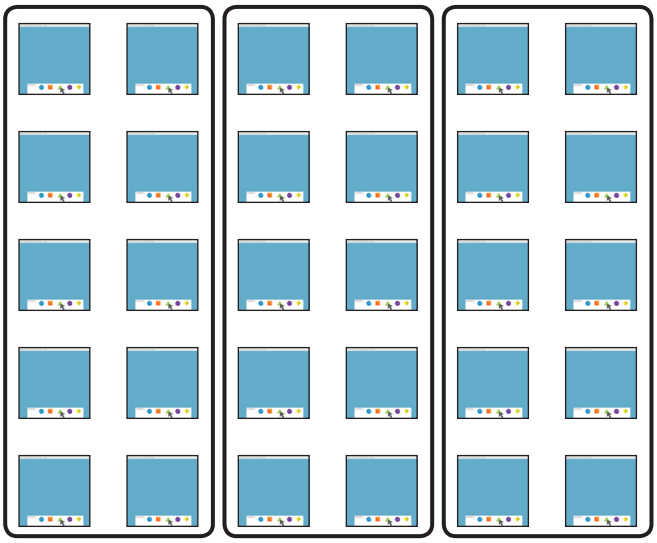

_____

**3.**

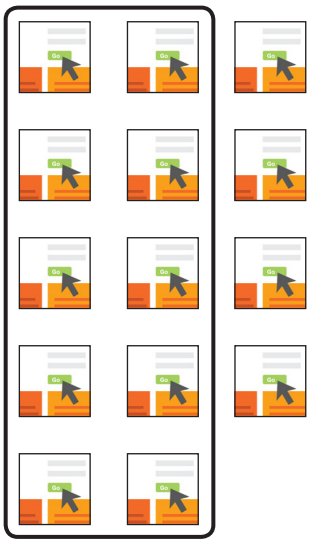

_____

**4.**

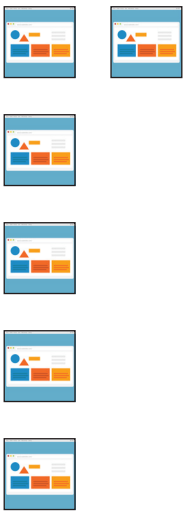

_____



© Star Autism Support 2019. LINKS: Using a Computer

Name: _____

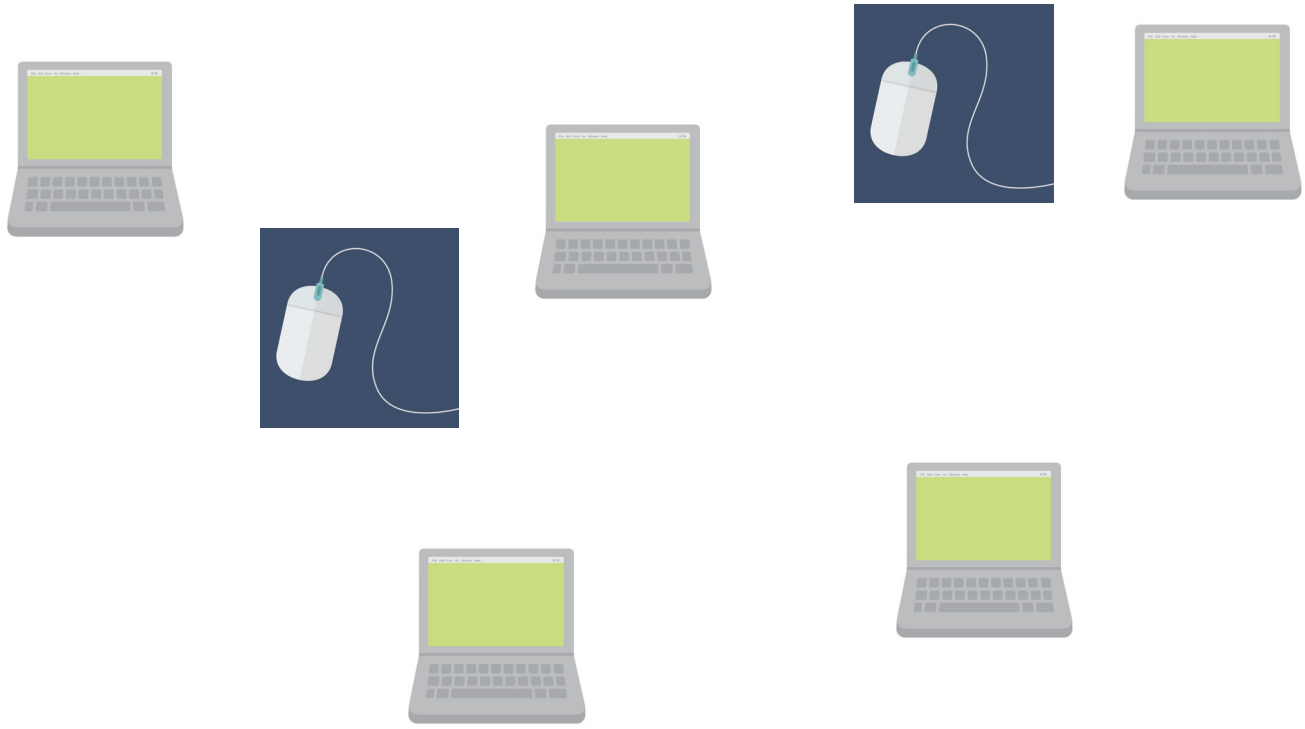

**Instructions:**

**1.** Count the number of each item.

**2.** Trace the name of the item and write the number on the inventory sheet.

**3.** Add the numbers together to find out the total number of items.

| INVENTORY SHEET | |
|---|---|
| **Item** | **Number** |
| Laptop | |
| Mouse | |
| | |
| **TOTAL:** | |



© Star Autism Support 2019. LINKS: Using a Computer

Name: _____

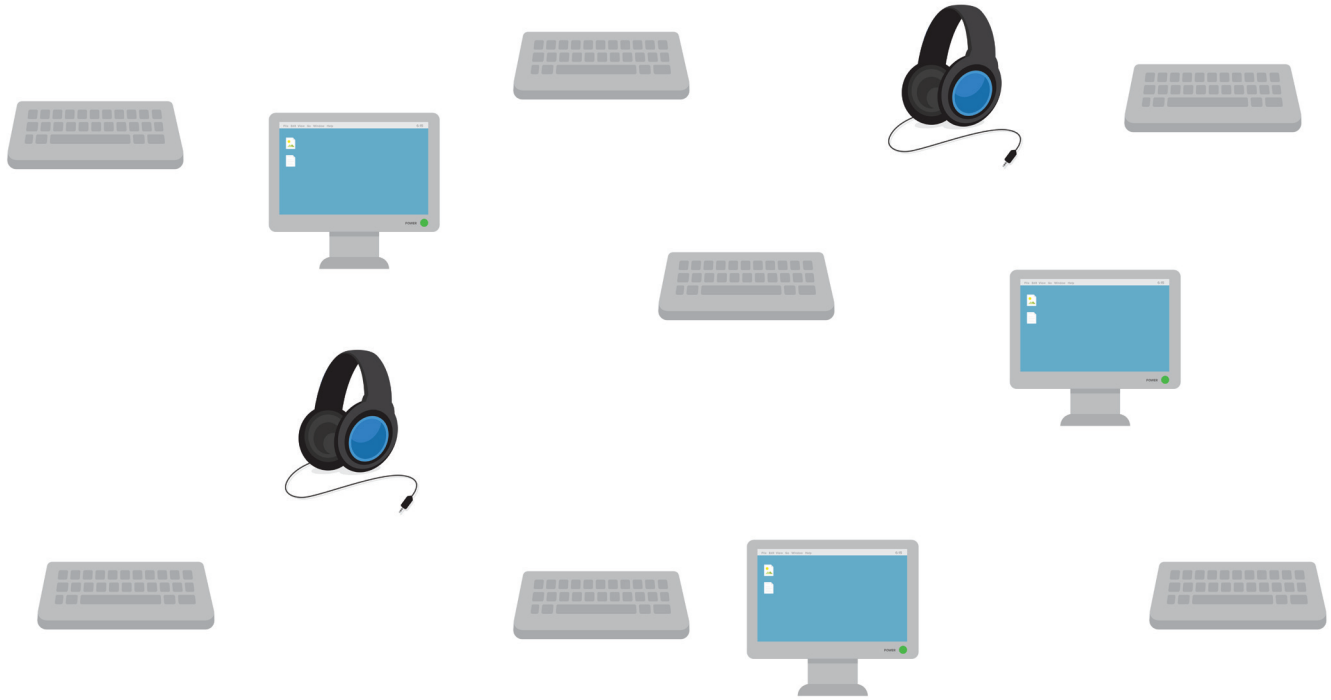

**Instructions:**

**1.** Count the number of each item.

**2.** Trace the name of the item and write the number on the inventory sheet.

**3.** Add the numbers together to find out the total number of items.

| INVENTORY SHEET | |
|---|---|
| Item | Number |
| Keyboard | |
| Headphones | |
| Desktop | |
| TOTAL: | |



© Star Autism Support 2019. LINKS: Using a Computer

Name: _____

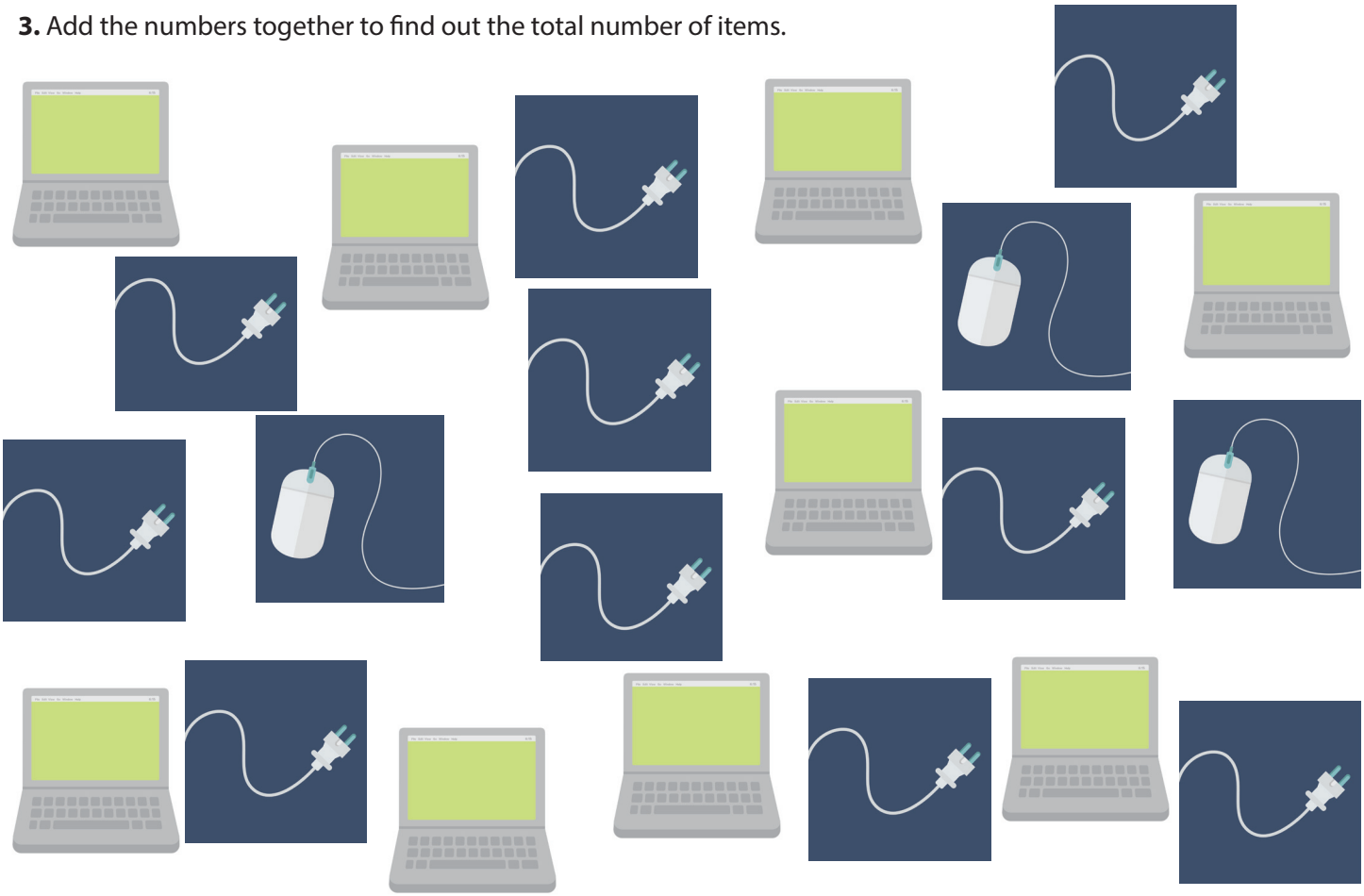

**Instructions:**

**1.** Count the number of each item.

**2.** Trace the name of the item and write the number on the inventory sheet.

**3.** Add the numbers together to find out the total number of items.

| INVENTORY SHEET | |
|---|---|
| **Item** | **Number** |
| Laptop | |
| Power Cord | |
| Mouse | |
| **TOTAL:** | |



© Star Autism Support 2019. LINKS: Using a Computer

Name: _____

**Instructions:** Count the number of pictures and add the numbers.

**1.**

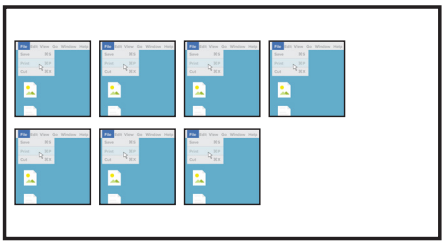

+

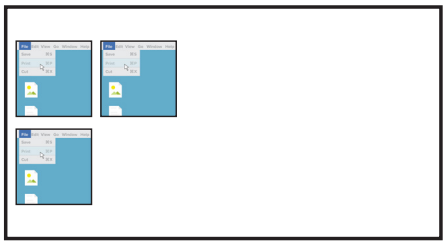

=

_____ _____ _____

**2.**

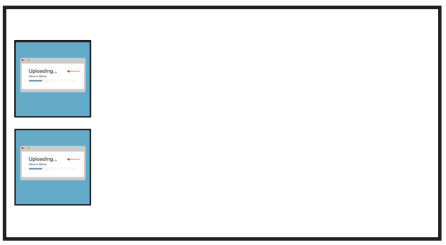

+

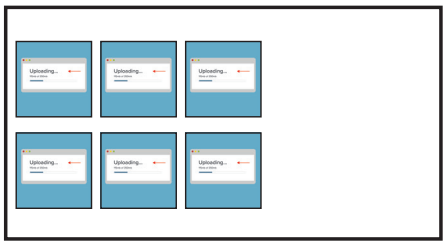

=

_____ _____ _____

**3.**

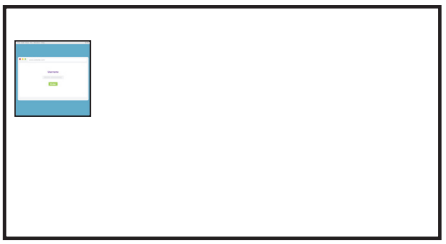

+

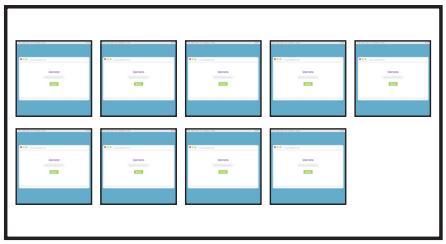

=

_____ _____ _____

**4.**

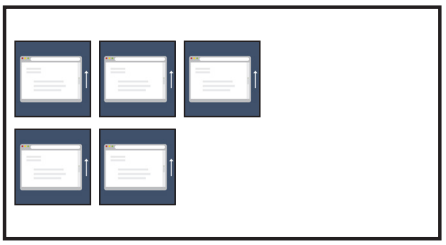

+

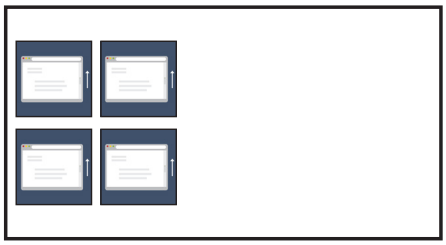

=

_____ _____ _____



© Star Autism Support 2019. LINKS: Using a Computer

Name: _____

**Instructions:** Count the number of pictures and add the numbers.

**1.**

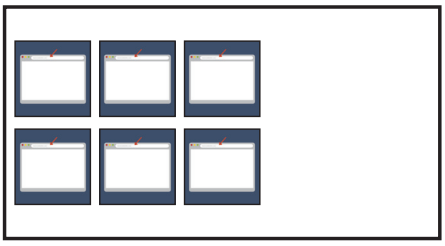

+

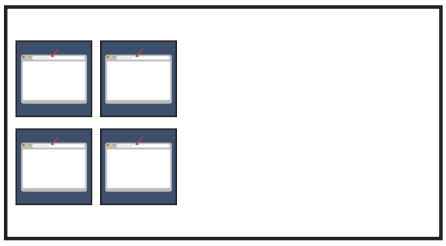

=

_____ _____ _____

**2.**

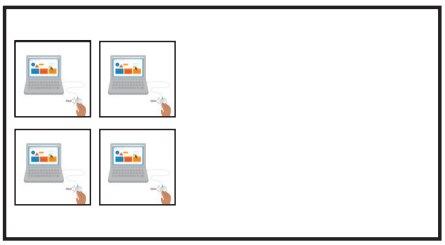

+

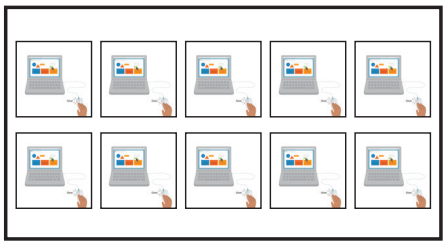

=

_____ _____ _____

**3.**

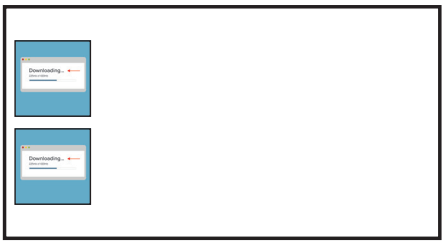

+

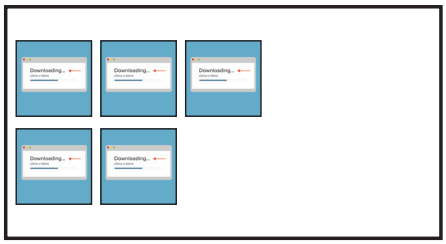

=

_____ _____ _____

**4.**

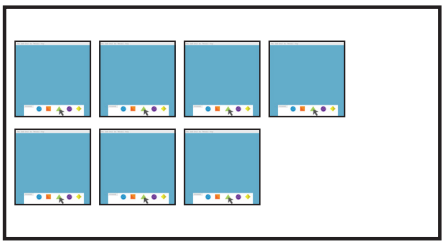

+

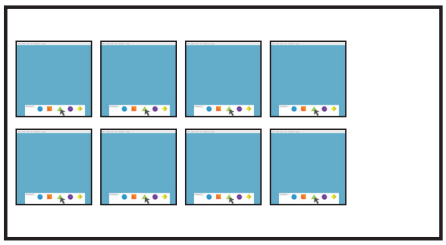

=

_____ _____ _____



© Star Autism Support 2019. LINKS: Using a Computer

Name: _____

**Instructions:** Count the number of pictures and add the numbers.

**1.**

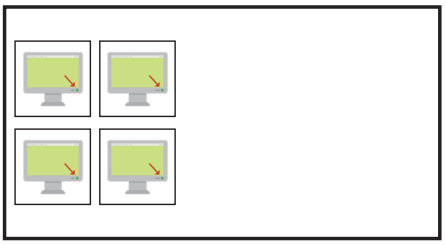

+

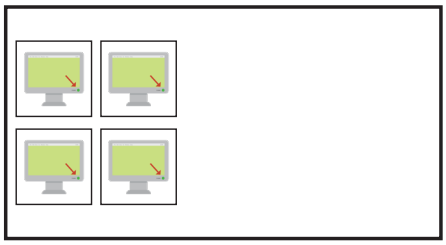

=

_____ _____ _____

**2.**

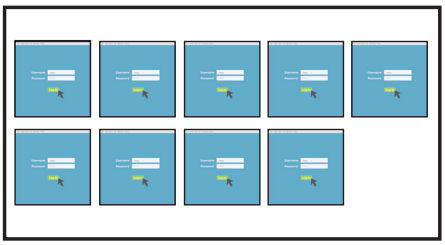

+

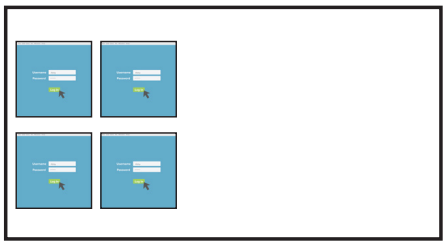

=

_____ _____ _____

**3.**

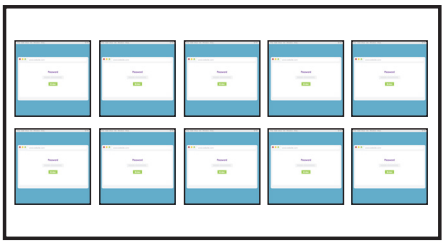

+

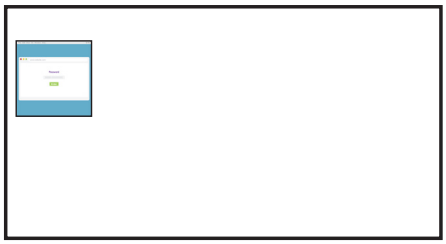

=

_____ _____ _____

**4.**

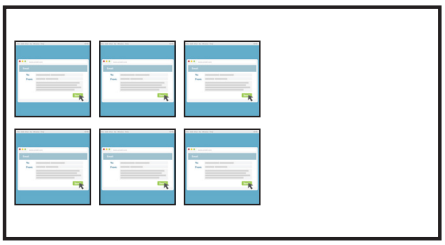

+

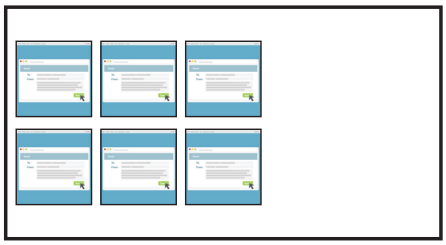

=

_____ _____ _____



© Star Autism Support 2019. LINKS: Using a Computer

Name: _____

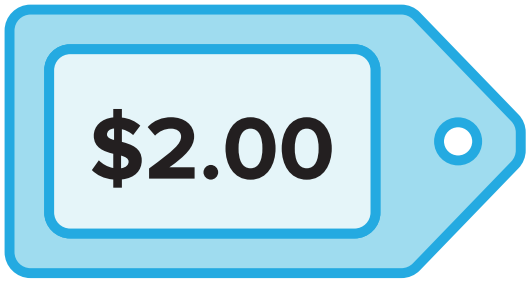

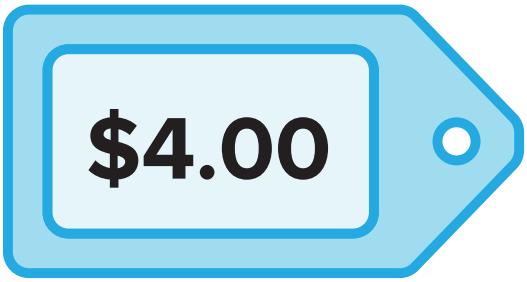

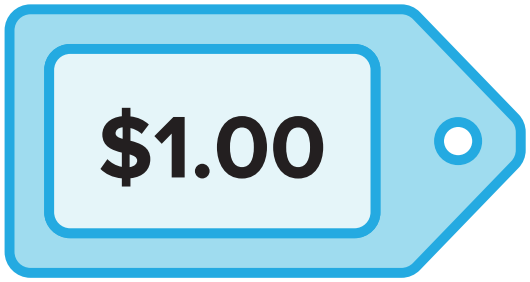

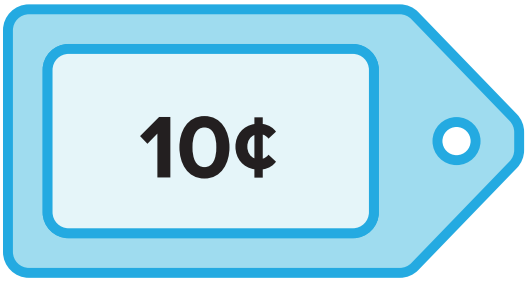

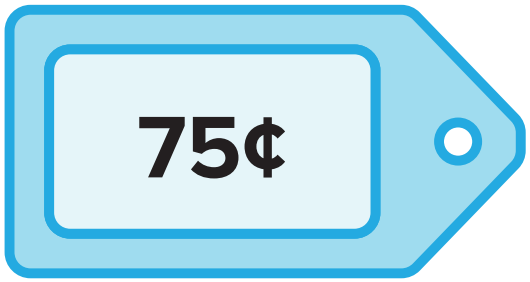

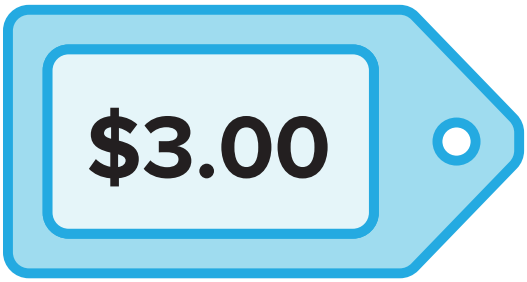

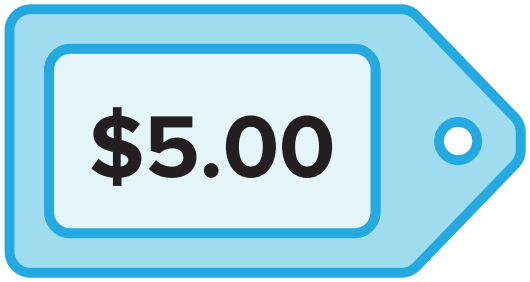

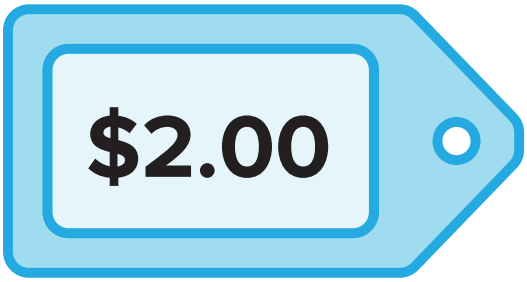

**Instructions:**

1. Look at the amount of money on each price tag.
2. Circle the price tag that has the **most** amount of money.

© Star Autism Support 2019. LINKS: Using a Computer

Name: _____

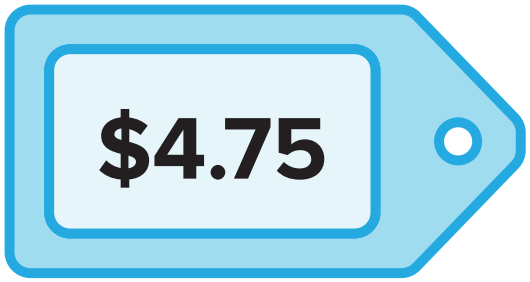

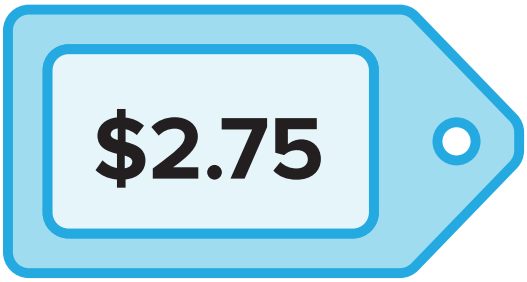

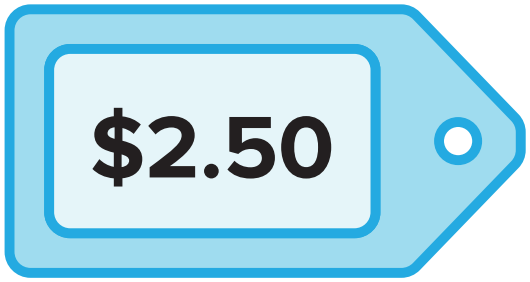

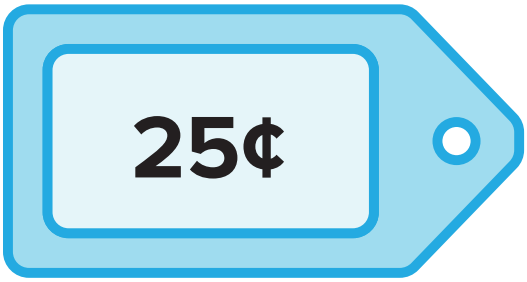

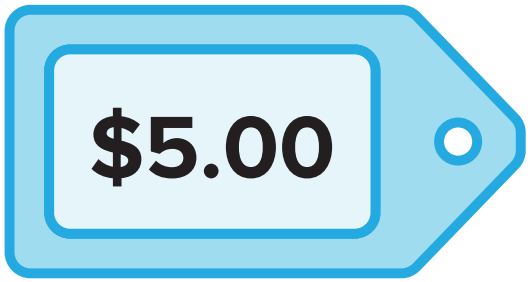

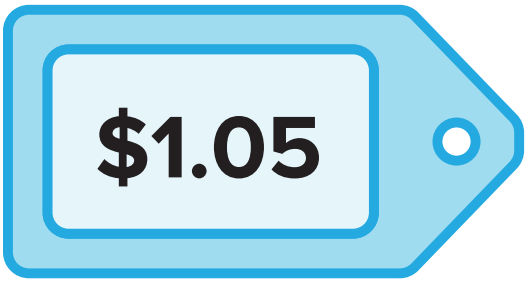

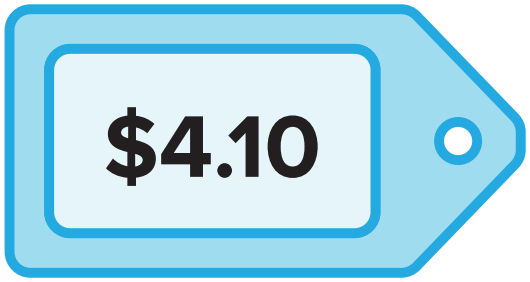

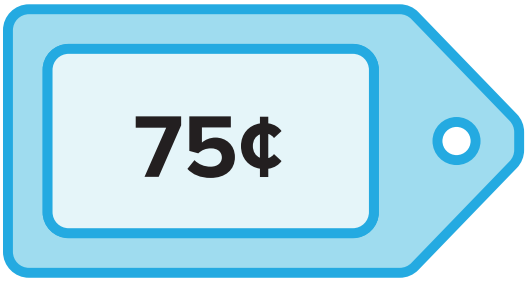

**Instructions:**

1. Look at the amount of money on each price tag.
2. Circle the price tag that has the **most** amount of money.

© Star Autism Support 2019. LINKS: Using a Computer

Name: _____

**Instructions:**

1. Count the money.
2. Write the amount on the line.
3. Draw a line to the price tag that has the matching amount.

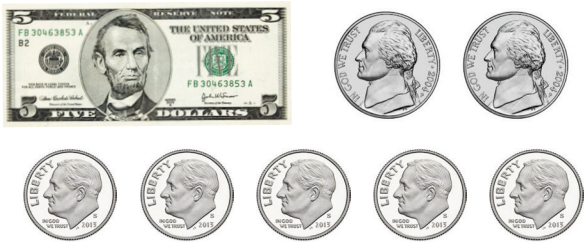

_____

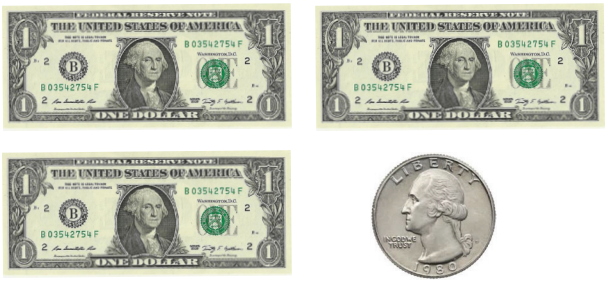

_____

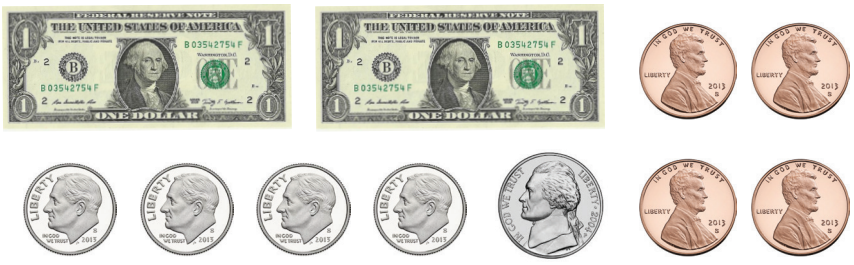

_____

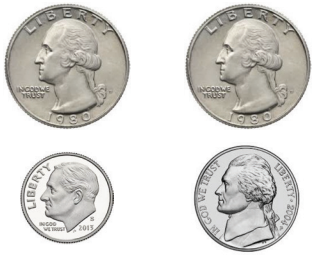

_____

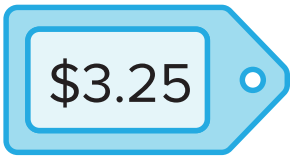


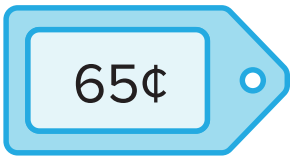


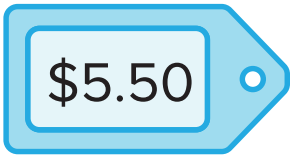


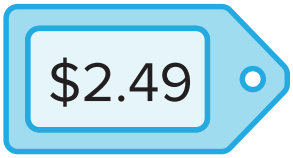




© Star Autism Support 2019. LINKS: Using a Computer

Name: _____

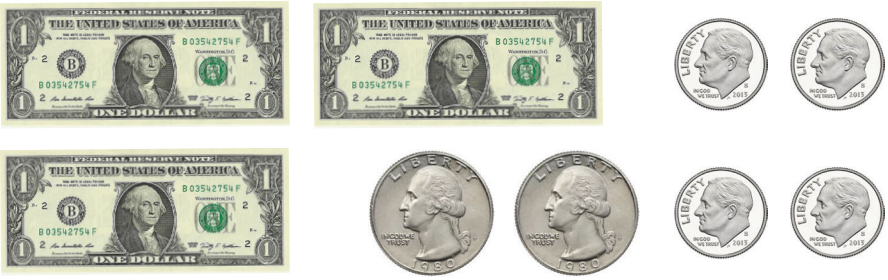

**Instructions:**

1. Count the money.
2. Write the amount on the line.
3. Draw a line to the price tag that has the matching amount.

$4.48

_____

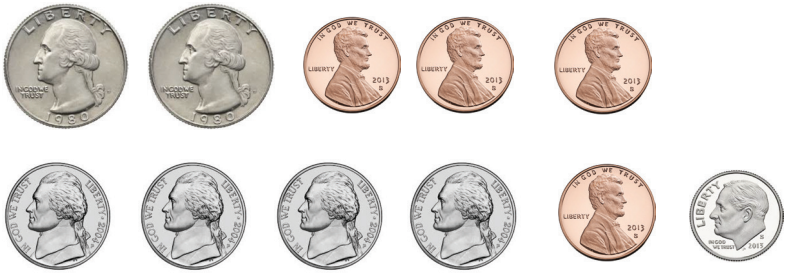

$3.90

_____

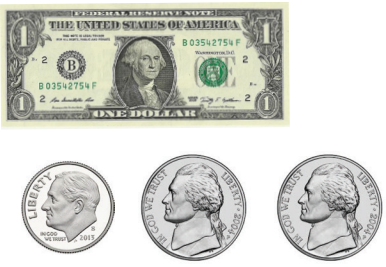

84¢

_____

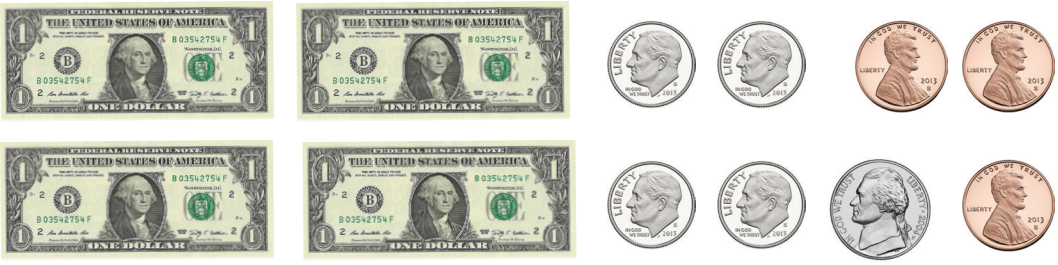

$1.20

_____



© Star Autism Support 2019. LINKS: Using a Computer

Name: _____

**Instructions:** Circle the coins and/or bills needed to match the amount on the price tag.

52¢

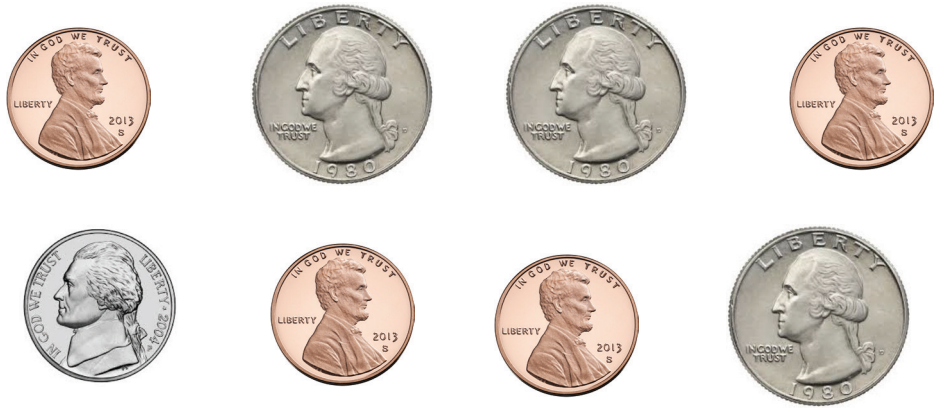

$5.35

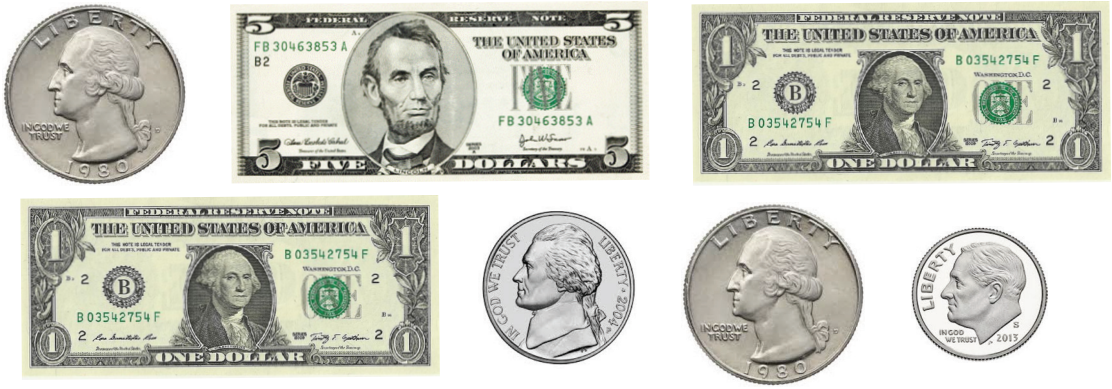

$2.56

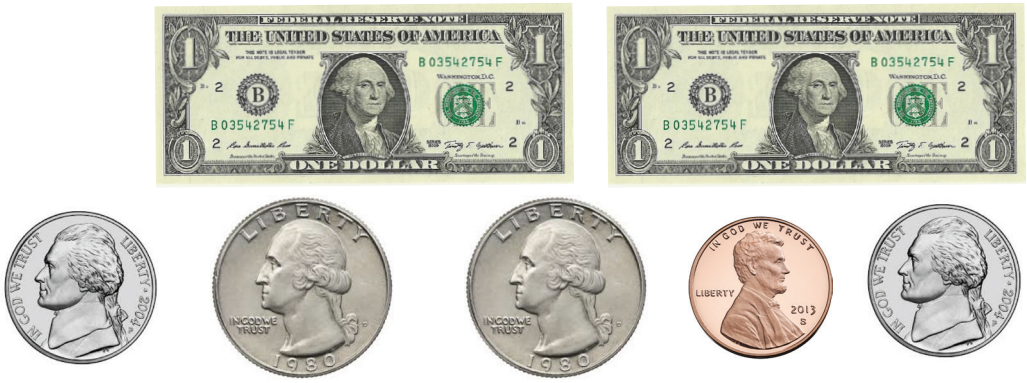

$1.20

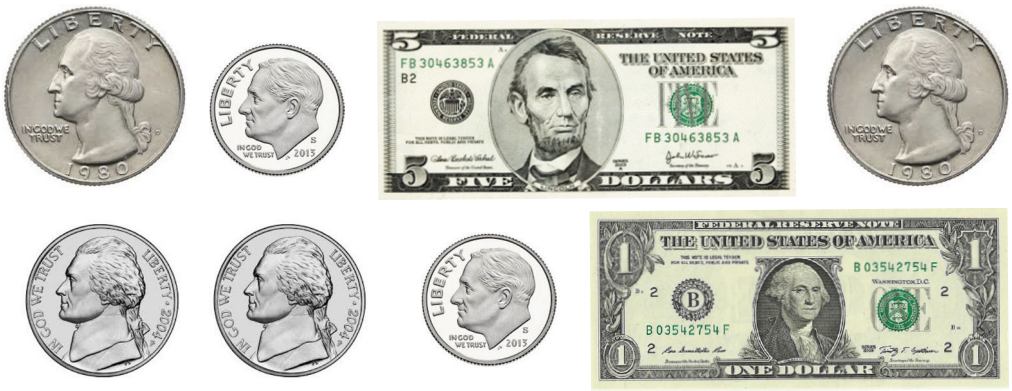



© Star Autism Support 2019. LINKS: Using a Computer

Name: _____

**Instructions:** Circle the coins and/or bills needed to buy the computer item.

56¢

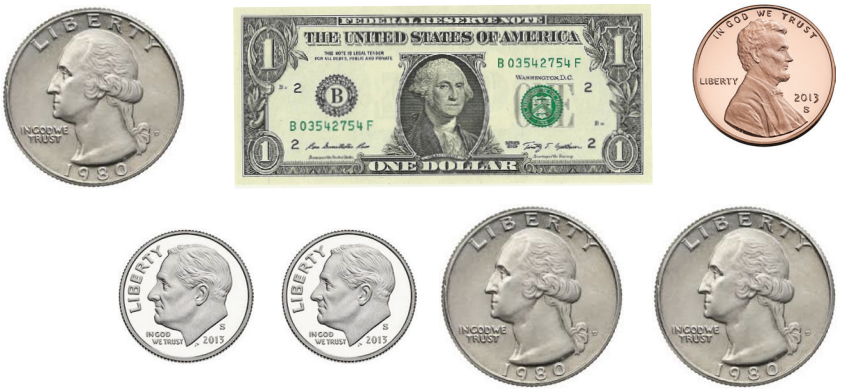

$5.00

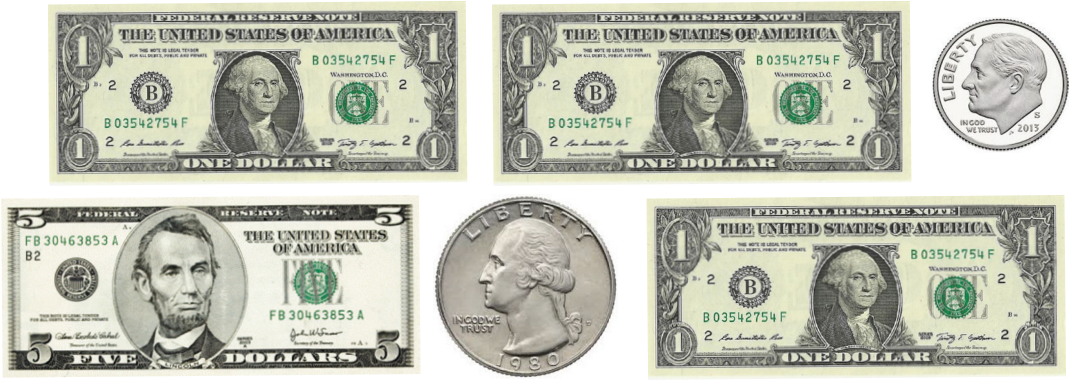

$2.30

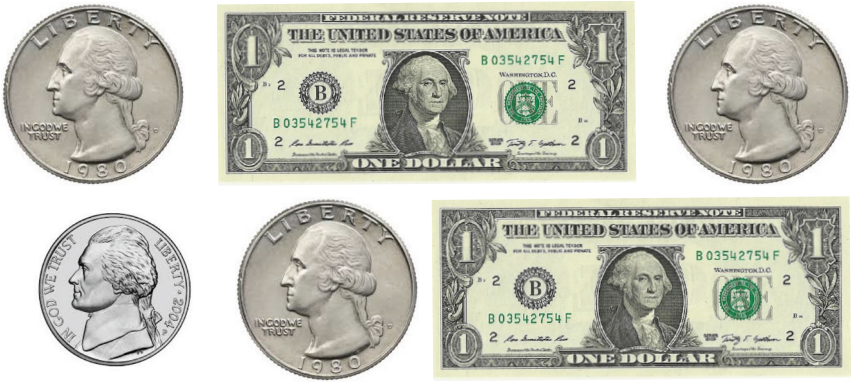

$5.15

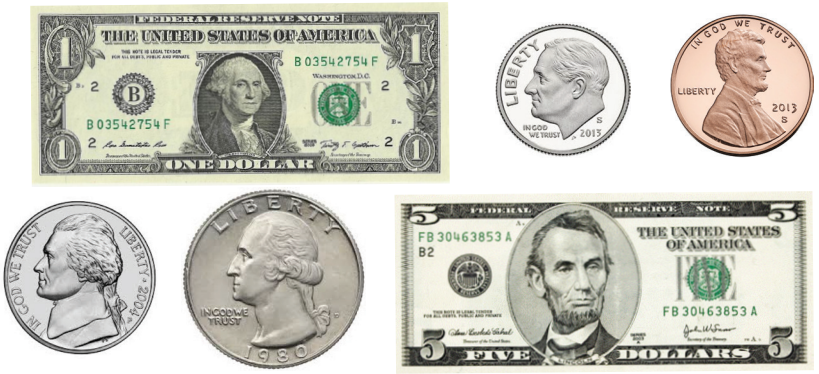



© Star Autism Support 2019. LINKS: Using a Computer

Name: _____

**Instructions:** Look at the numbers. Trace each circle on the keyboard, find the matching number, and draw a line to it.

5 1 9

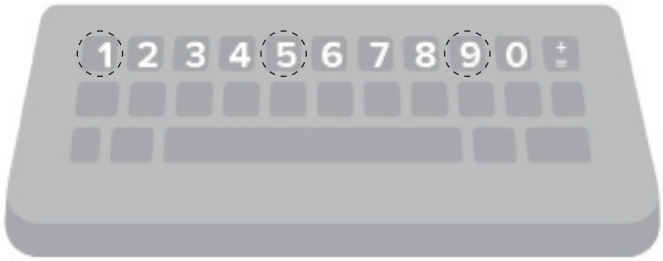


2 8 4

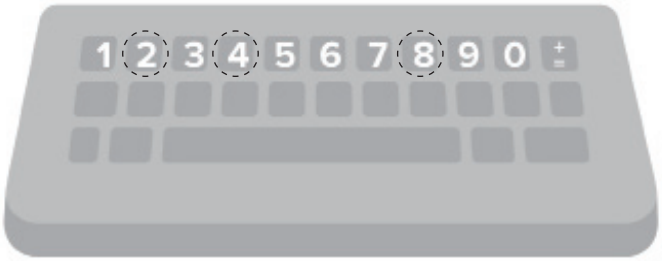


0 6 7

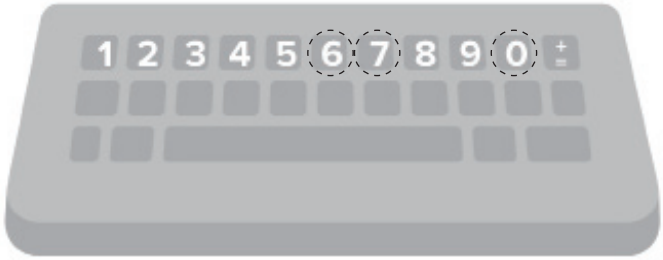


3 5 1

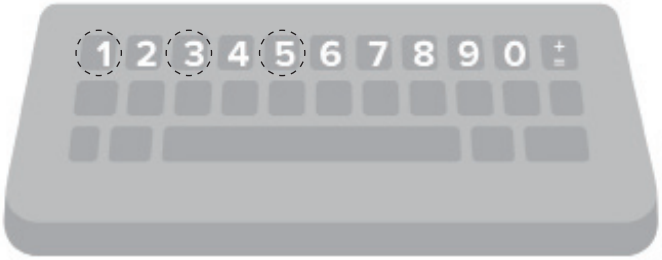


9 4 2

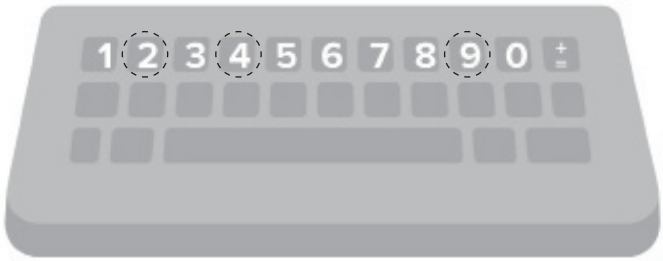


0 8 3

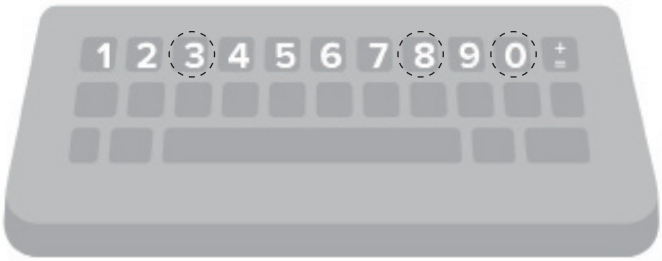




© Star Autism Support 2019. LINKS: Using a Computer

Name: _____

**Instructions:** Look at the numbers. Trace each circle on the keyboard, find the matching number, and draw a line to it.

6 2 0

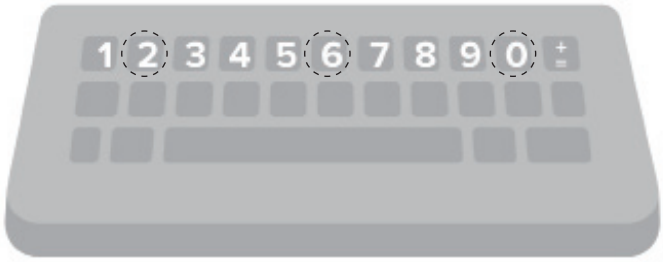


9 1 4

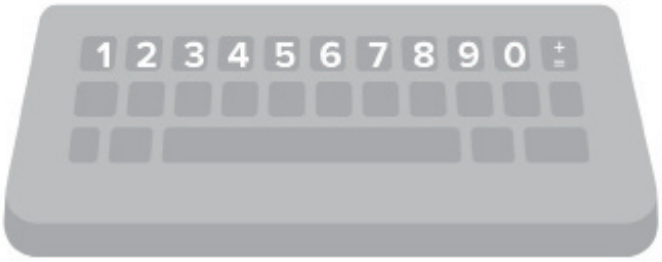


3 5 7

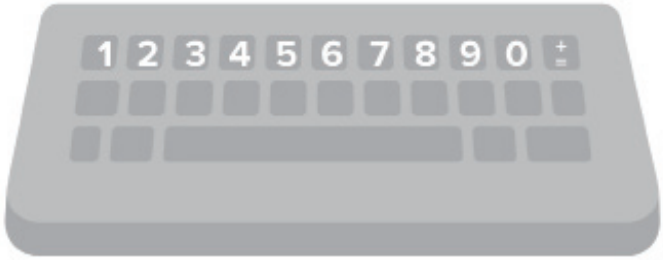


0 8 1

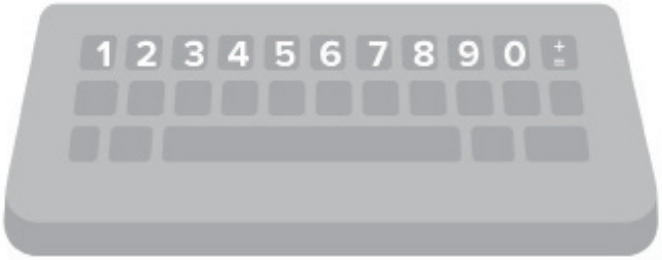


2 9 7

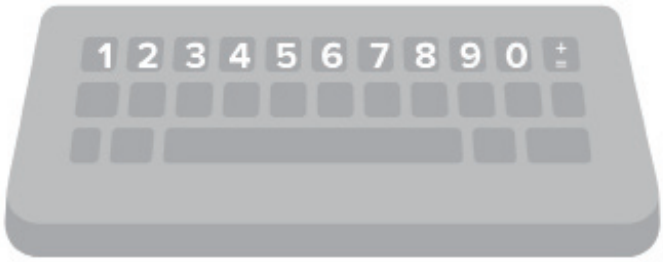


6 1 4

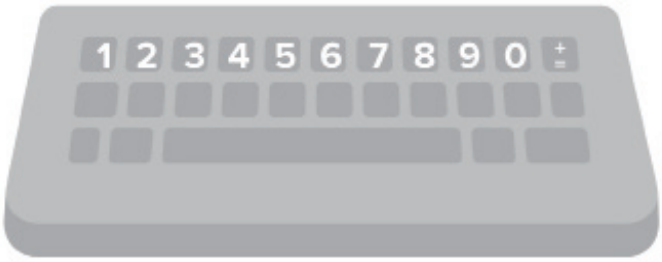




© Star Autism Support 2019. LINKS: Using a Computer

Name: _____

**Instructions:** Look at the numbers. Trace each circle on the keyboard, and then write the numbers on the lines above.

_____ _____ _____

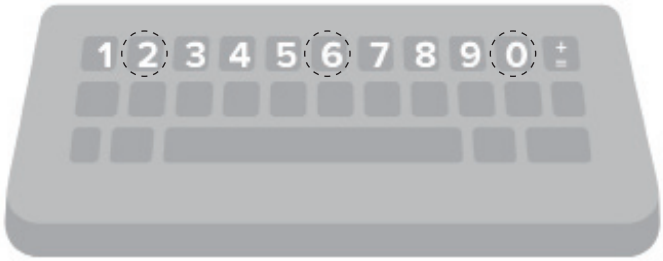


_____ _____ _____

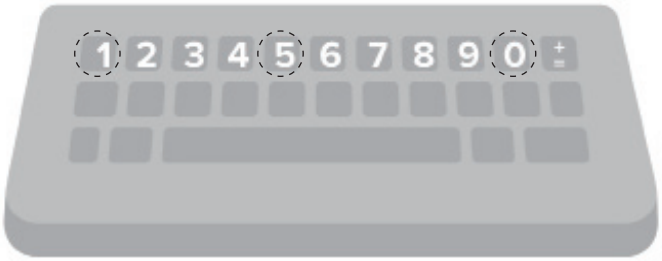


_____ _____ _____

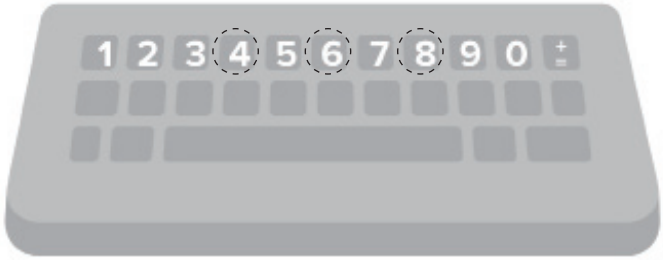


_____ _____ _____

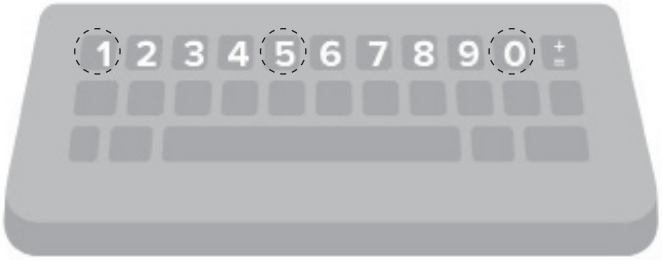


_____ _____ _____

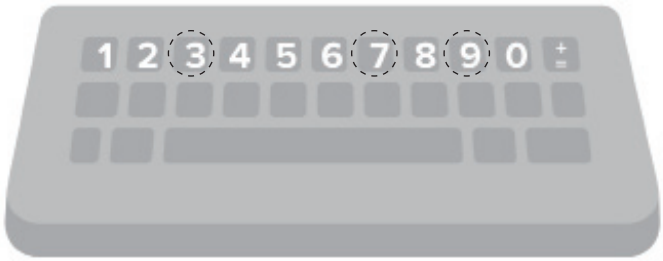


_____ _____ _____

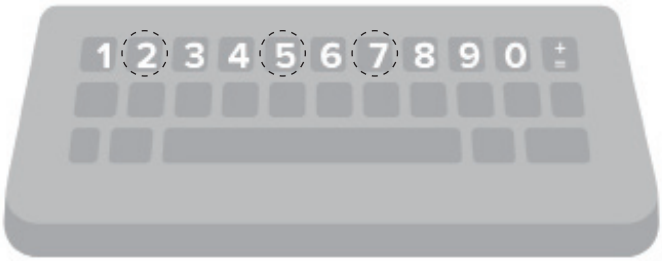




© Star Autism Support 2019. LINKS: Using a Computer