Name: _____

Instructions:

Count the dots on the dice, write the number on the line below the picture, and add.

1. 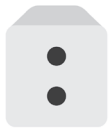 + 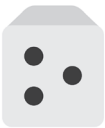 =

_____ _____ _____

2. 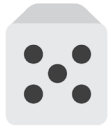 + 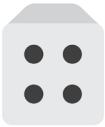 =

_____ _____ _____

3. 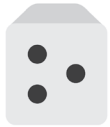 + 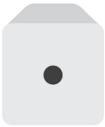 =

_____ _____ _____

4. 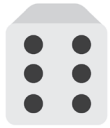 + 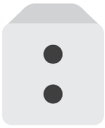 =

_____ _____ _____

© Star Autism Support 2016. LINKS: Playing a Game

Name: _____

Instructions:

Count the dots on the dice, write the number on the line below the picture, and add.

1. 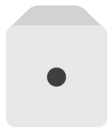 + 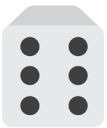 =

_____ _____ _____

2. 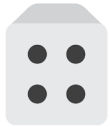 + 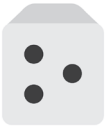 =

_____ _____ _____

3. 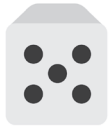 + 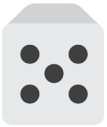 =

_____ _____ _____

4. 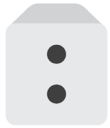 + 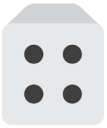 =

_____ _____ _____

© Star Autism Support 2016. LINKS: Playing a Game

Name: _____

Instructions:

Count the dots on the dice, write the number on the line below the picture, and add.

1. 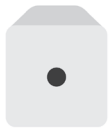 + 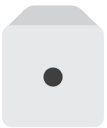 =

_____ _____ _____

2. 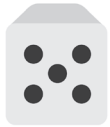 + 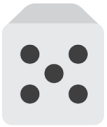 =

_____ _____ _____

3. 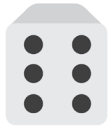 + 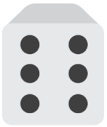 =

_____ _____ _____

4. 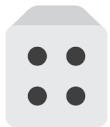 + 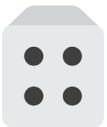 =

_____ _____ _____

© Star Autism Support 2016. LINKS: Playing a Game

Name: _____

Instructions:

Count the game pieces, write the number on the line below the picture, and add.

1.

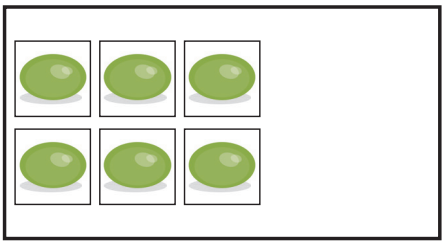

+

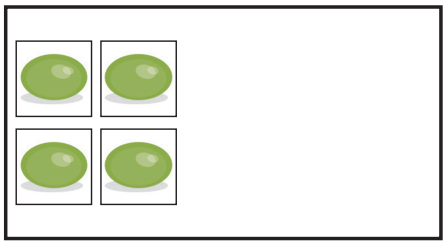

=

_____ _____ _____

2.

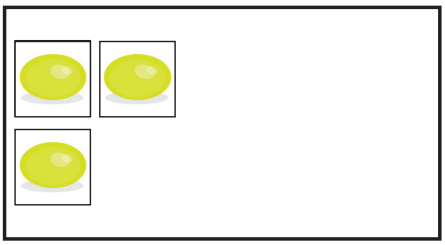

+

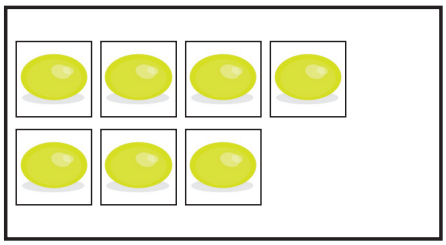

=

_____ _____ _____

3.

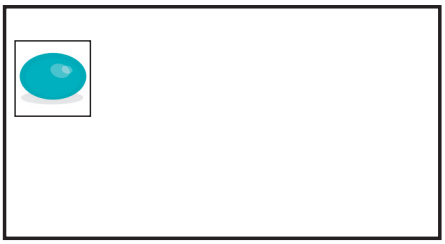

+

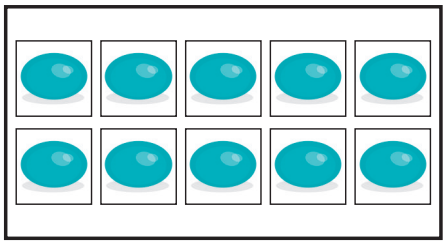

=

_____ _____ _____

4.

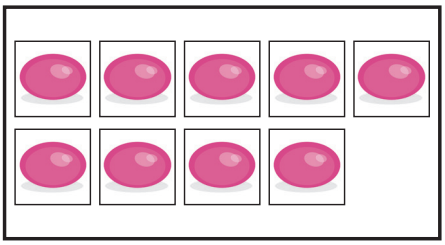

+

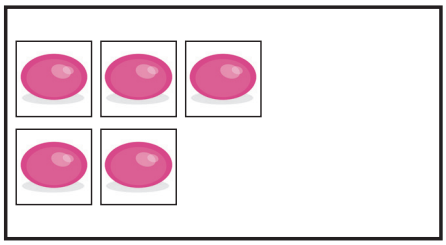

=

_____ _____ _____

© Star Autism Support 2016. LINKS: Playing a Game

Name: _____

Instructions:

Count the game pieces, write the number on the line below the picture, and add.

1.

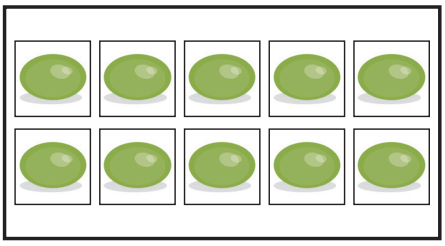

+

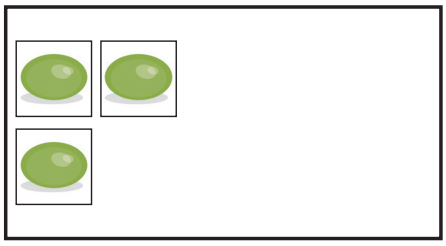

= _____

2.

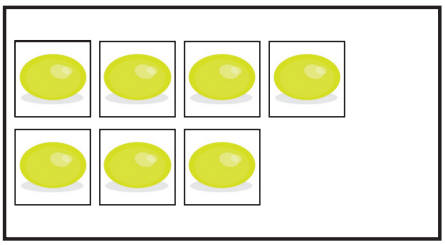

+

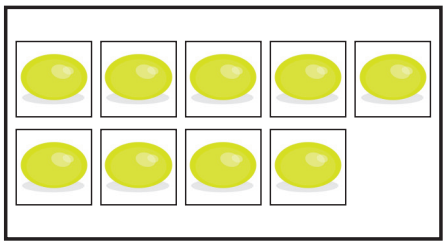

= _____

3.

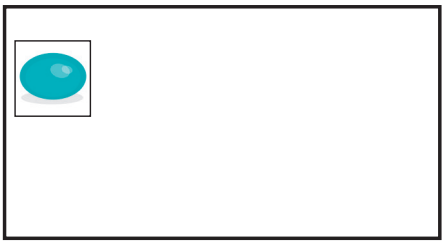

+

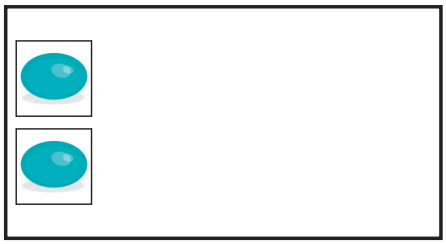

= _____

4.

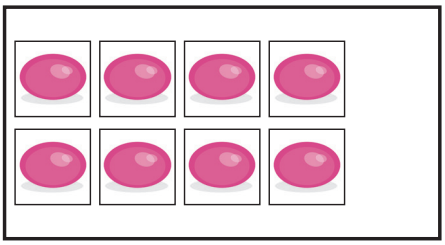

+

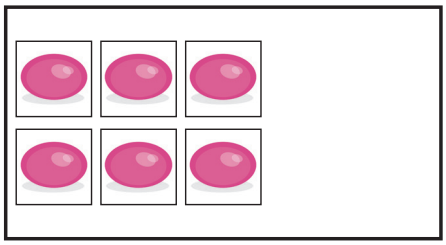

= _____

© Star Autism Support 2016. LINKS: Playing a Game

Name: _____

Instructions:

Count the game pieces, write the number on the line below the picture, and add.

1.

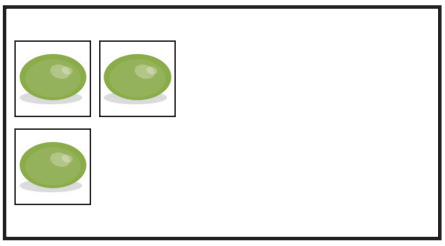

+

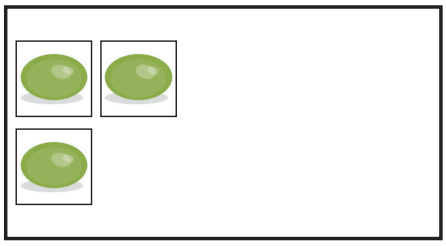

= _____

2.

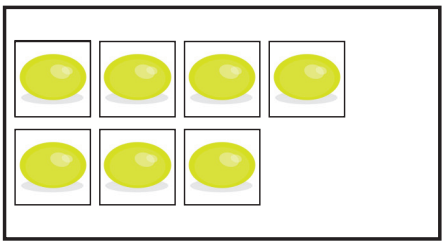

+

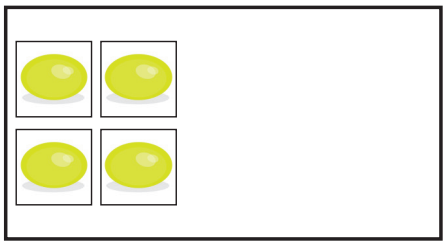

= _____

3.

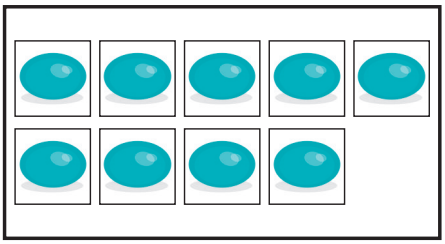

+

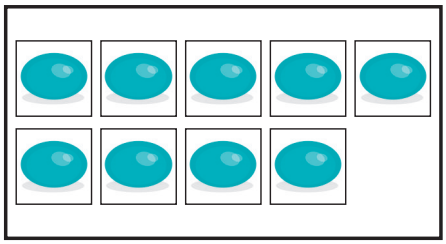

= _____

4.

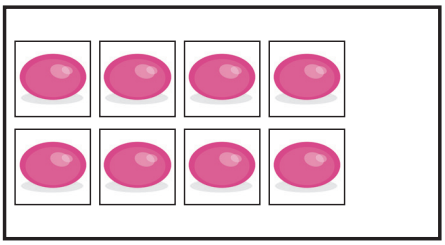

+

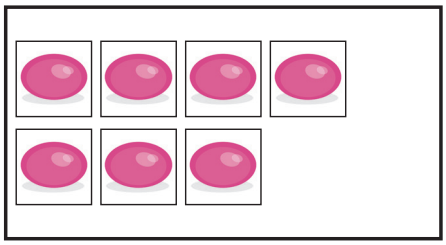

= _____

© Star Autism Support 2016. LINKS: Playing a Game

Name: _____

Instructions:

Count the game pieces. Write the number on the line and circle the picture that has the **MOST**.

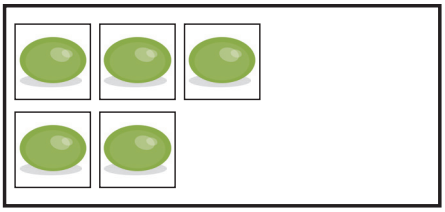

_____

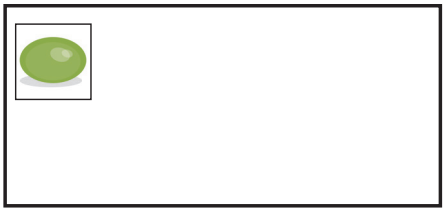

_____

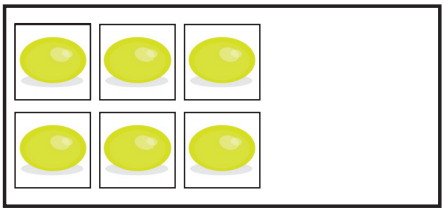

_____

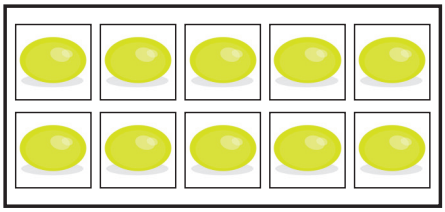

_____

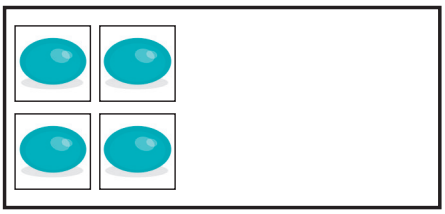

_____

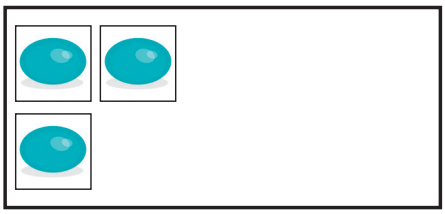

_____

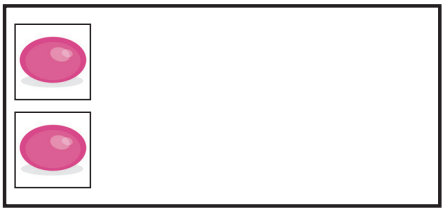

_____

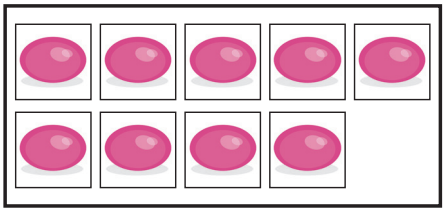

_____

© Star Autism Support 2016. LINKS: Playing a Game

Name: _____

Instructions:

Count the game pieces. Write the number on the line and circle the picture that has the **MOST**.

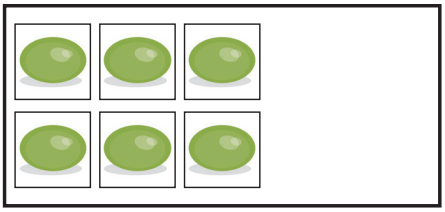

_____

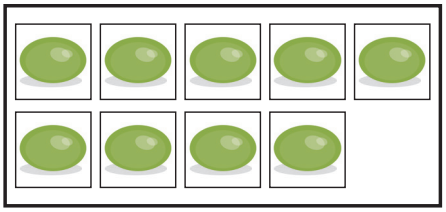

_____

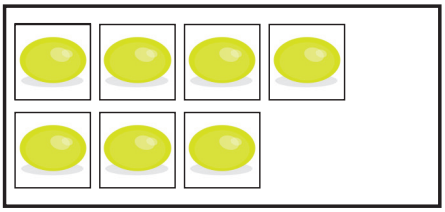

_____

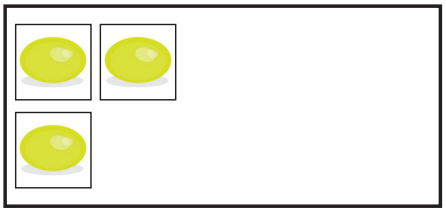

_____

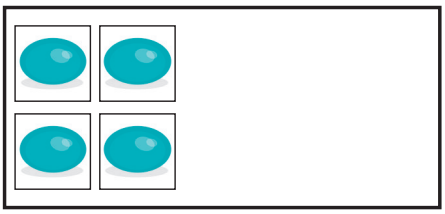

_____

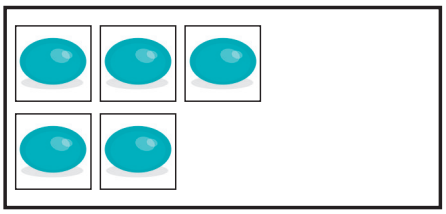

_____

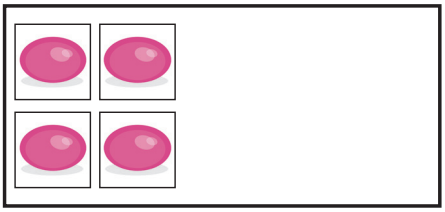

_____

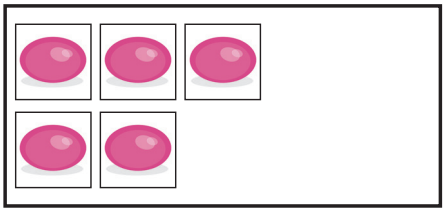

_____

© Star Autism Support 2016. LINKS: Playing a Game

Name: _____

Instructions:

Count the game pieces. Write the number on the line and circle the picture that has the **LEAST**.

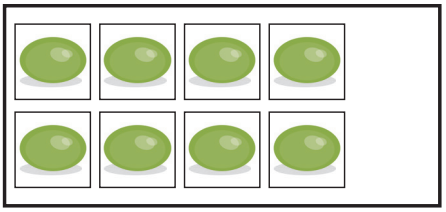

_____

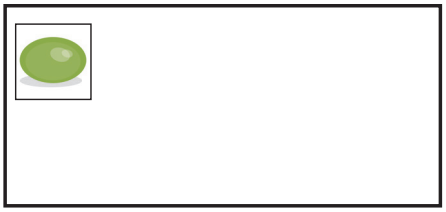

_____

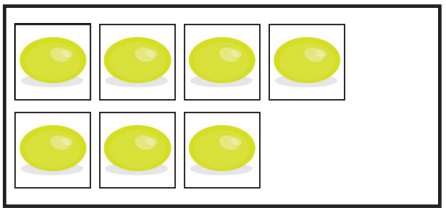

_____

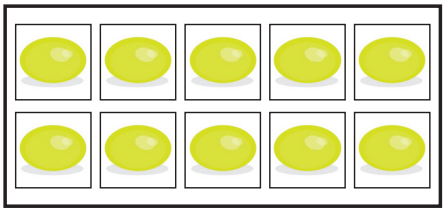

_____

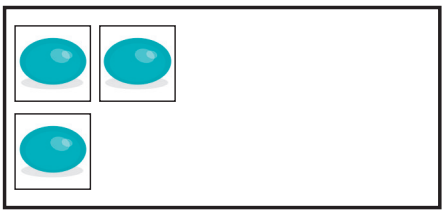

_____

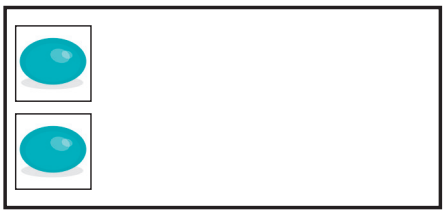

_____

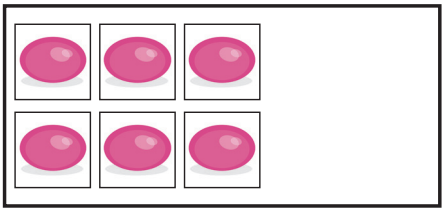

_____

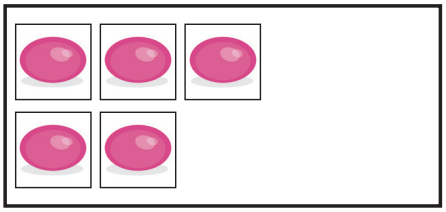

_____

© Star Autism Support 2016. LINKS: Playing a Game

Name: _____

Instructions:

Count the game pieces. Write the number on the line and circle the picture that has the **LEAST**.

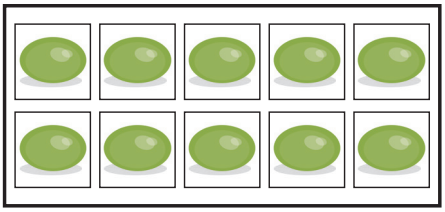

_____

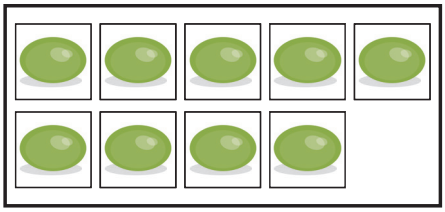

_____

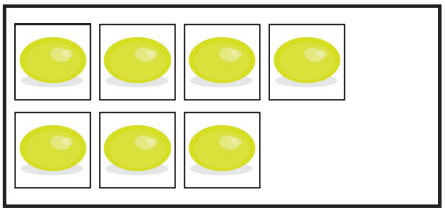

_____

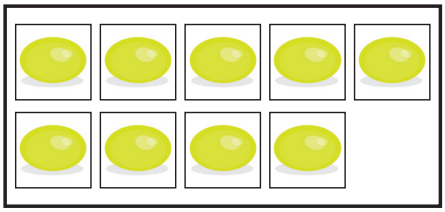

_____

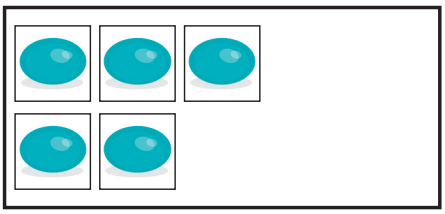

_____

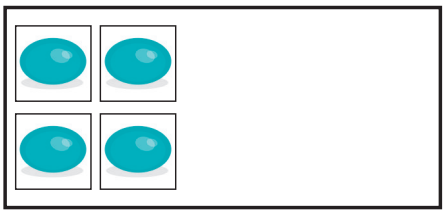

_____

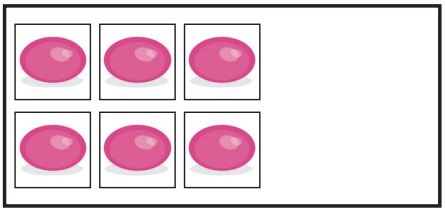

_____

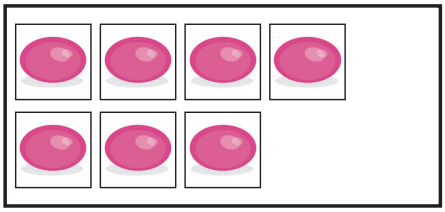

_____

© Star Autism Support 2016. LINKS: Playing a Game

Name: _____

Instructions:

Count the vocabulary pictures and write the number on the line.

1.

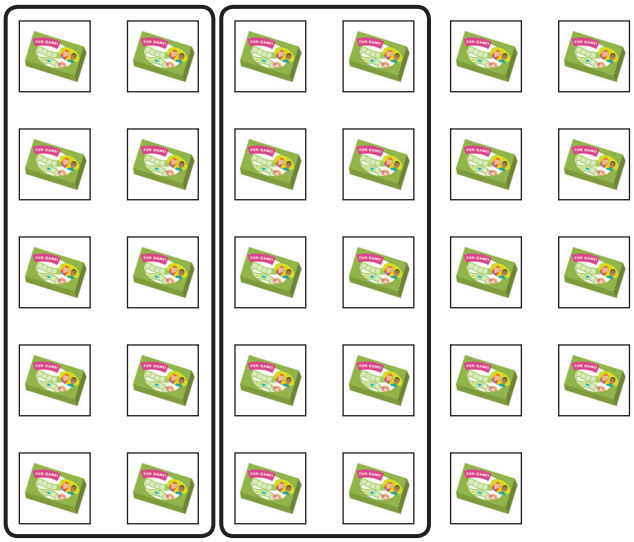

29

2.

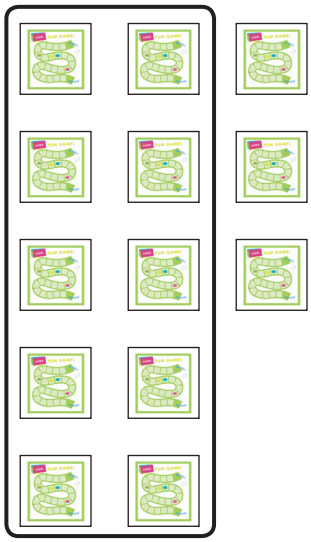

_____

3.

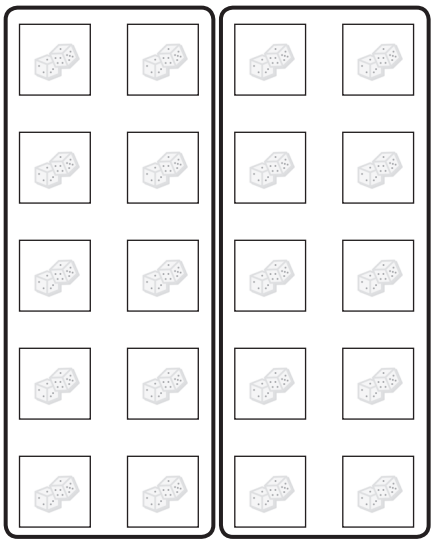

_____

4.

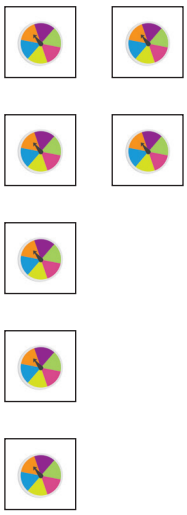

_____

© Star Autism Support 2016. LINKS: Playing a Game

Name: _____

Instructions:

Count the vocabulary pictures and write the number on the line.

1.

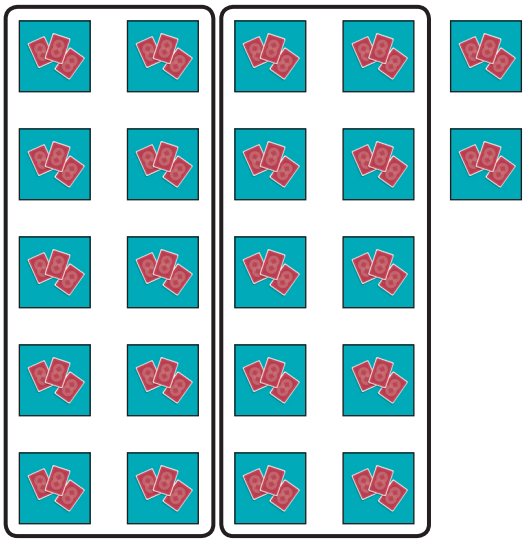

_____

2.

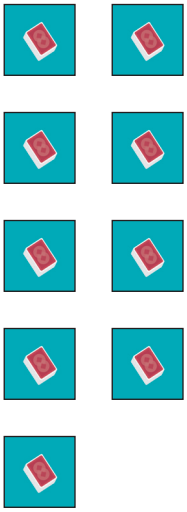

_____

3.

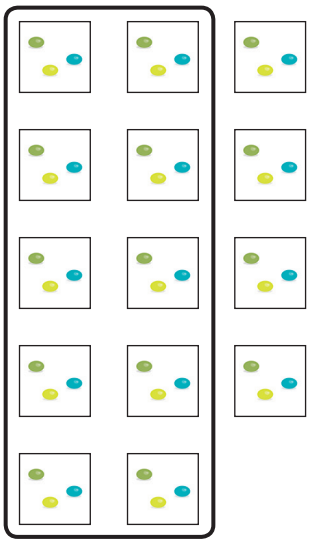

_____

4.

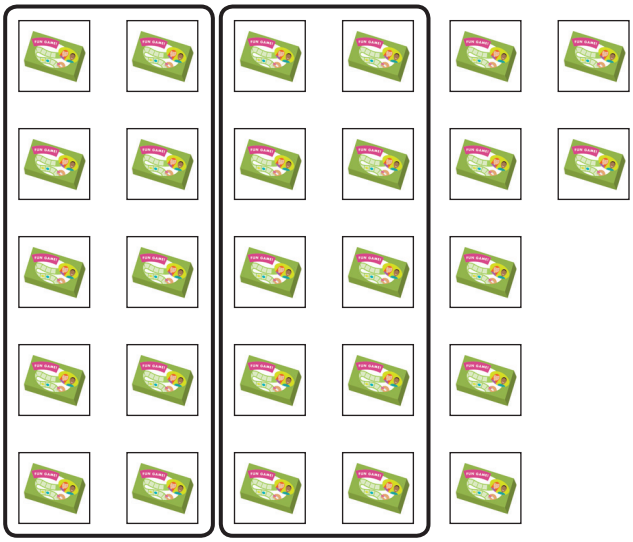

_____

© Star Autism Support 2016. LINKS: Playing a Game

Name: _____

Instructions:

Count the vocabulary pictures and write the number on the line.

1.

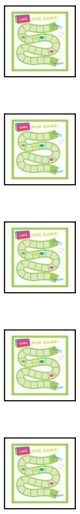

_____

2.

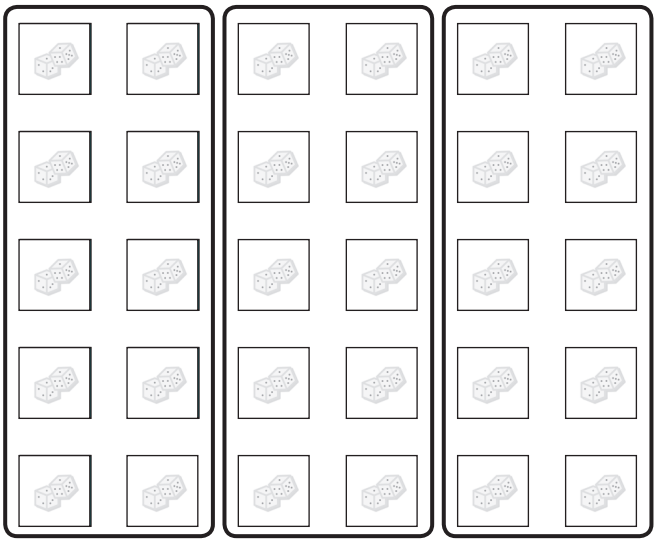

_____

3.

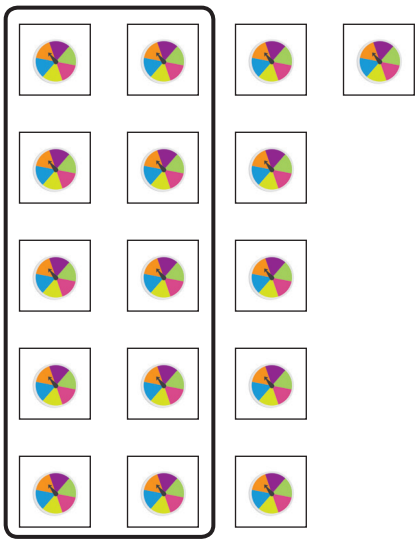

_____

4.

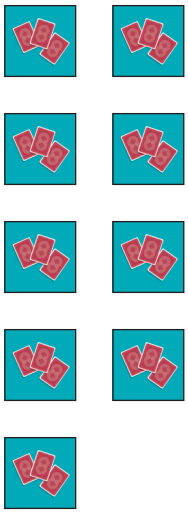

_____

© Star Autism Support 2016. LINKS: Playing a Game

Name: _____

Instructions:

Count the vocabulary pictures and write the number on the line.

1.

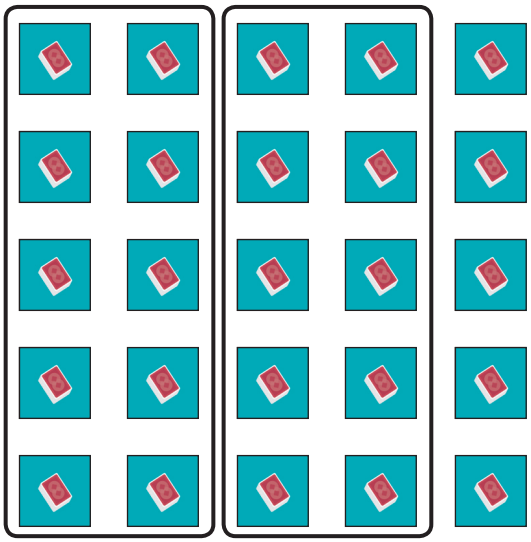

_____

2.

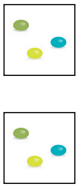

_____

3.

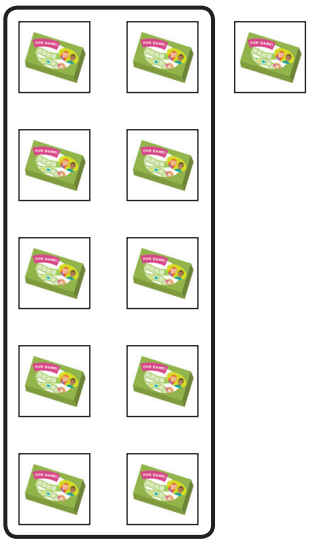

_____

4.

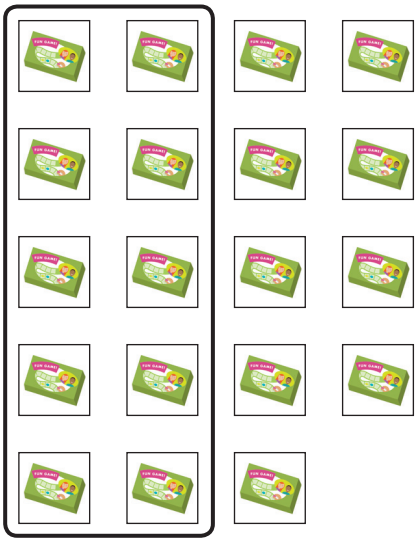

_____

© Star Autism Support 2016. LINKS: Playing a Game

Name: _____

Instructions:

Count the vocabulary pictures and write the number on the line.

1.

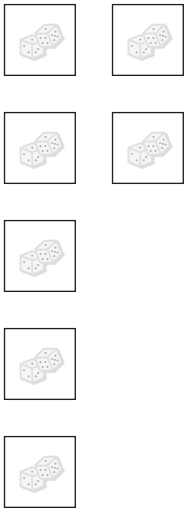

_____

2.

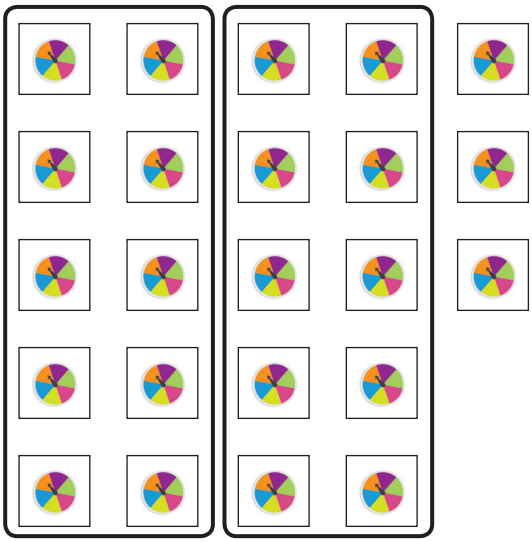

_____

3.

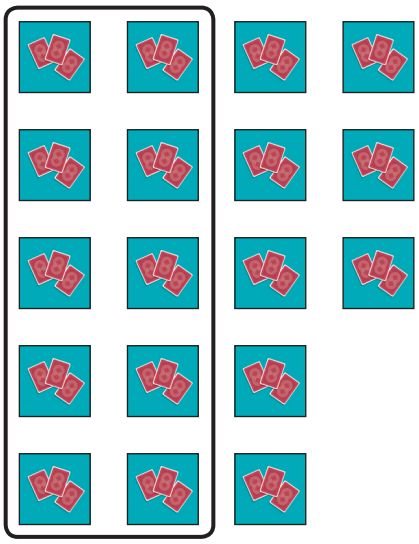

_____

4.

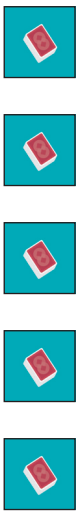

_____

© Star Autism Support 2016. LINKS: Playing a Game

Name: _____

Instructions:

Count the vocabulary pictures and write the number on the line.

1.

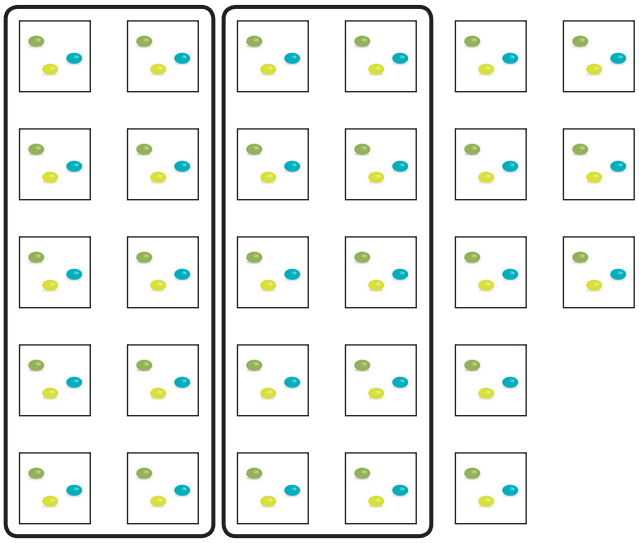

_____

2.

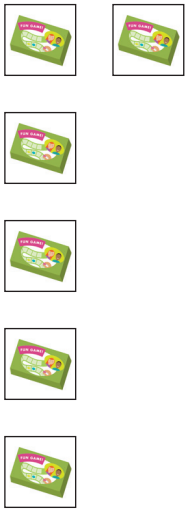

_____

3.

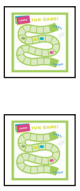

_____

4.

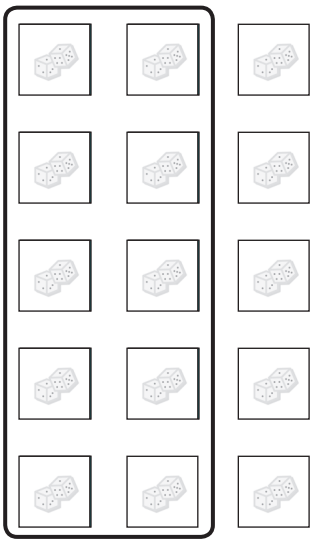

_____

© Star Autism Support 2016. LINKS: Playing a Game