Name: _____

Instructions:

Count the number of cooking equipment and circle the correct number.

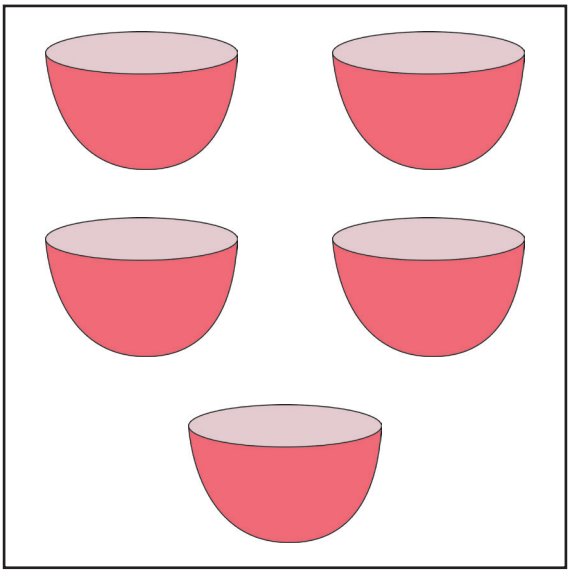

2 5 7

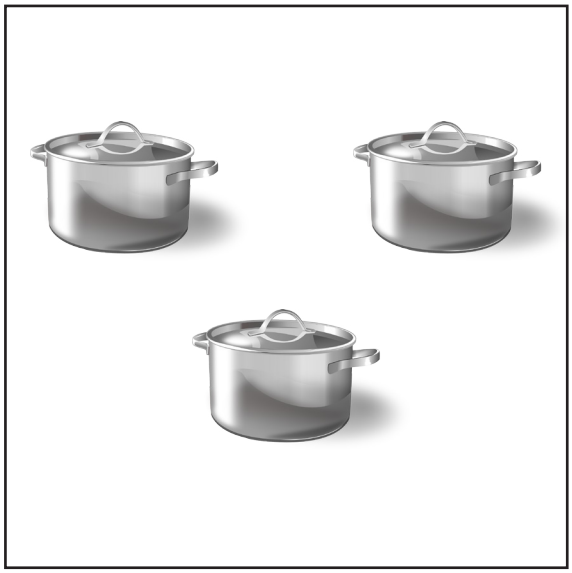

9 2 3

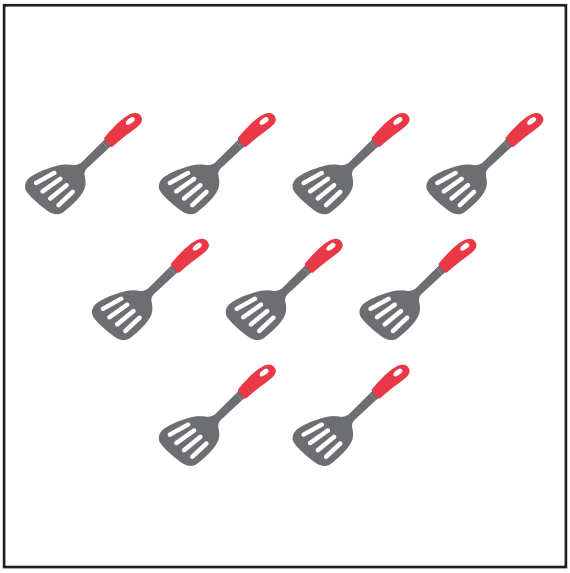

9 5 8

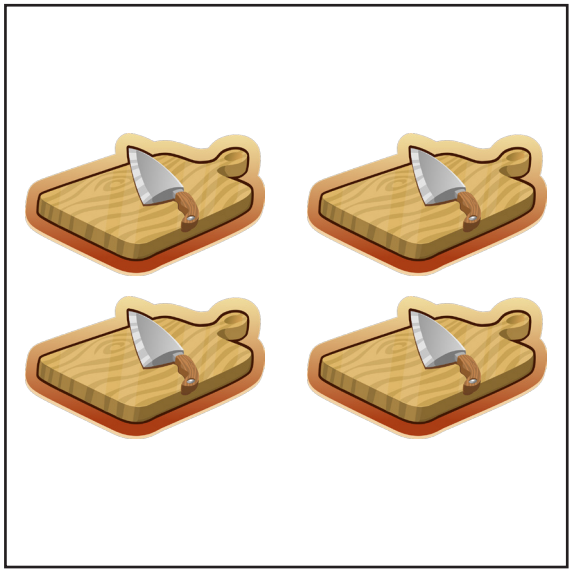

5 4 7

© Star Autism Support 2016. LINKS: Cooking

Name: _____

Instructions:

Count the number of cooking equipment and circle the correct number.

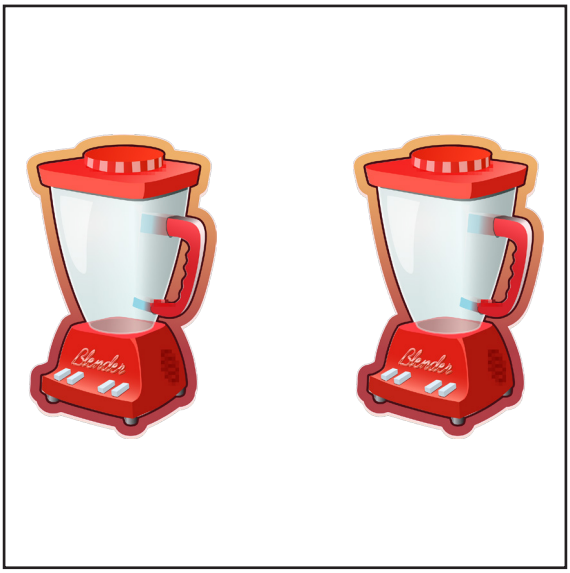

2 1 3

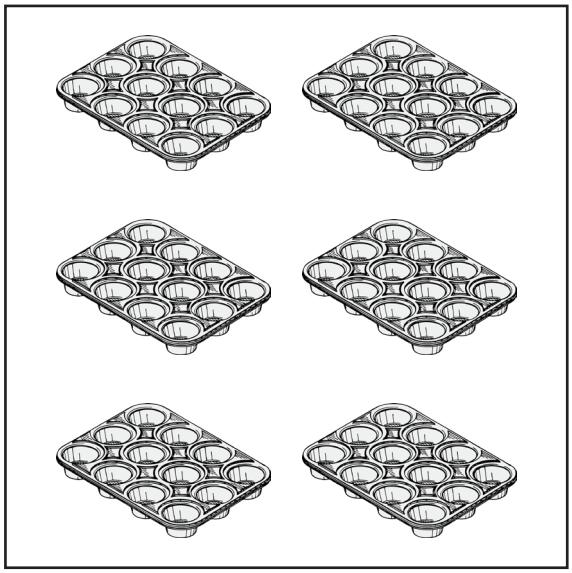

5 8 6

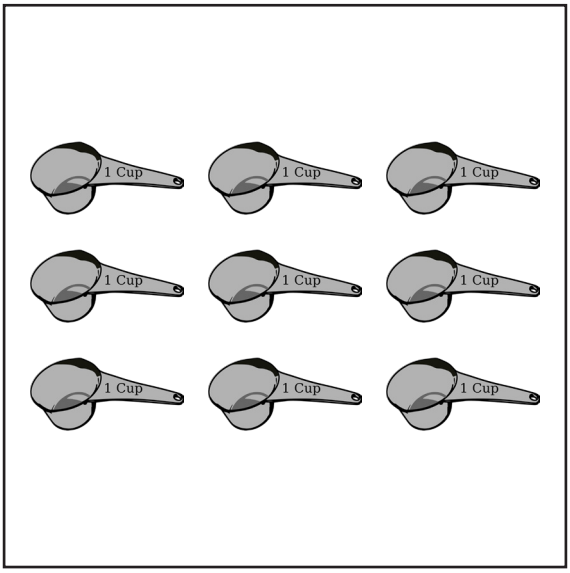

10 9 5

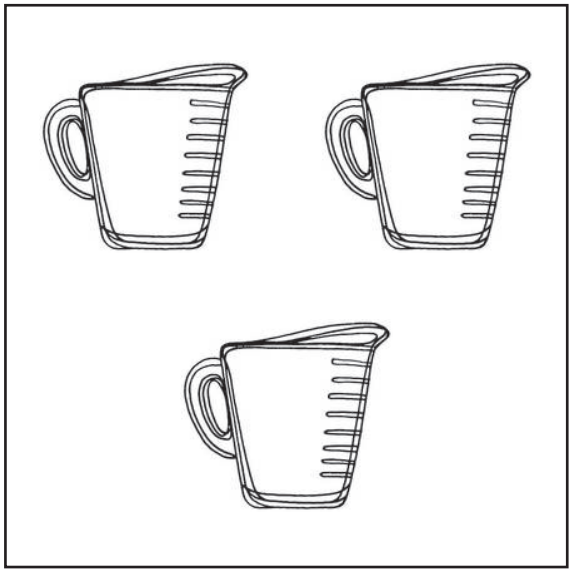

3 9 7

© Star Autism Support 2016. LINKS: Cooking

Name: _____

Instructions:

Count the number of cooking equipment and circle the correct number.

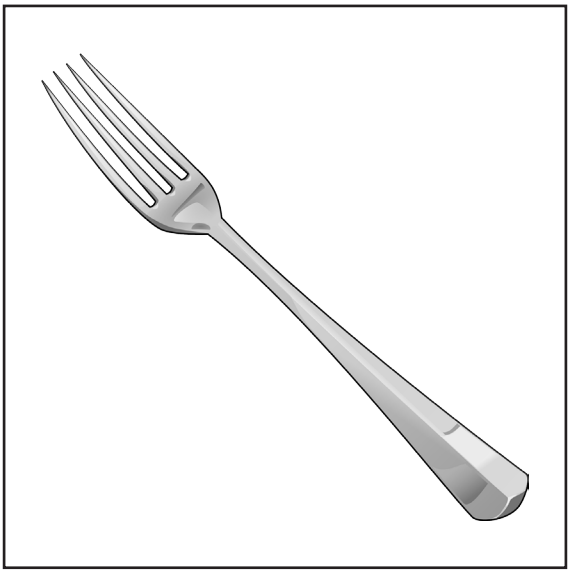

6 1 9

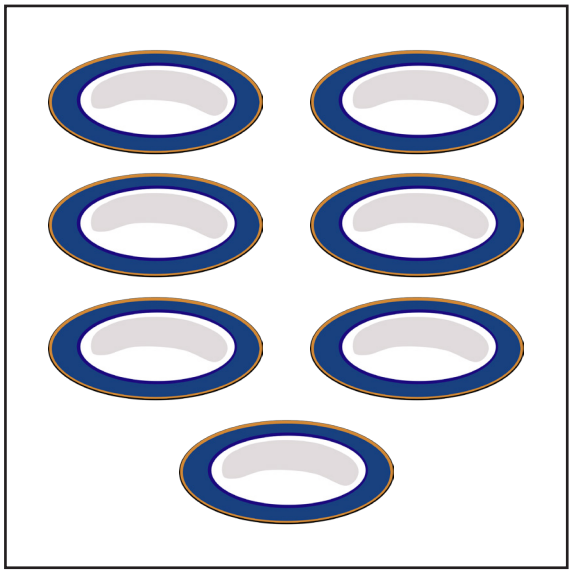

7 2 4

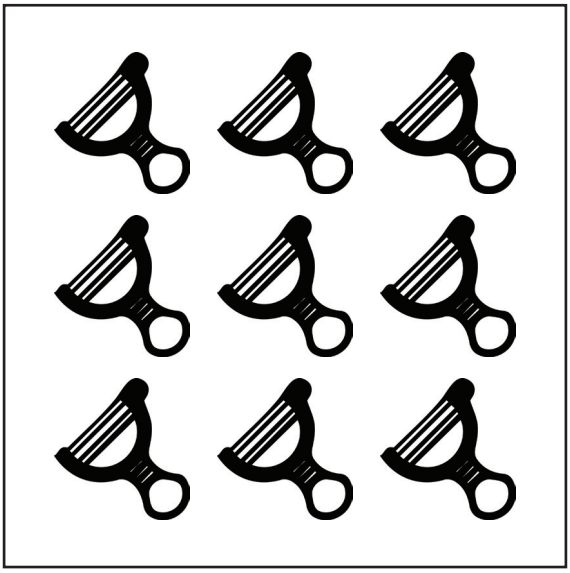

3 10 9

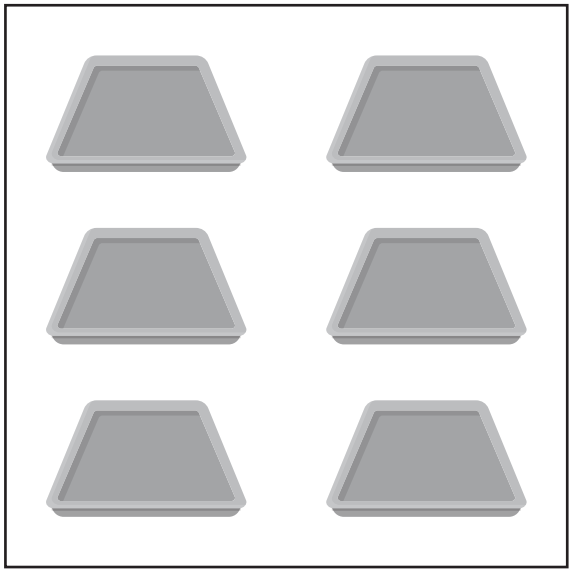

8 6 1

© Star Autism Support 2016. LINKS: Cooking

Name: _____

Instructions:

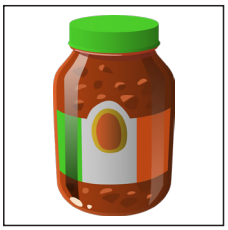

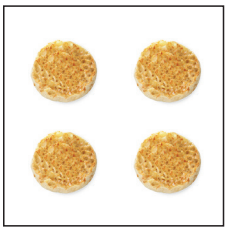

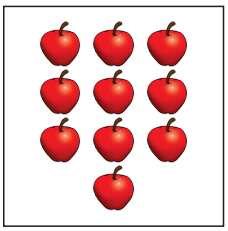

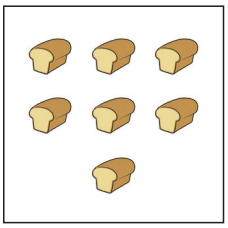

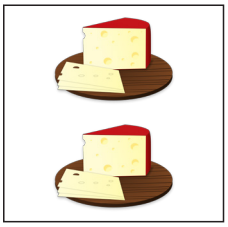

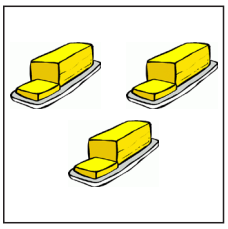

Count the number of ingredients in the box and draw a line to the matching number.

1

4

10

7

2

3

© Star Autism Support 2016. LINKS: Cooking

Name: _____

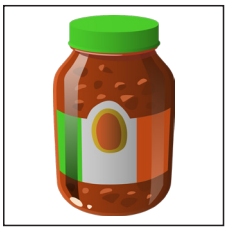

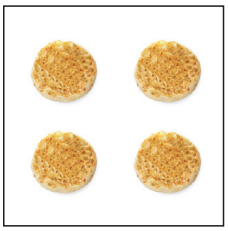

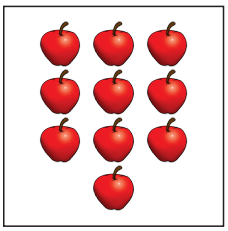

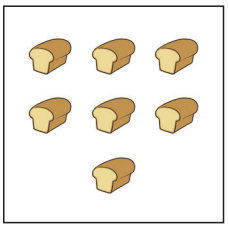

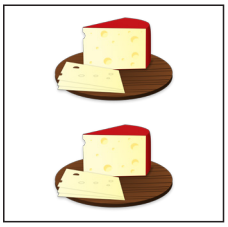

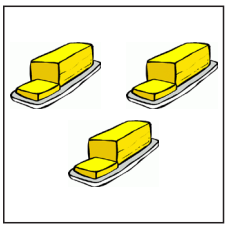

Instructions:

Count the number of ingredients in the box and draw a line to the matching number.

1

4

10

7

2

3

© Star Autism Support 2016. LINKS: Cooking

Name: _____

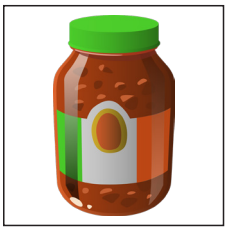

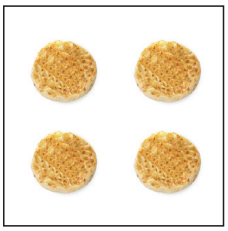

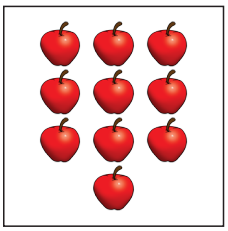

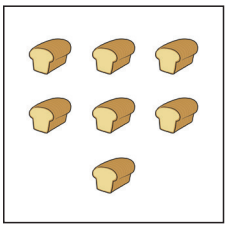

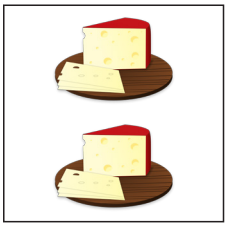

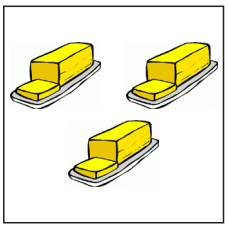

Instructions:

Count the number of ingredients in the box and draw a line to the matching number.

1

4

10

7

2

3

© Star Autism Support 2016. LINKS: Cooking

Name: _____

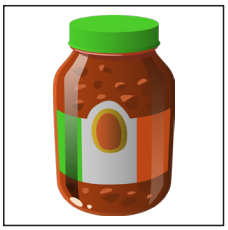

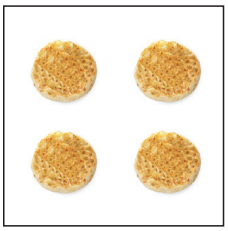

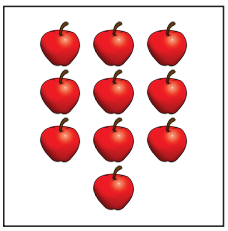

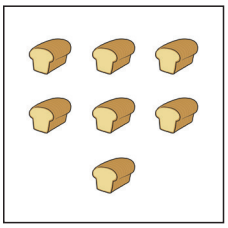

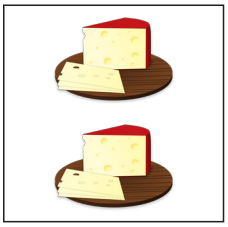

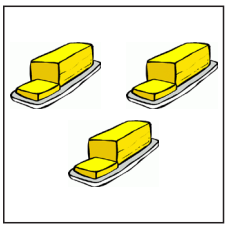

Instructions:

Count the number of ingredients in the box and draw a line to the matching number.

1

4

10

7

2

3

© Star Autism Support 2016. LINKS: Cooking

Name: _____

Instructions:

Count the number of ingredients in the box and draw a line to the matching number.

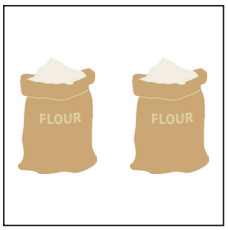

2

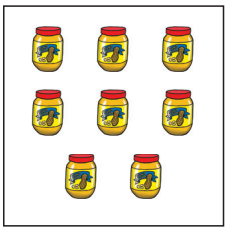

8

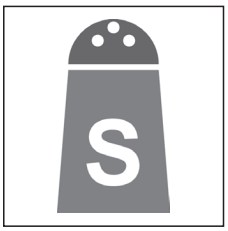

1

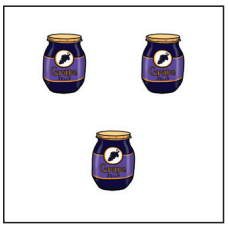

3

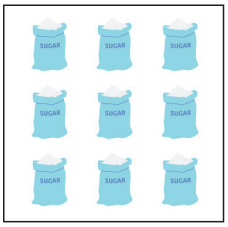

9

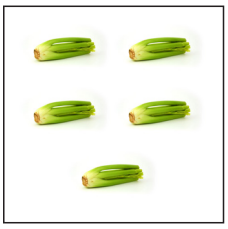

5

© Star Autism Support 2016. LINKS: Cooking

Name: _____

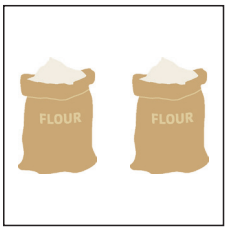

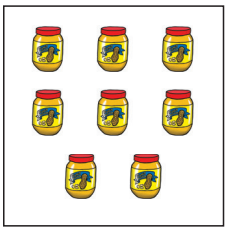

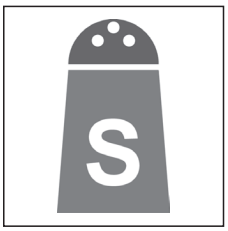

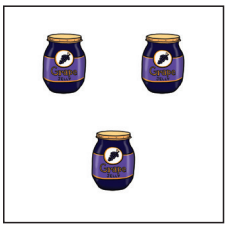

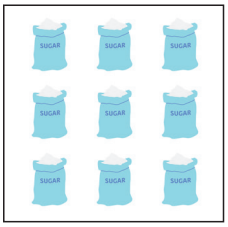

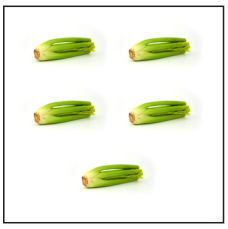

Instructions:

Count the number of ingredients in the box and draw a line to the matching number.

2

8

1

3

9

5

© Star Autism Support 2016. LINKS: Cooking

Name: _____

Instructions:

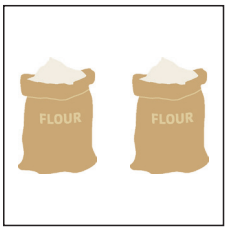

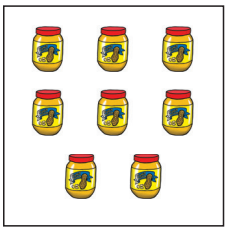

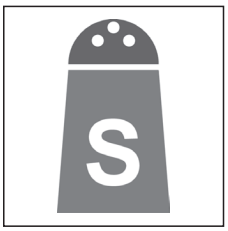

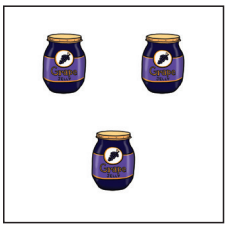

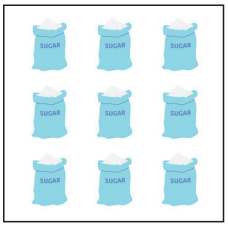

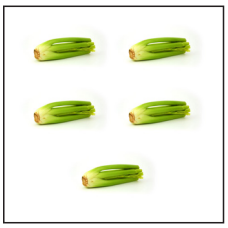

Count the number of ingredients in the box and draw a line to the matching number.

2

8

1

3

9

5

© Star Autism Support 2016. LINKS: Cooking

Name: _____

Instructions:

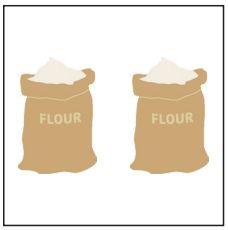

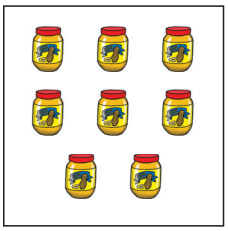

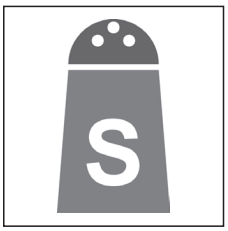

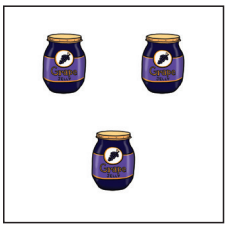

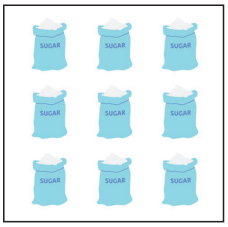

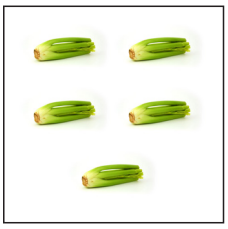

Count the number of ingredients in the box and draw a line to the matching number.

2

8

1

3

9

5

© Star Autism Support 2016. LINKS: Cooking

Name: _____

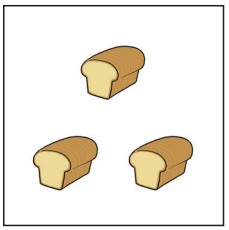

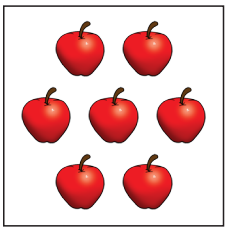

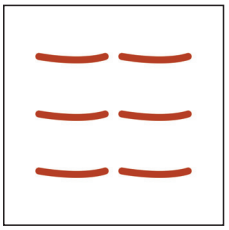

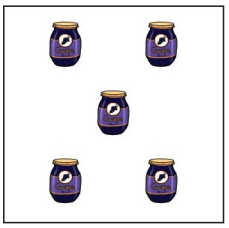

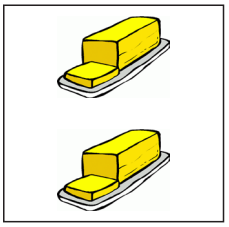

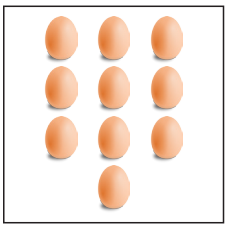

Instructions:

Count the number of ingredients in the box and draw a line to the matching number.

7

10

2

3

5

6

© Star Autism Support 2016. LINKS: Cooking

Name: _____

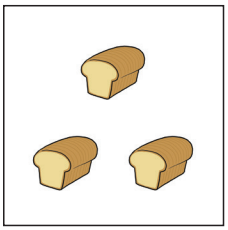

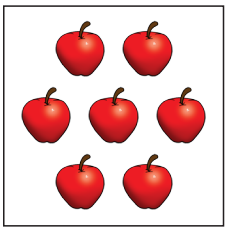

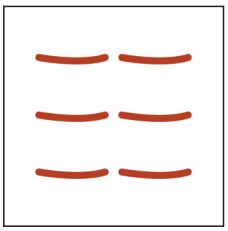

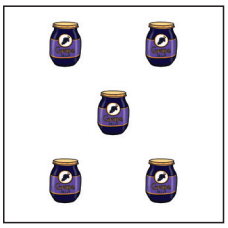

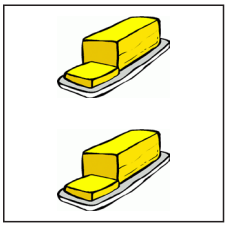

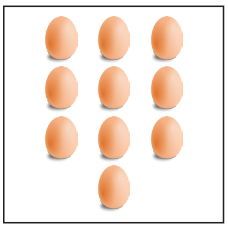

Instructions:

Count the number of ingredients in the box and draw a line to the matching number.

7

10

2

3

5

6

© Star Autism Support 2016. LINKS: Cooking

Name: _____

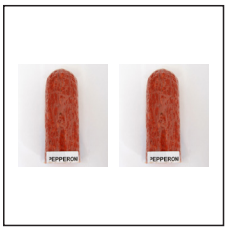

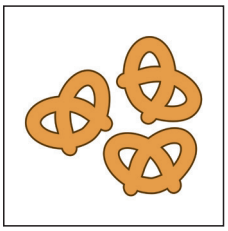

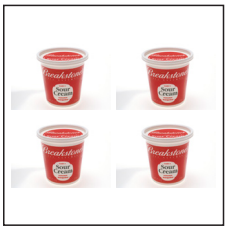

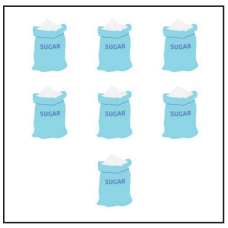

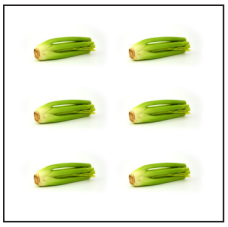

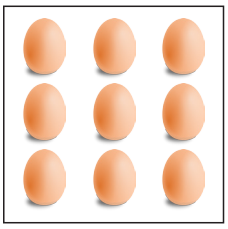

Instructions:

Count the number of ingredients in the box and draw a line to the matching number.

4

6

9

2

3

7

© Star Autism Support 2016. LINKS: Cooking

Name: _____

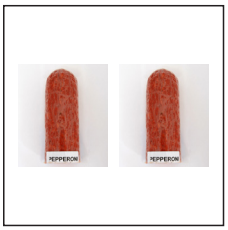

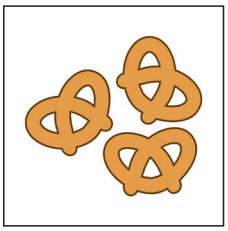

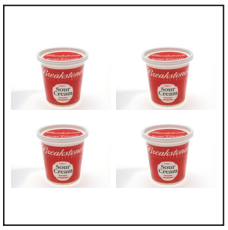

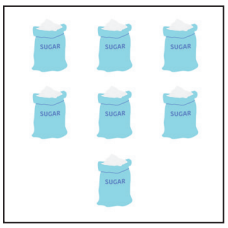

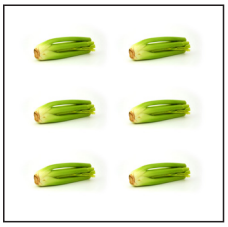

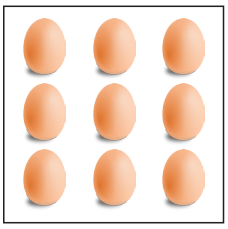

Instructions:

Count the number of ingredients in the box and draw a line to the matching number.

4

6

9

2

3

7

© Star Autism Support 2016. LINKS: Cooking

Name: _____

Instructions:

Count the number of cooking equipment in the box and draw a line to the matching number.

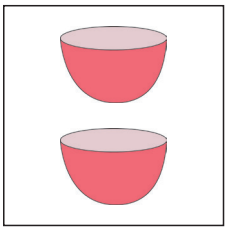

2

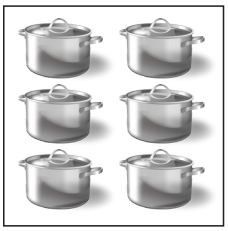

6

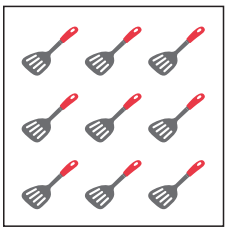

9

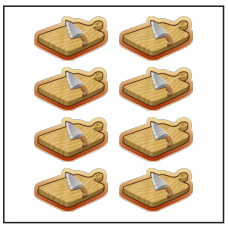

8

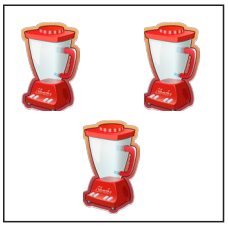

3

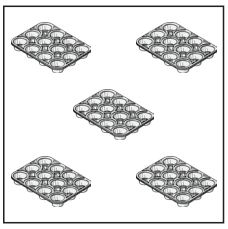

5

© Star Autism Support 2016. LINKS: Cooking

Name: _____

Instructions:

Count the number of cooking equipment in the box and draw a line to the matching number.

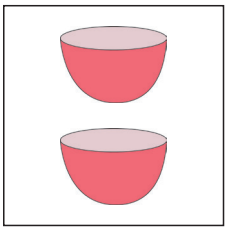

2

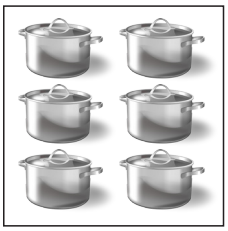

6

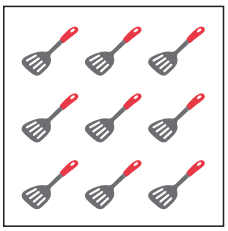

9

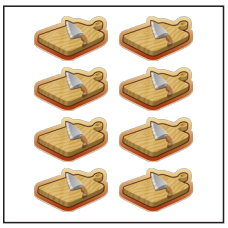

8

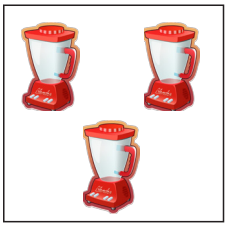

3

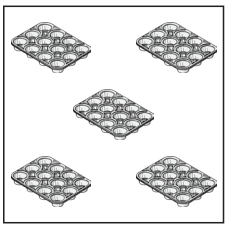

5

© Star Autism Support 2016. LINKS: Cooking

Name: _____

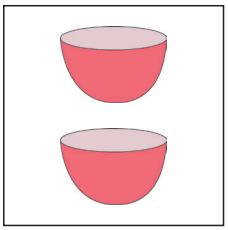

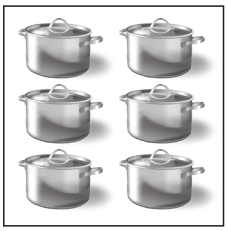

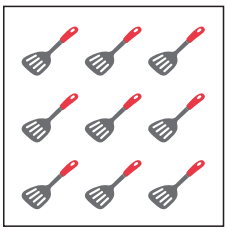

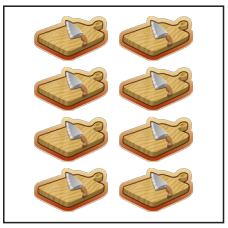

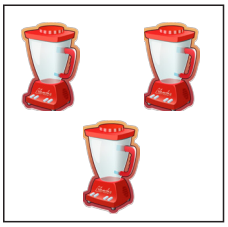

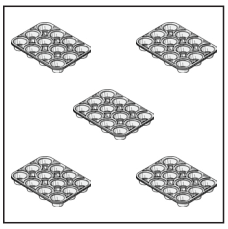

Instructions:

Count the number of cooking equipment in the box and draw a line to the matching number.

2

6

9

8

3

5

© Star Autism Support 2016. LINKS: Cooking

Name: _____

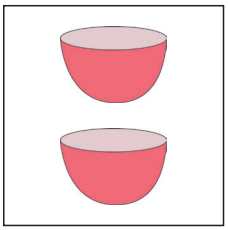

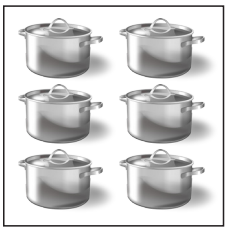

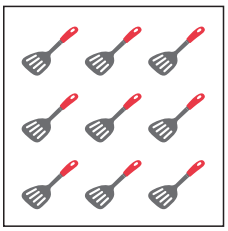

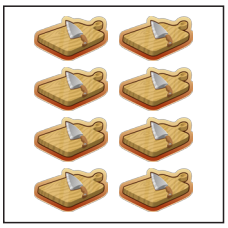

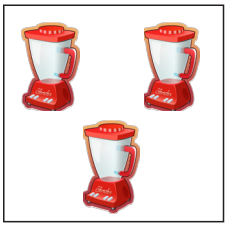

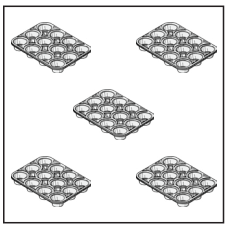

Instructions:

Count the number of cooking equipment in the box and draw a line to the matching number.

2

6

9

8

3

5

© Star Autism Support 2016. LINKS: Cooking

Name: _____

Instructions:

Count the number of cooking equipment in the box and draw a line to the matching number.

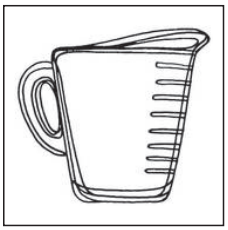

1

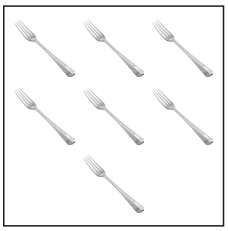

7

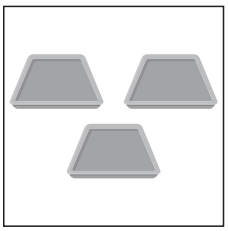

3

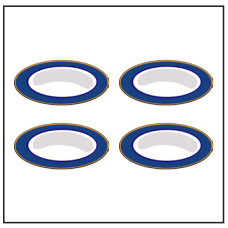

4

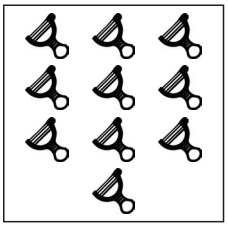

10

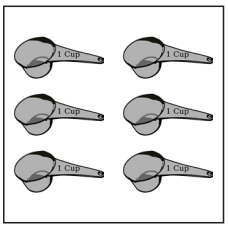

6

© Star Autism Support 2016. LINKS: Cooking

Name: _____

Instructions:

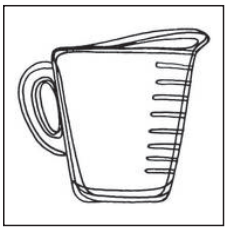

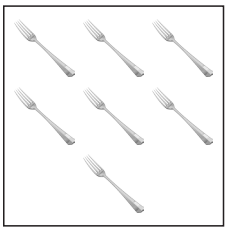

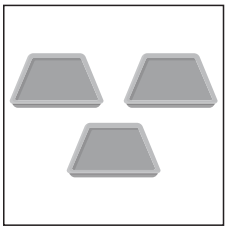

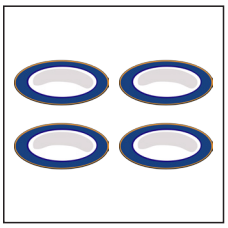

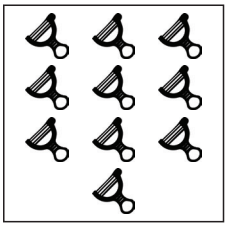

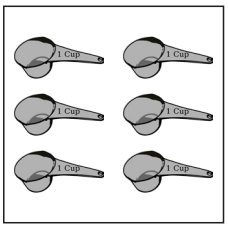

Count the number of cooking equipment in the box and draw a line to the matching number.

1

7

3

4

10

6

© Star Autism Support 2016. LINKS: Cooking

Name: _____

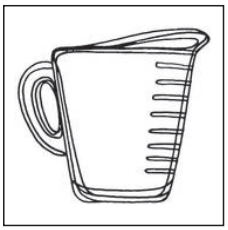

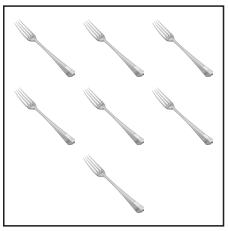

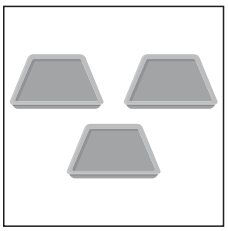

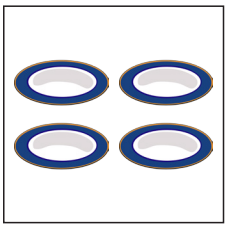

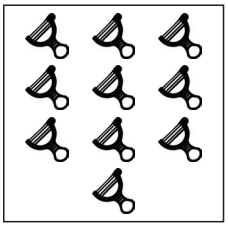

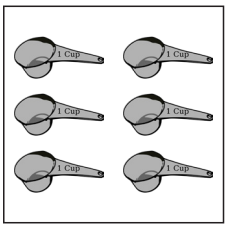

Instructions:

Count the number of cooking equipment in the box and draw a line to the matching number.

1

7

3

4

10

6

© Star Autism Support 2016. LINKS: Cooking

Name: _____

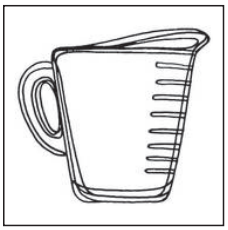

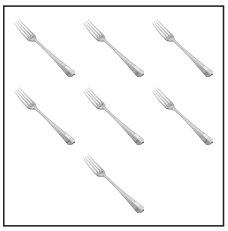

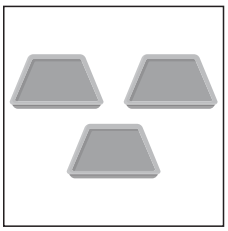

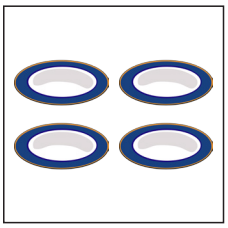

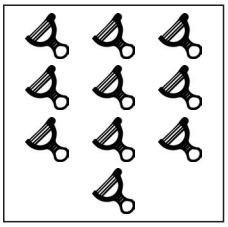

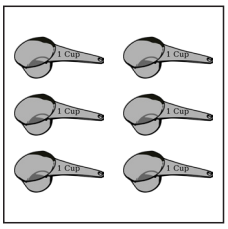

Instructions:

Count the number of cooking equipment in the box and draw a line to the matching number.

1

7

3

4

10

6

© Star Autism Support 2016. LINKS: Cooking

Name: _____

Instructions:

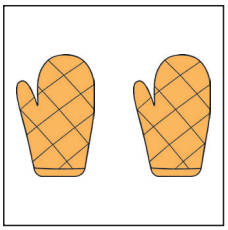

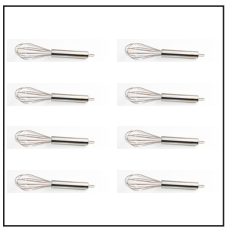

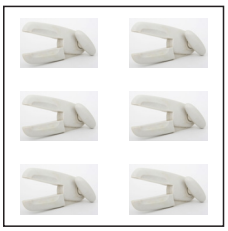

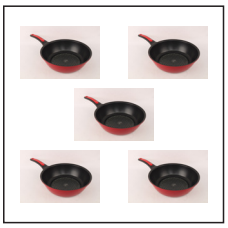

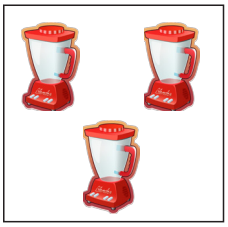

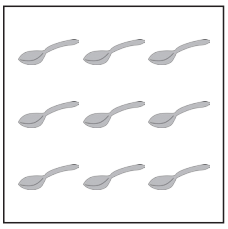

Count the number of cooking equipment in the box and draw a line to the matching number.

8

9

3

2

5

6

© Star Autism Support 2016. LINKS: Cooking

Name: _____

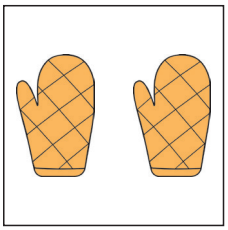

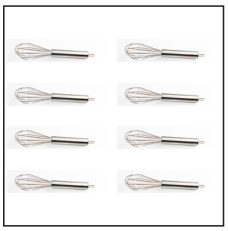

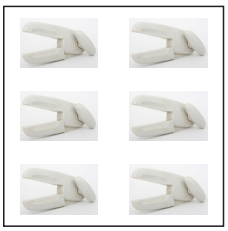

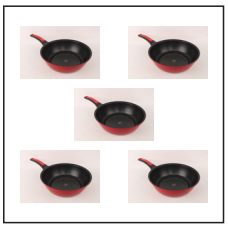

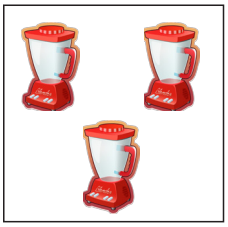

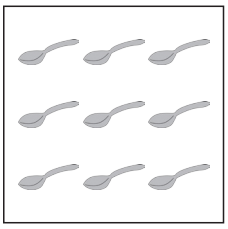

Instructions:

Count the number of cooking equipment in the box and draw a line to the matching number.

8

9

3

2

5

6

© Star Autism Support 2016. LINKS: Cooking

Name: _____

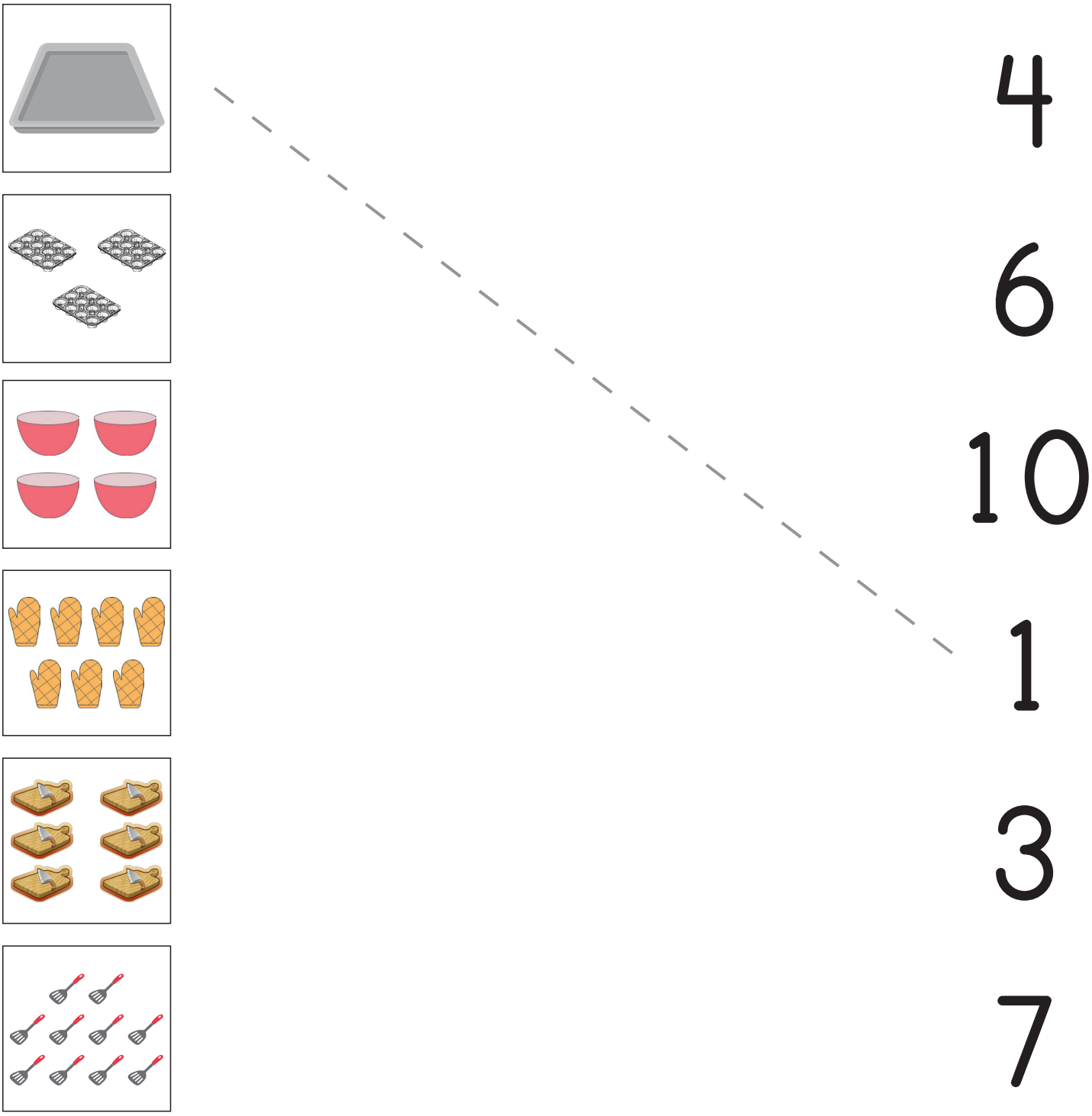

Instructions:

Count the number of cooking equipment in the box and draw a line to the matching number.

© Star Autism Support 2016. LINKS: Cooking

Name: _____

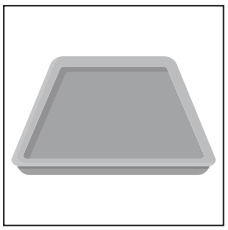

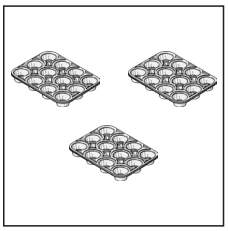

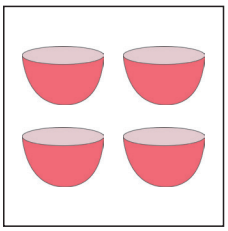

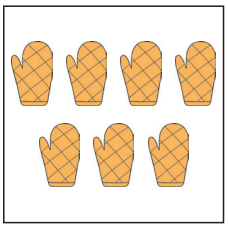

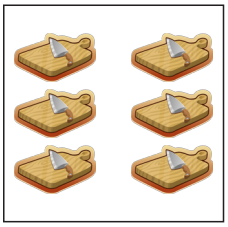

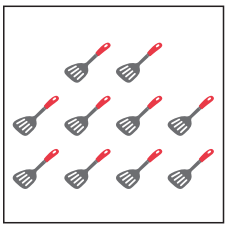

Instructions:

Count the number of cooking equipment in the box and draw a line to the matching number.

4

6

10

1

3

7

© Star Autism Support 2016. LINKS: Cooking

Name: _____

Instructions:

Cut out the liquid measuring cups. Glue the liquid measuring cup next to the picture showing the same amount of liquid. Trace the amount of liquid in the measuring cup.

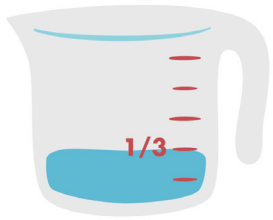

1/3

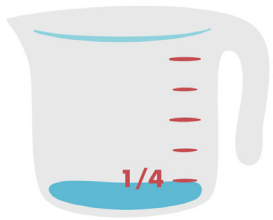

1/4

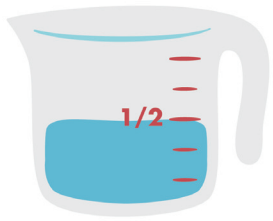

1/2

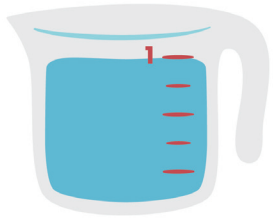

1

© Star Autism Support 2016. LINKS: Cooking

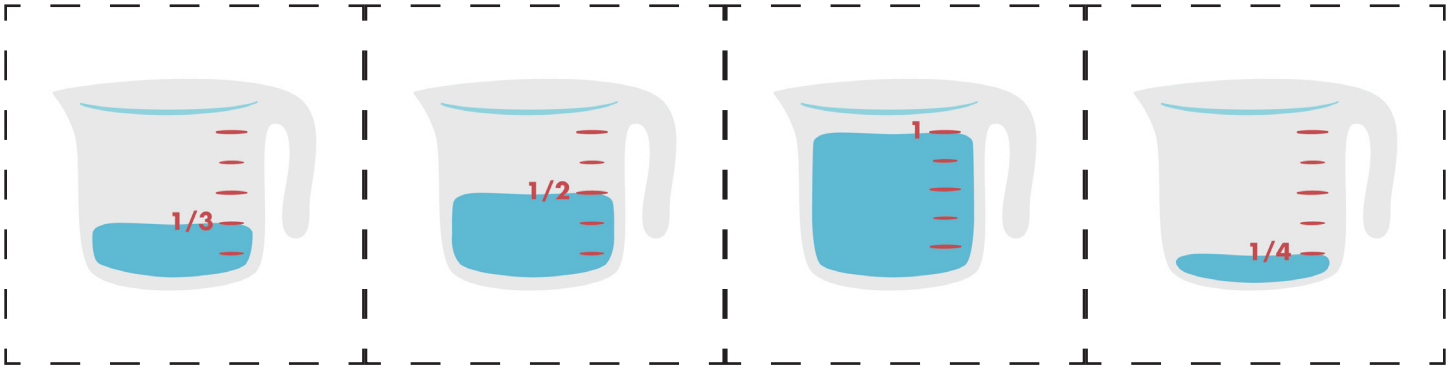

© Star Autism Support 2016. LINKS: Cooking

Name: _____

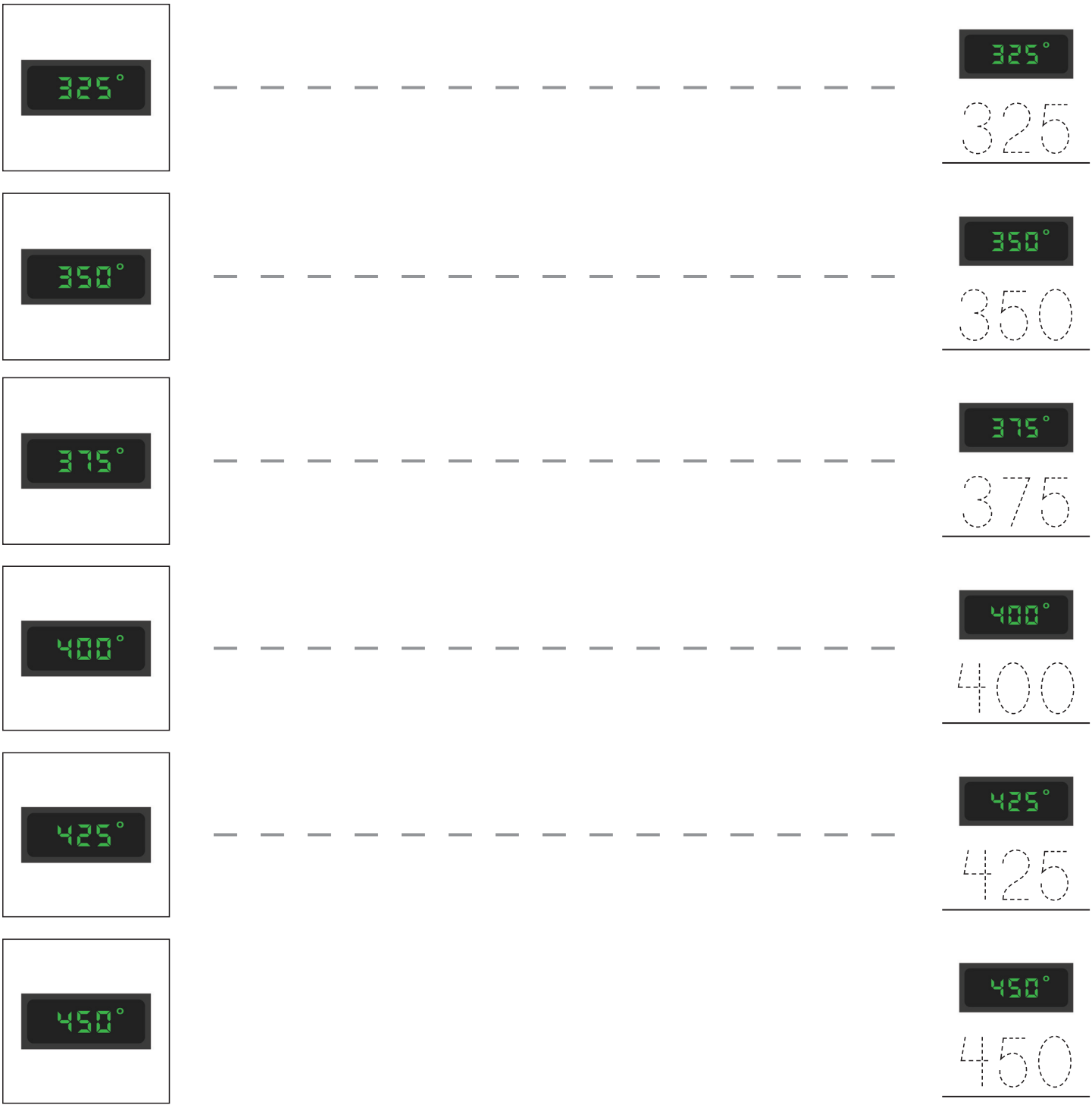

Instructions:

Read the oven temperature, draw a line to the matching temperature, and trace the temperature.

© Star Autism Support 2016. LINKS: Cooking

Name: _____

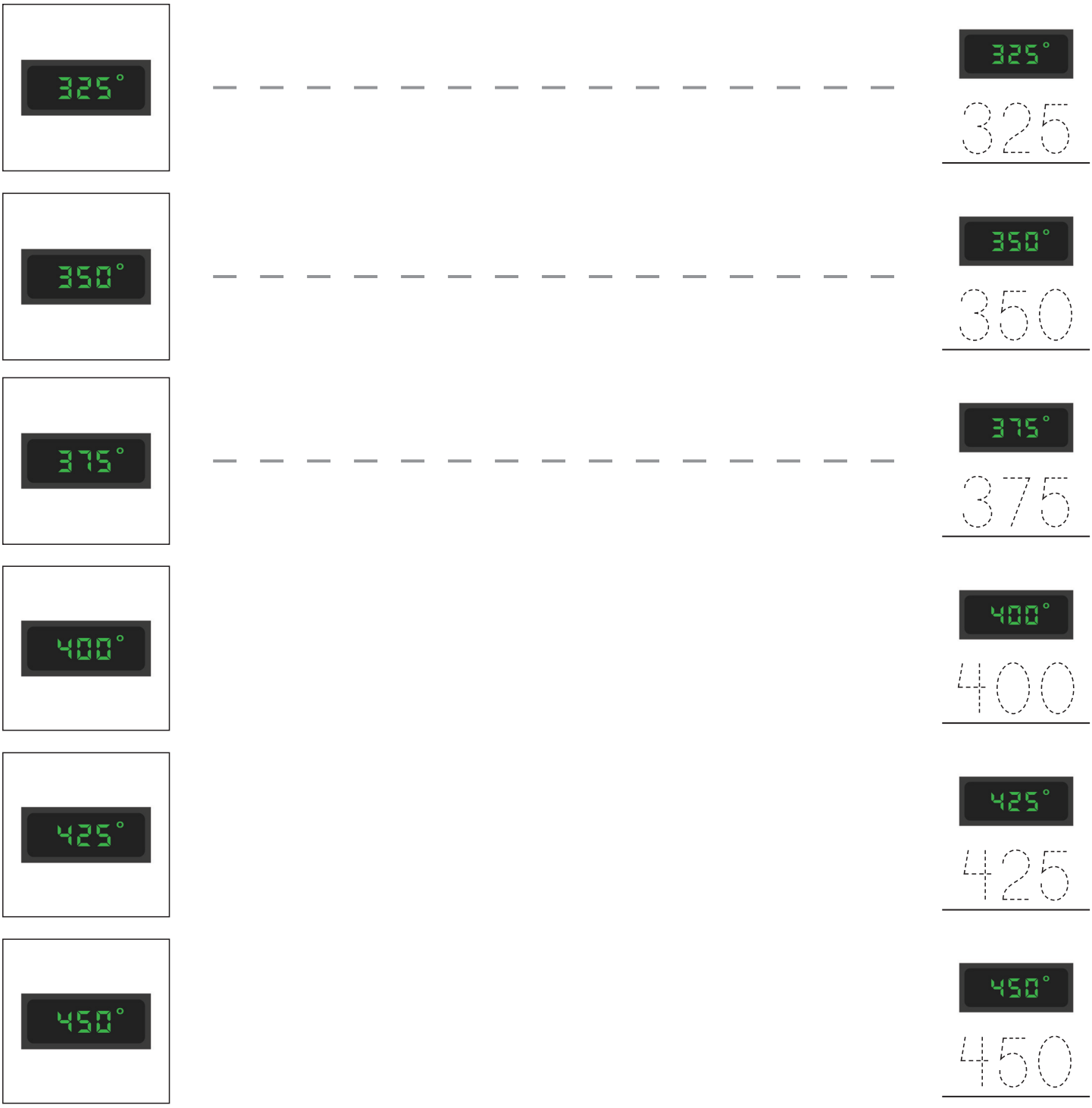

Instructions:

Read the oven temperature, draw a line to the matching temperature, and trace the temperature.

© Star Autism Support 2016. LINKS: Cooking

Name: _____

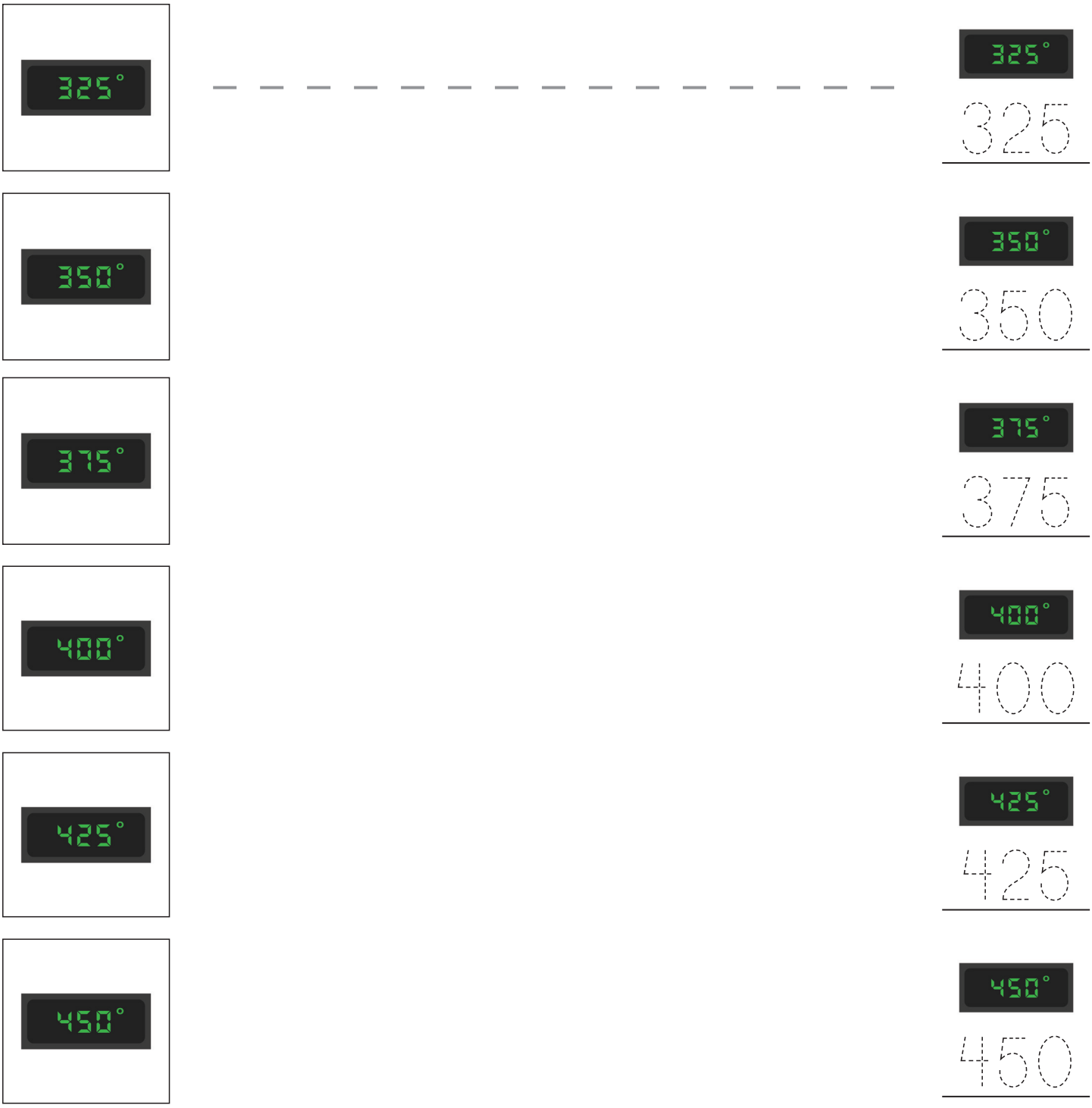

Instructions:

Read the oven temperature, draw a line to the matching temperature, and trace the temperature.

© Star Autism Support 2016. LINKS: Cooking

Name: _____

Instructions:

Read the oven temperature, draw a line to the matching temperature, and trace the temperature.

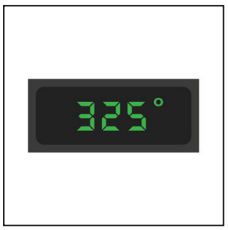

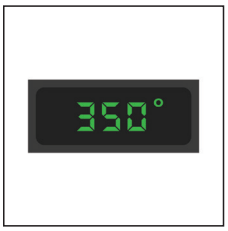

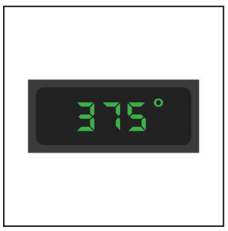

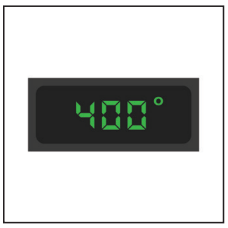

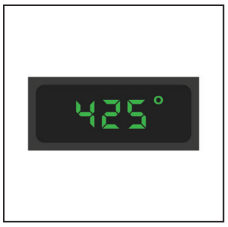

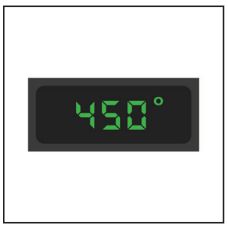

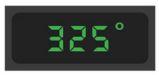

325

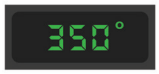

350

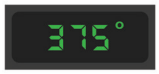

375

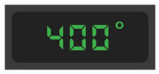

400

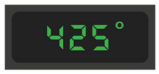

425

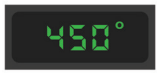

450

© Star Autism Support 2016. LINKS: Cooking

Name: _____

Instructions:

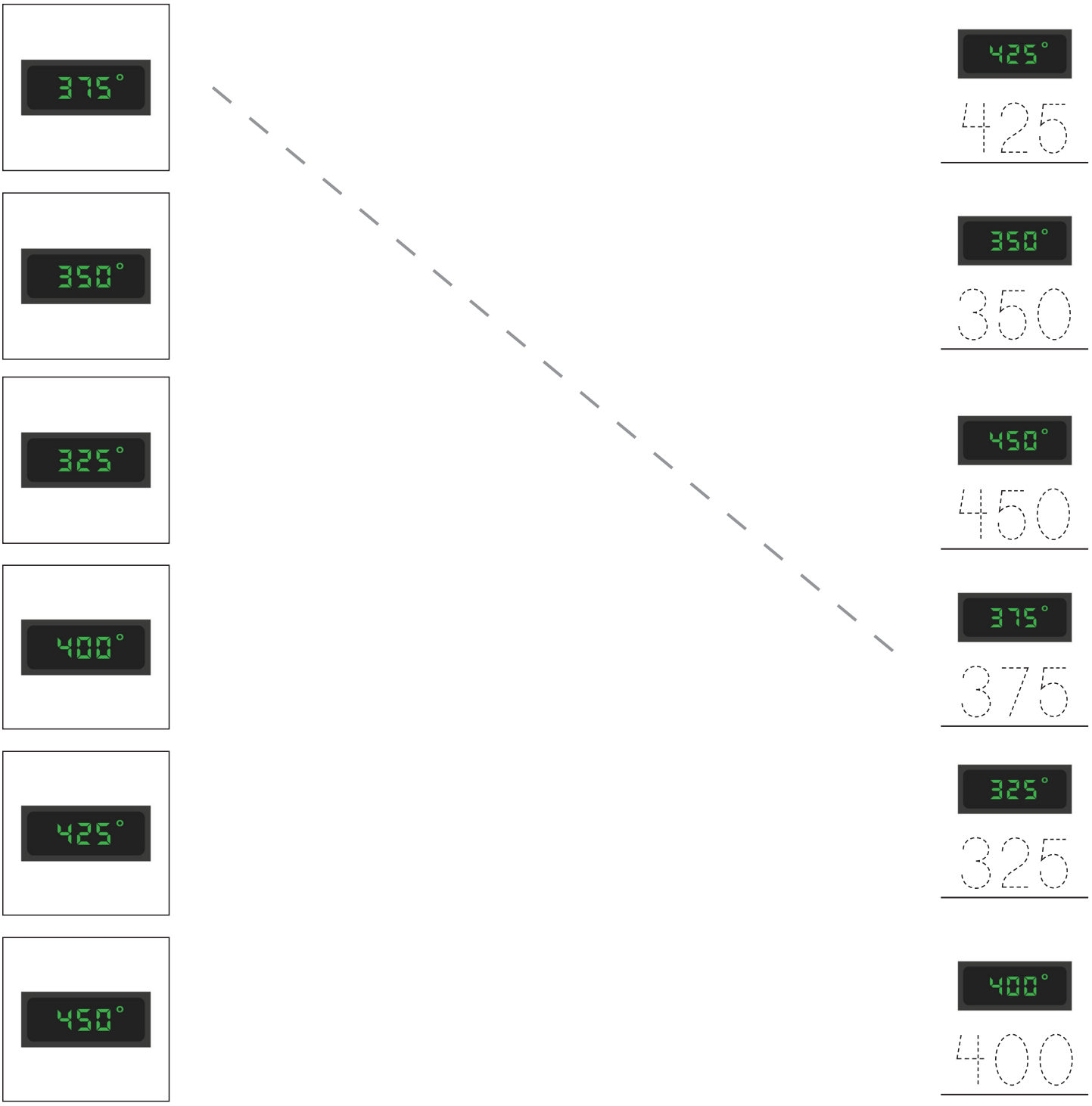

Read the oven temperature, draw a line to the matching temperature, and trace the temperature.

© Star Autism Support 2016. LINKS: Cooking

Name: _____

Instructions:

Read the oven temperature, draw a line to the matching temperature, and trace the temperature.

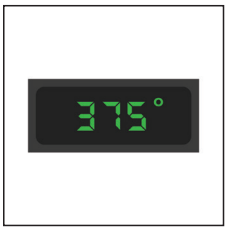

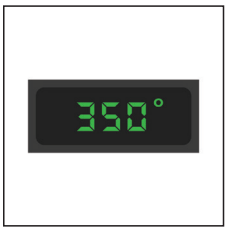

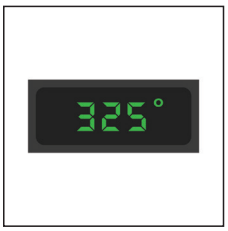

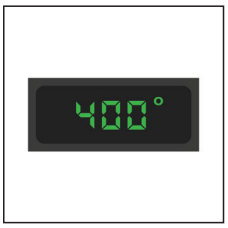

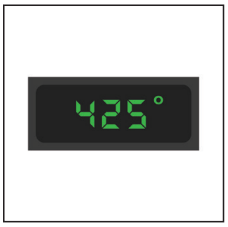

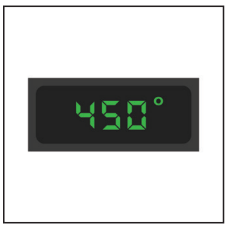

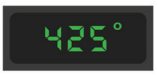

425

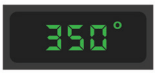

350

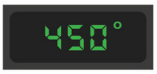

450

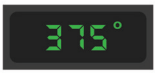

375

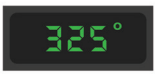

325

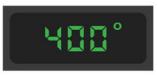

400

© Star Autism Support 2016. LINKS: Cooking