Name: _____

Instructions:

Count the images, trace the number word, and trace the number.

Count	Trace the number word	Trace the number
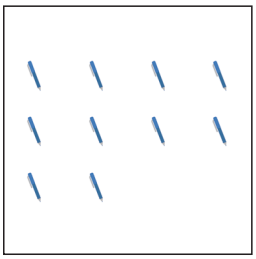	ten	10
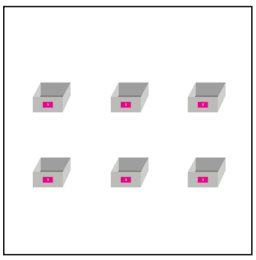	six	6
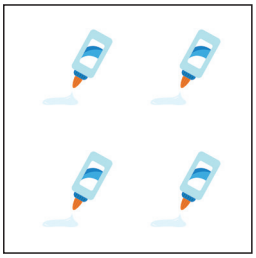	four	4
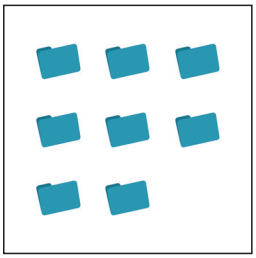	eight	8
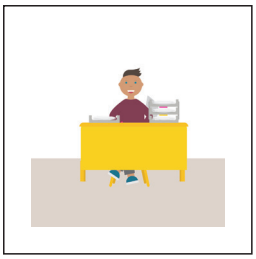	one	1

© Star Autism Support 2018. LINKS: Independent Work

Name: _____

Instructions:

Count the images, trace the number word, and trace the number on the blank line.

Count	Trace the number word	Trace the number
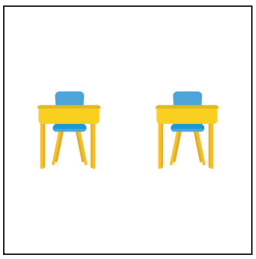	two	2
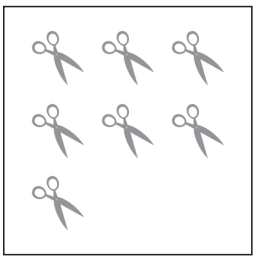	seven	7
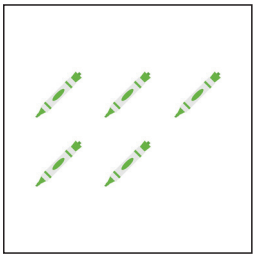	five	5
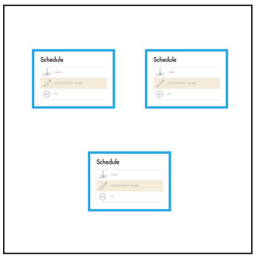	three	3
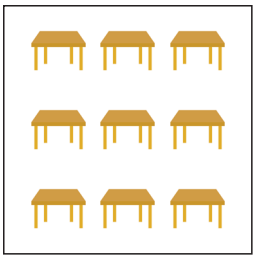	nine	9

© Star Autism Support 2018. LINKS: Independent Work

Name: _____

Instructions:

Count the images, trace the number word, and write the number on the blank line.

Count	Trace the number word	Write the number
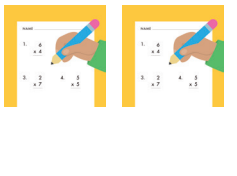	two	
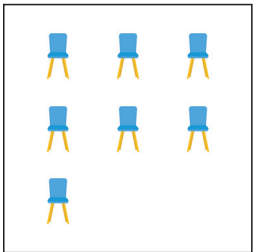	seven	
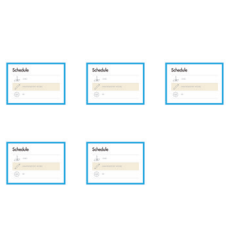	five	
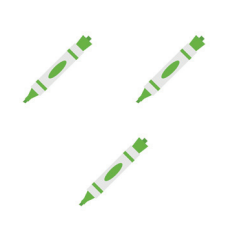	three	
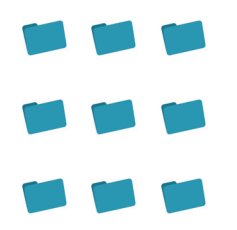	nine	

© Star Autism Support 2018. LINKS: Independent Work

Name: _____

Instructions:

Count the pictures and circle the correct number.

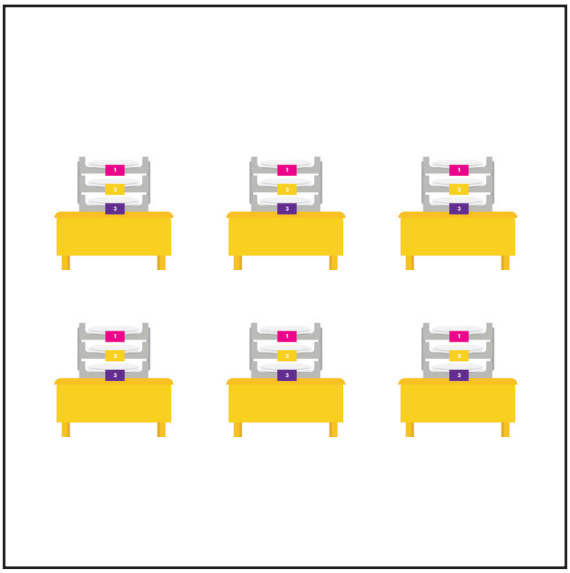

6 10 4

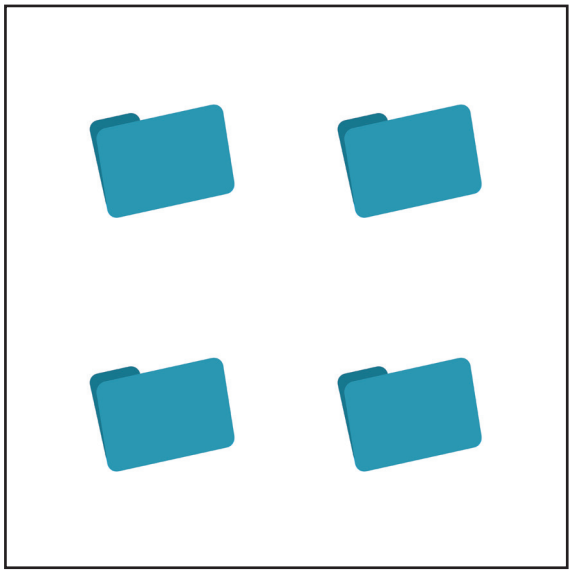

3 4 9

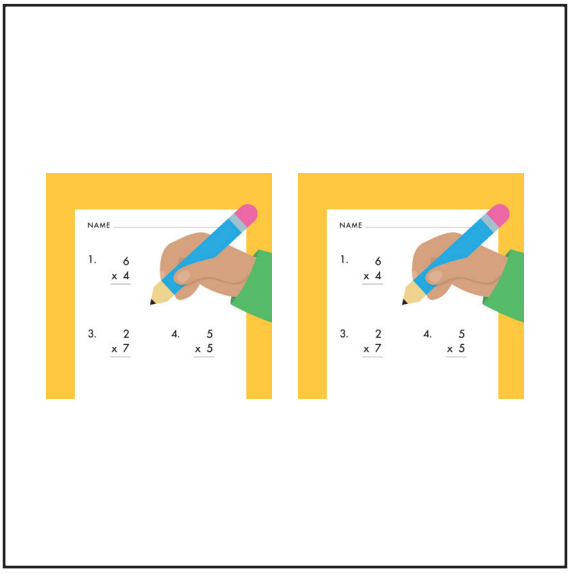

2 5 7

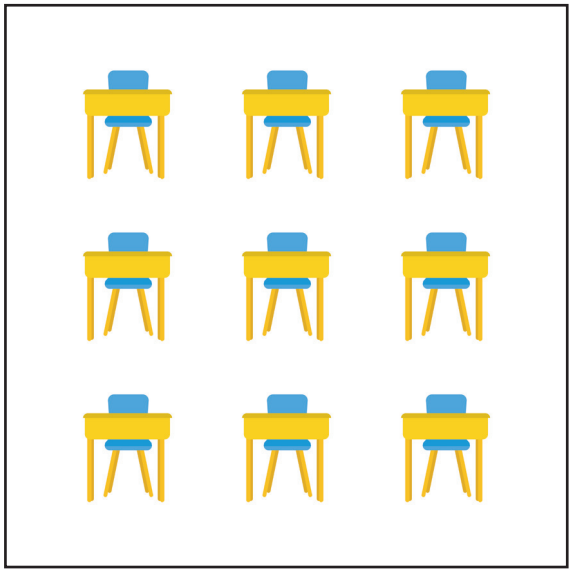

1 2 9

© Star Autism Support 2018. LINKS: Independent Work

Name: _____

Instructions:

Count the pictures and circle the correct number.

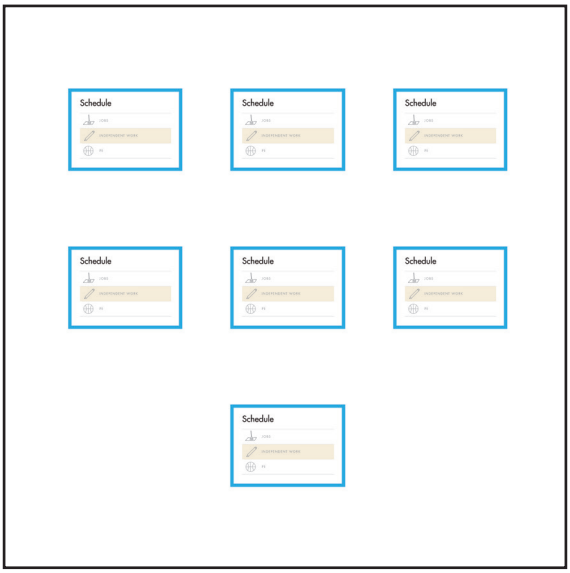

6 7 4

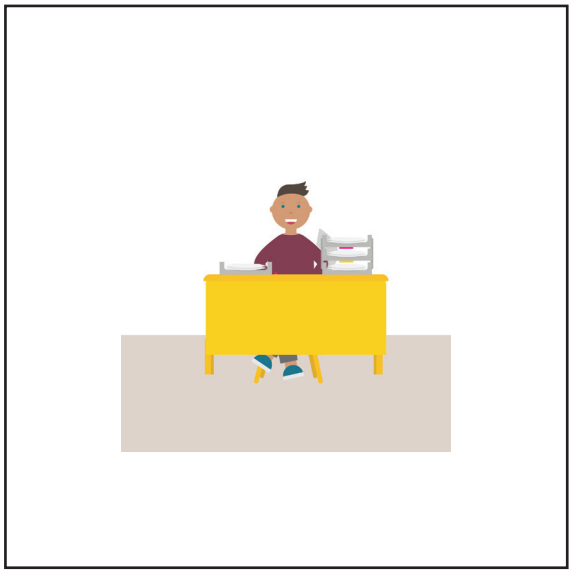

3 4 1

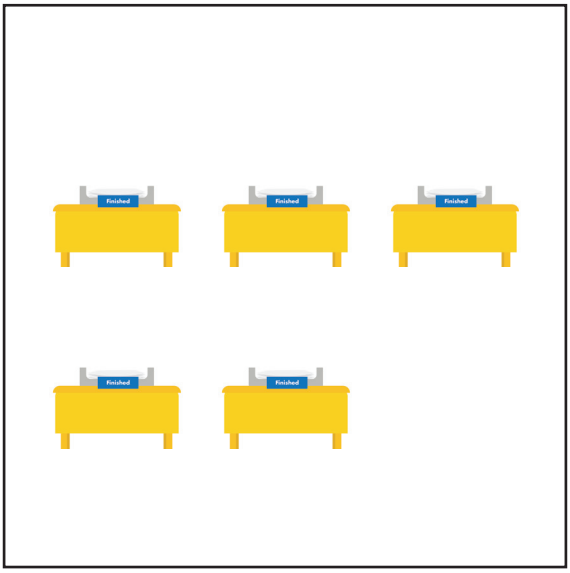

2 5 7

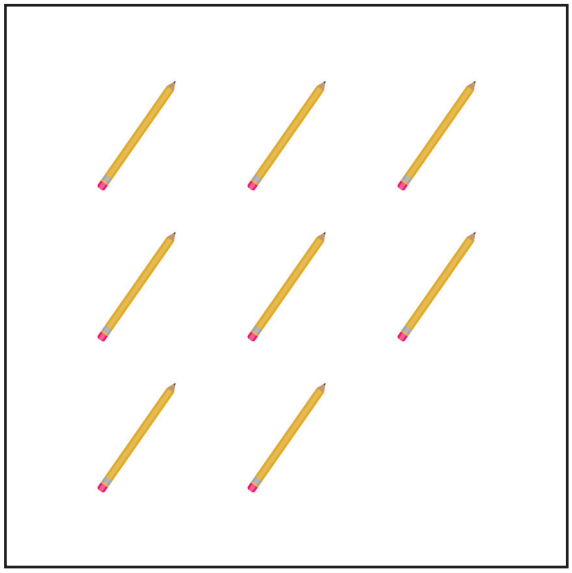

1 2 8

© Star Autism Support 2018. LINKS: Independent Work

Name: _____

Instructions:

Count the pictures and circle the correct number.

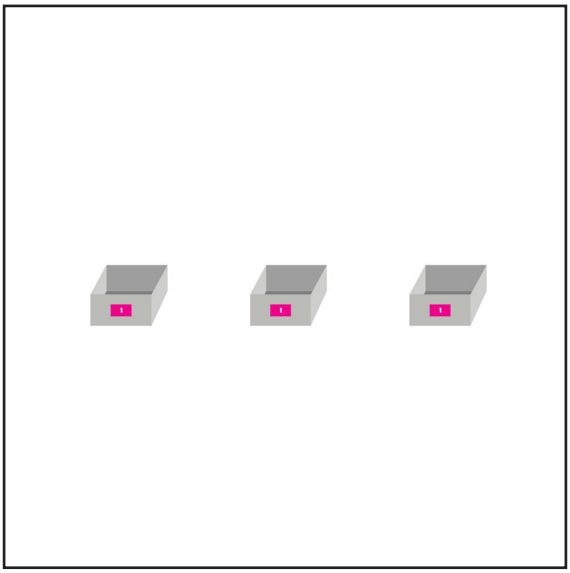

3 10 4

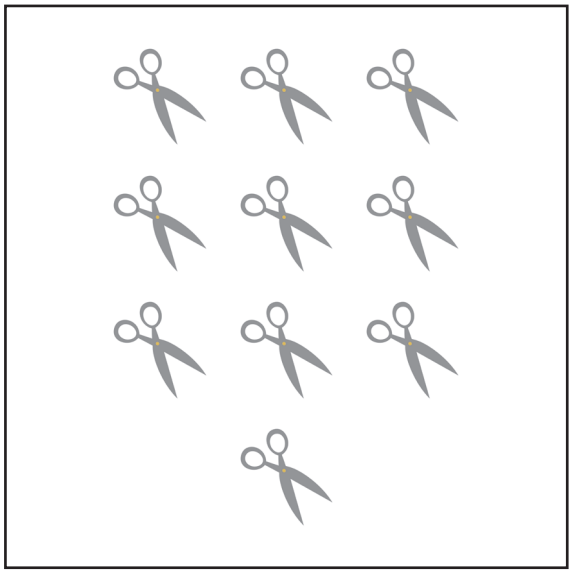

10 9 4

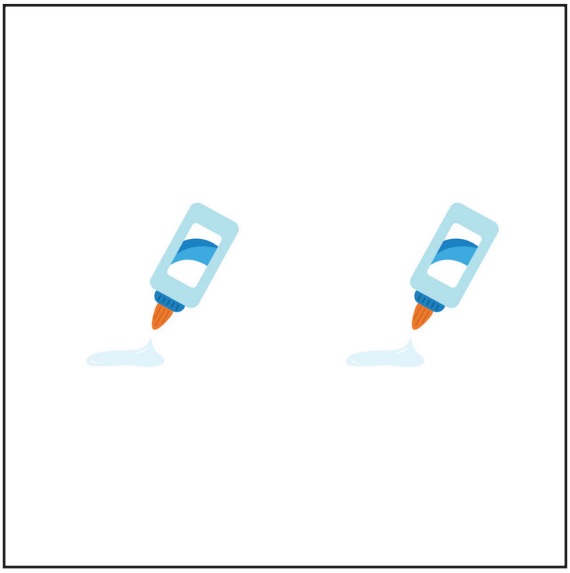

2 7 6

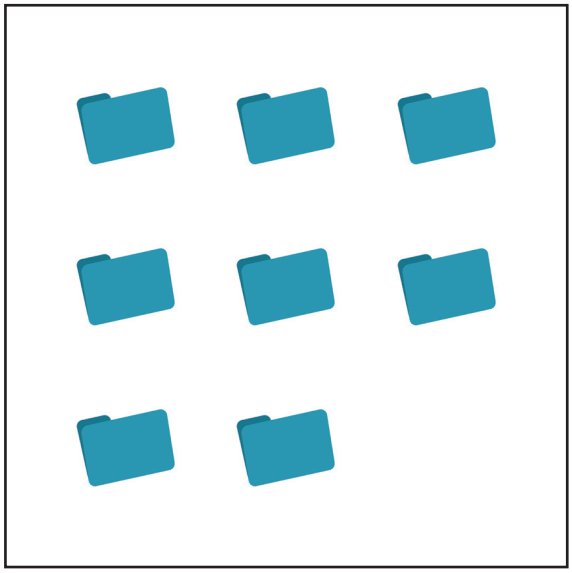

1 8 9

© Star Autism Support 2018. LINKS: Independent Work

Name: _____

Instructions:

Look at the item, count the money, and trace the amount.

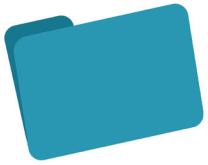	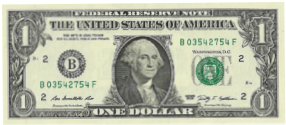	$1.00
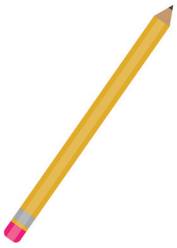	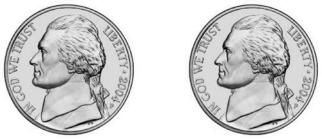	10¢
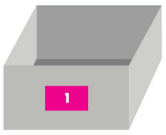	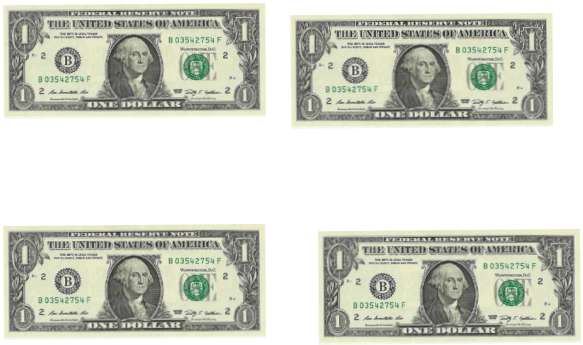	$4.00
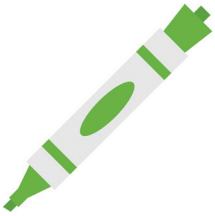	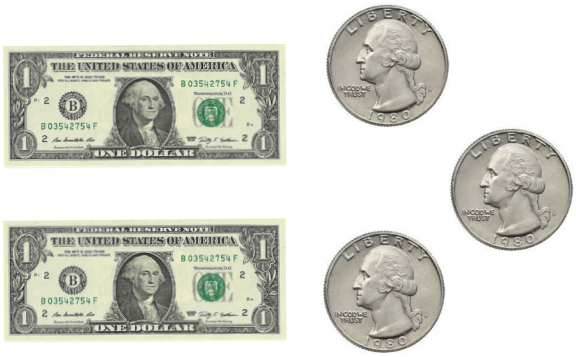	$2.75

© Star Autism Support 2018. LINKS: Independent Work

Name: _____

Instructions:

Look at the item, count the money, and circle the correct amount.

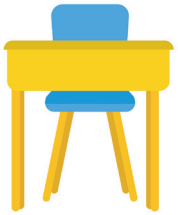	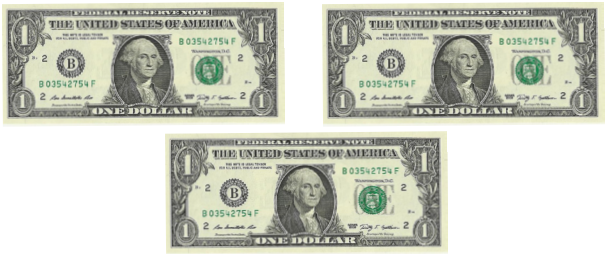	$6.00 $3.00
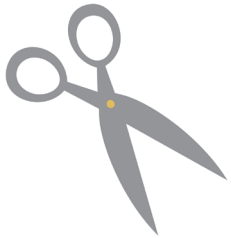	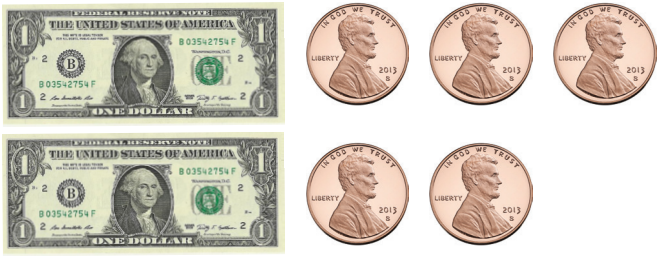	$2.05 $6.70
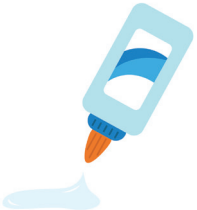	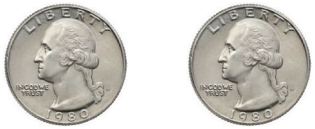	50¢ 25¢
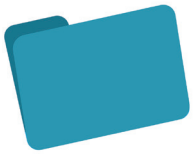	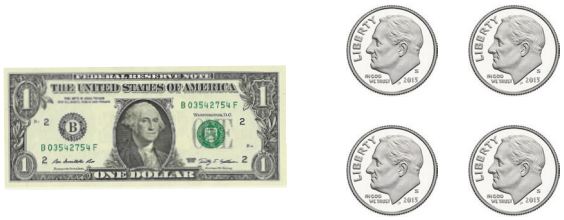	$5.00 $1.40

© Star Autism Support 2018. LINKS: Independent Work

Name: _____

Instructions:

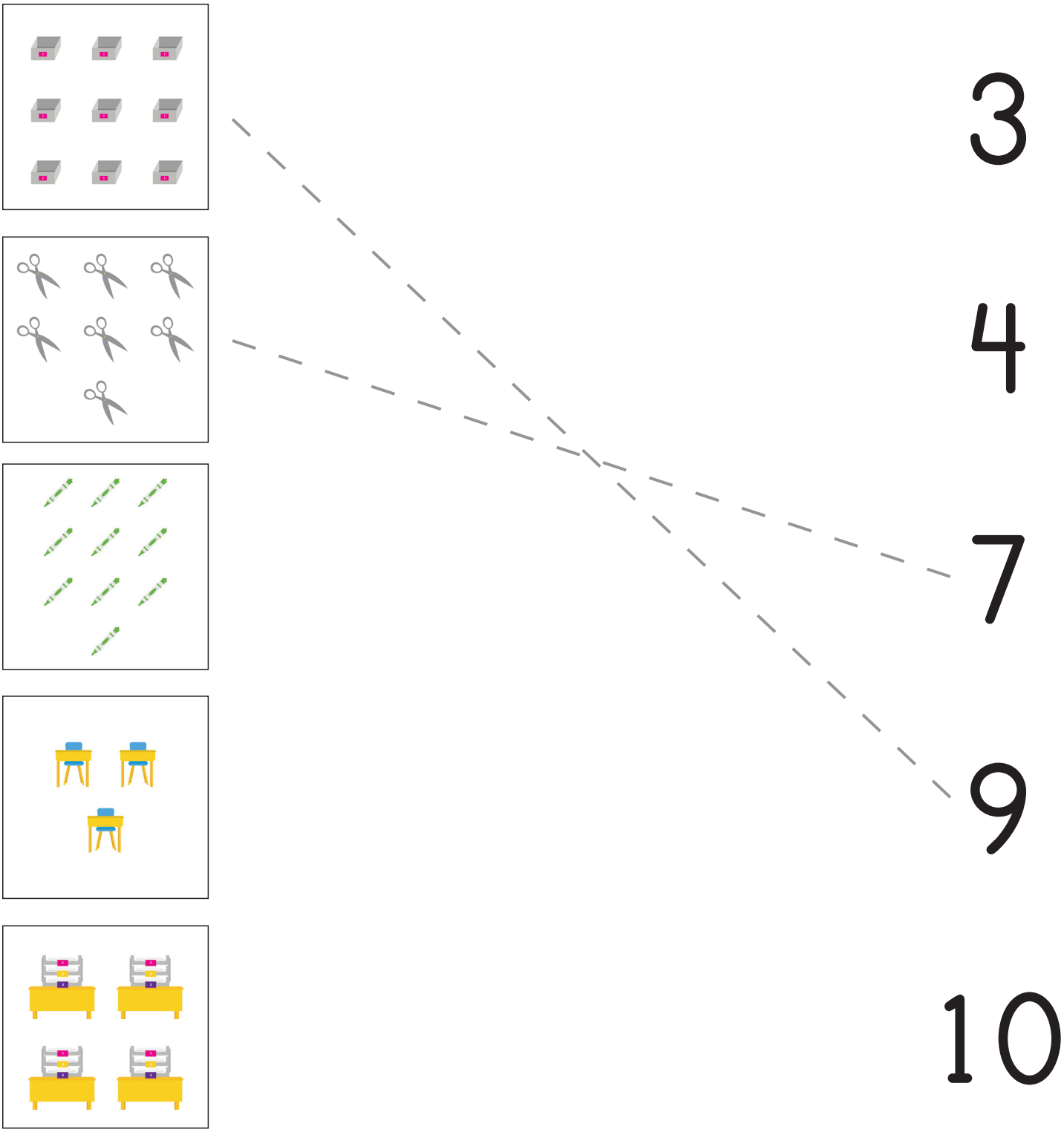

Count the pictures and draw a line to the matching number.

© Star Autism Support 2018. LINKS: Independent Work

Name: _____

Instructions:

Count the pictures and draw a line to the matching number.

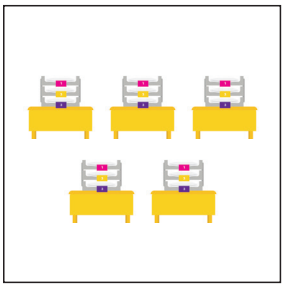

5

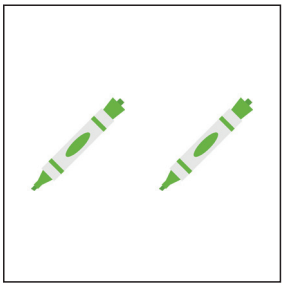

3

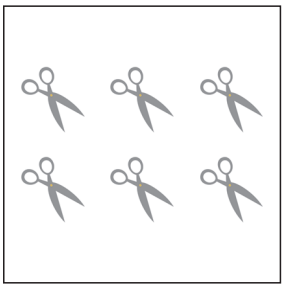

8

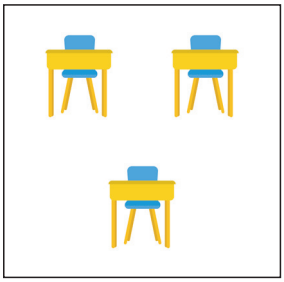

2

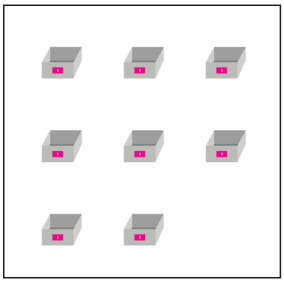

6

© Star Autism Support 2018. LINKS: Independent Work

Name: _____

Instructions:

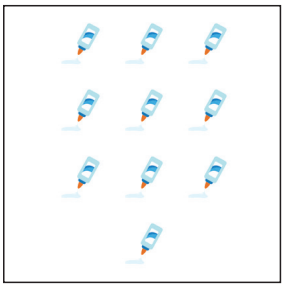

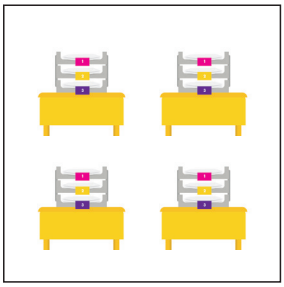

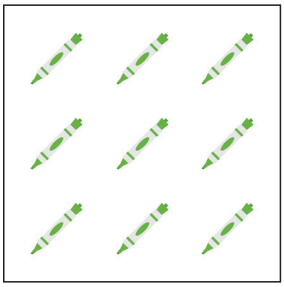

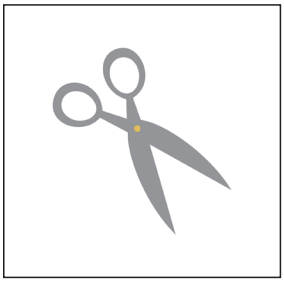

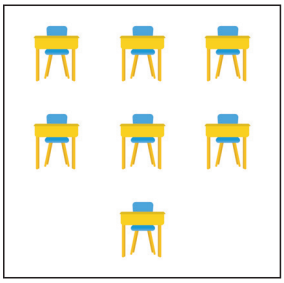

Count the pictures and draw a line to the matching number.

1

7

10

4

9

© Star Autism Support 2018. LINKS: Independent Work

Name: _____

Instructions: Look at the number. Draw/trace a circle around the correct number of objects to match the number beside them.

7	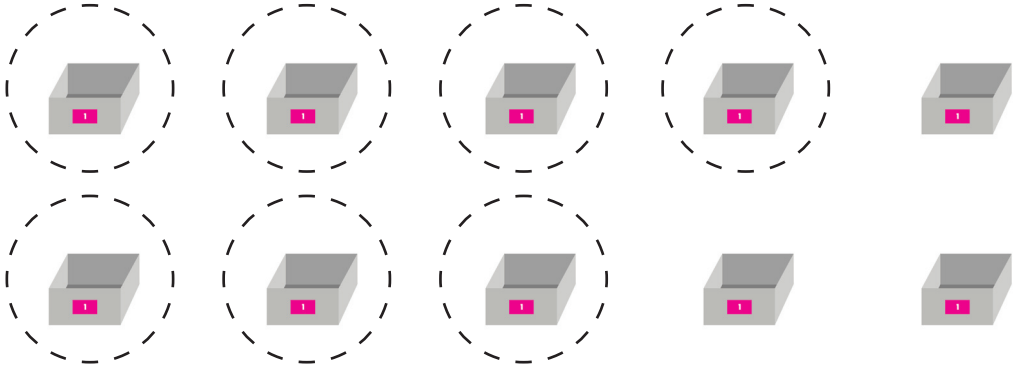
1	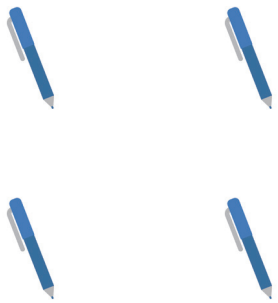
7	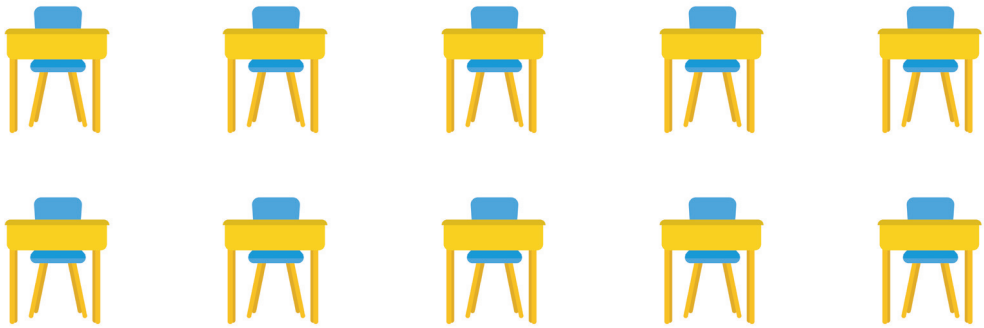
4	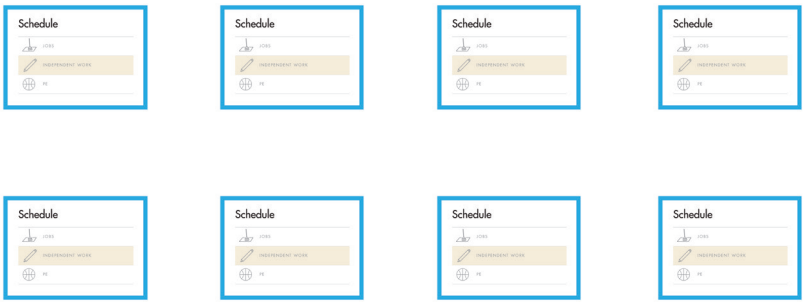

© Star Autism Support 2018. LINKS: Independent Work

Name: _____

Instructions: Look at the number. Draw a circle around the correct number of objects to match the number beside them.

1	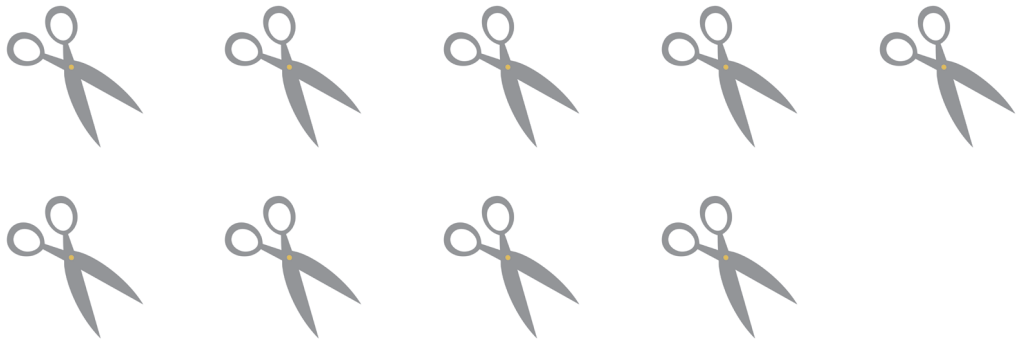
4	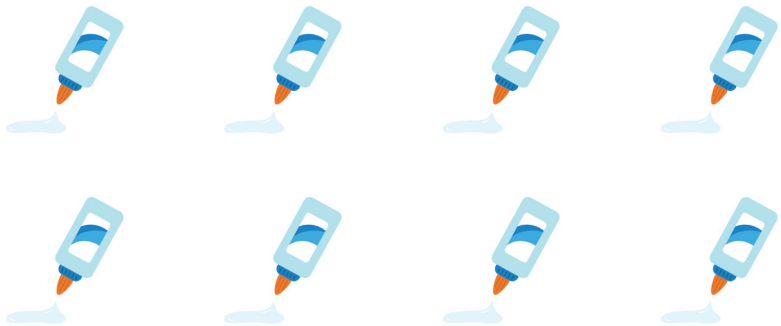
6	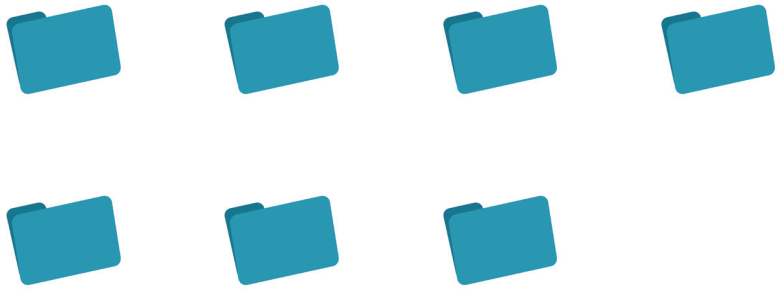
3	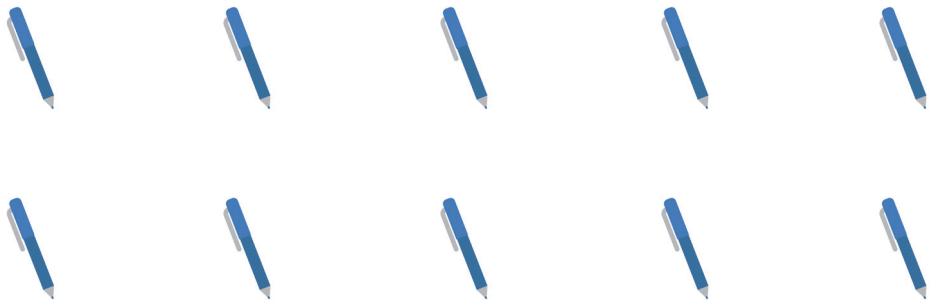

© Star Autism Support 2018. LINKS: Independent Work