Name: _____

Instructions: Count, write the number, and add.

1.

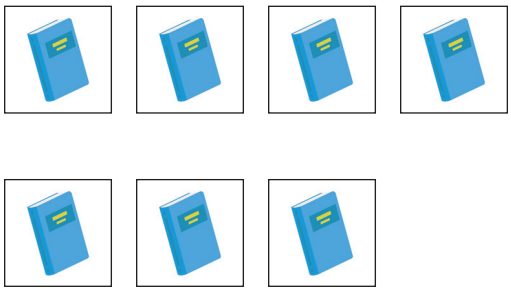

+ _____ = + _____

_____

2.

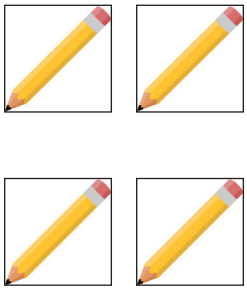

+ _____ = + _____

_____

3.

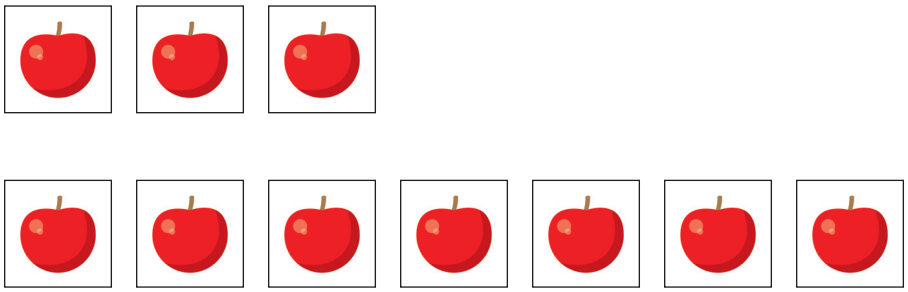

+ _____ = + _____

_____

©STAR Autism Support 2020.

Name: _____

Instructions: Count, write the number, and add.

1.

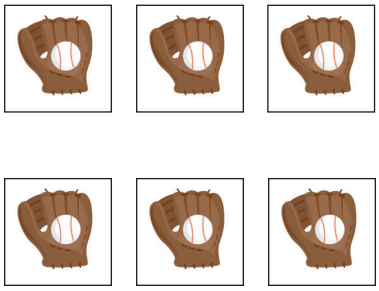

+ _____ = + _____

_____

2.

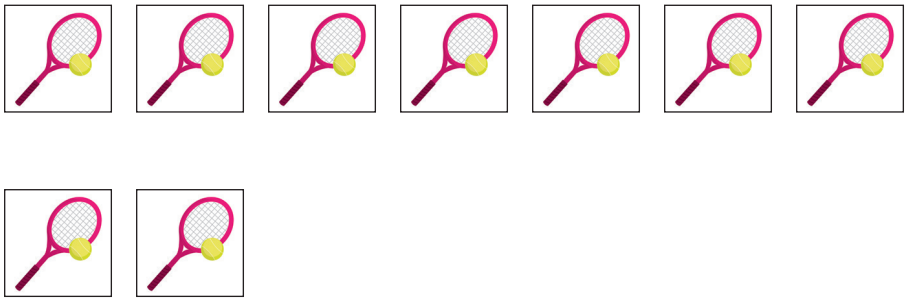

+ _____ = + _____

_____

3.

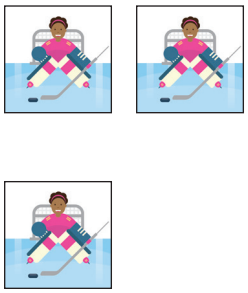

+ _____ = + _____

_____

©STAR Autism Support 2020.

Name: _____

Instructions: Count, write the number, and add.

1.

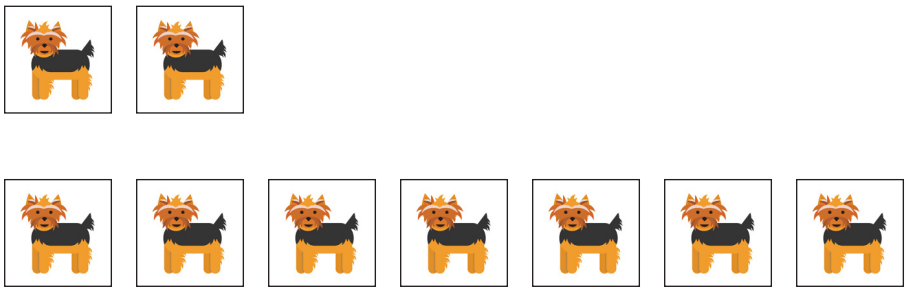

+ _____ = + _____ _____

2.

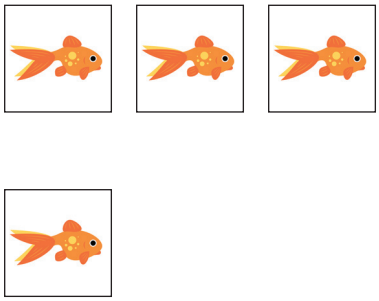

+ _____ = + _____ _____

3.

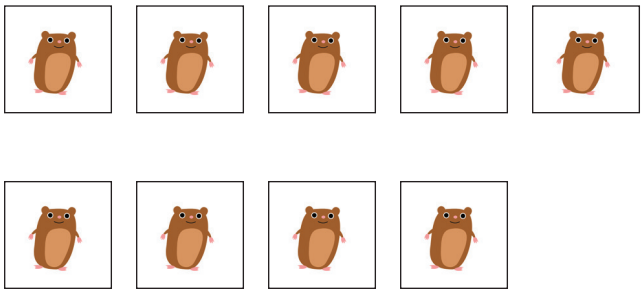

+ _____ = + _____ _____

©STAR Autism Support 2020.